www.mtg.in | June 2020 | Pages 80 | ₹ 40

PRACTICE PAPERS 2020

NEET | JEE ADVANCED | BITSAT

GEAR UP FOR JEE MAIN

CHEMISTRY today

India's #1 CHEMISTRY MONTHLY FOR JEE (Main & Advanced) & NEET

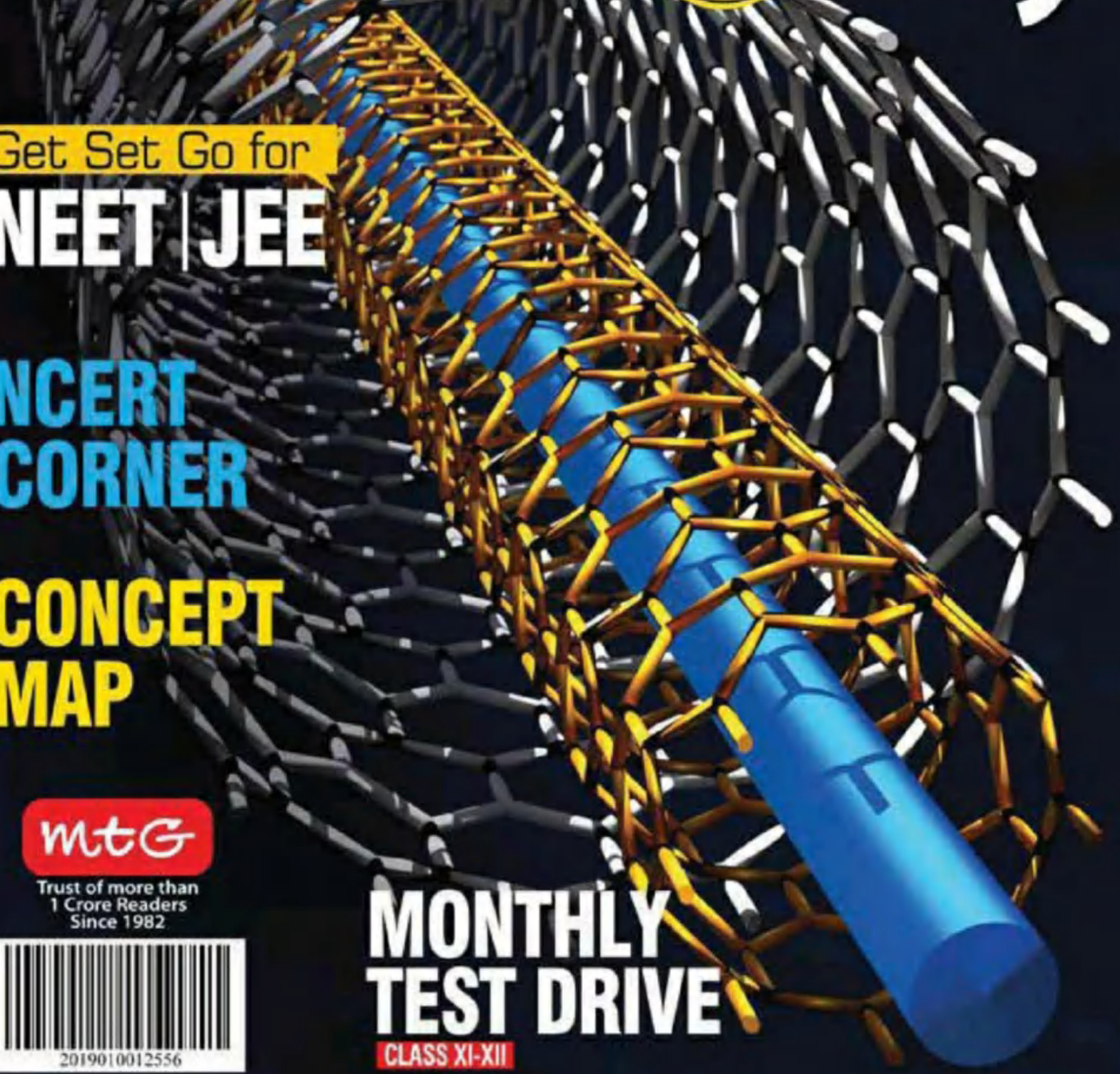

Get Set Go for NEET | JEE

NCERT CORNER

CONCEPT MAP

MONTHLY TEST DRIVE

CLASS XI-XII

mtG
Trust of more than 1 Crore Readers Since 1982

2019010012556

mtG
Success Made Simple

IF YOU AIM TO BE #1, BE WITH THE #1.

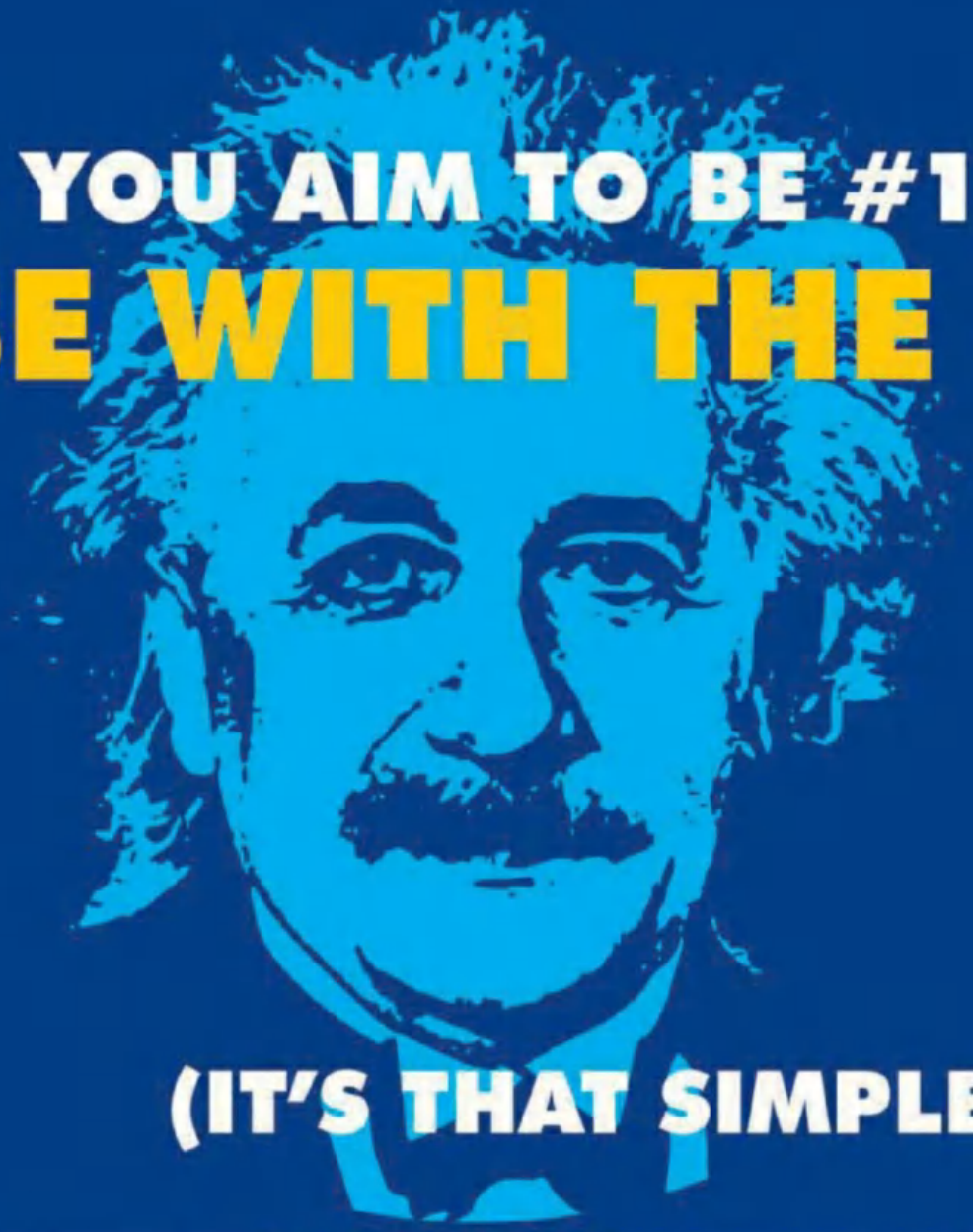

(IT'S THAT SIMPLE!)

#1 BESTSELLER ON AMAZON

AMONG TOP 10 AMAZON BESTSELLERS

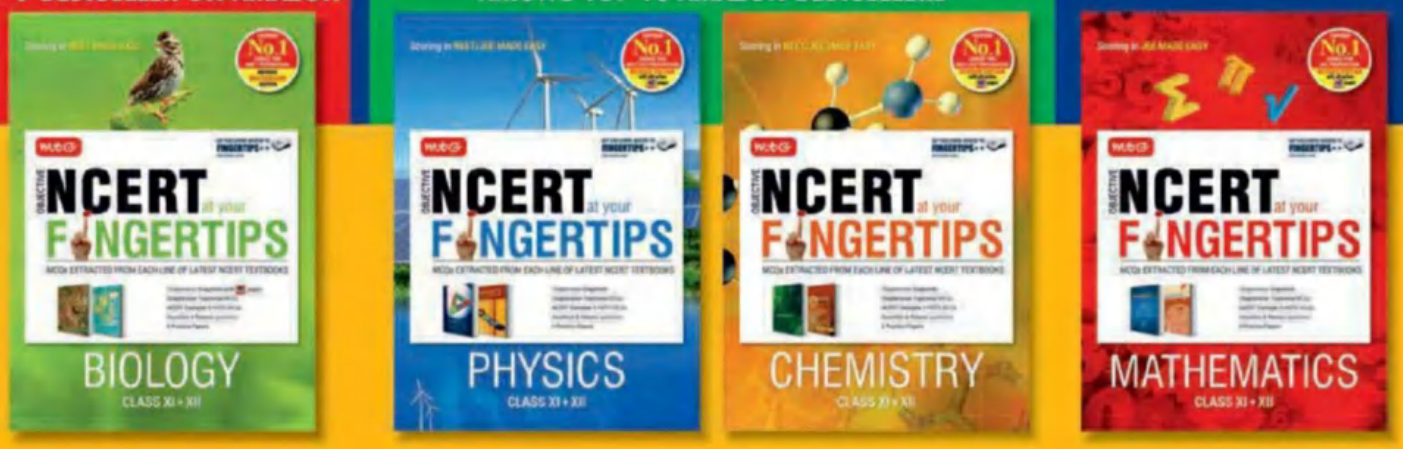

WHAT MAKES US #1:

- Chapterwise student-friendly synopses for quick-and-easy revision • Topicwise MCQs to check your progress
- NCERT Exemplar MCQs • Assertion & Reason questions for an edge in your competitive exams Preparation
- HOTS MCQs to boost your concepts • 6 Practice Papers for self-assessment • High Definition (HD) multicolour pages

Call 0124-6601200/1800-10-38 673 or email info@mtg.in to learn more

CHEMISTRY today

Volume 29 No. 6 June 2020

Managing Editor
Mahabir Singh

Editor
Anil Ahlawat

Corporate Office:
Plot 99, Sector 44 Institutional area, Gurugram -122 003 (HR).
Tel : 0124-6601200 e-mail : info@mtg.in website : www.mtg.in

Regd. Office:
406, Taj Apartment, Near Safdarjung Hospital, New Delhi - 110029.

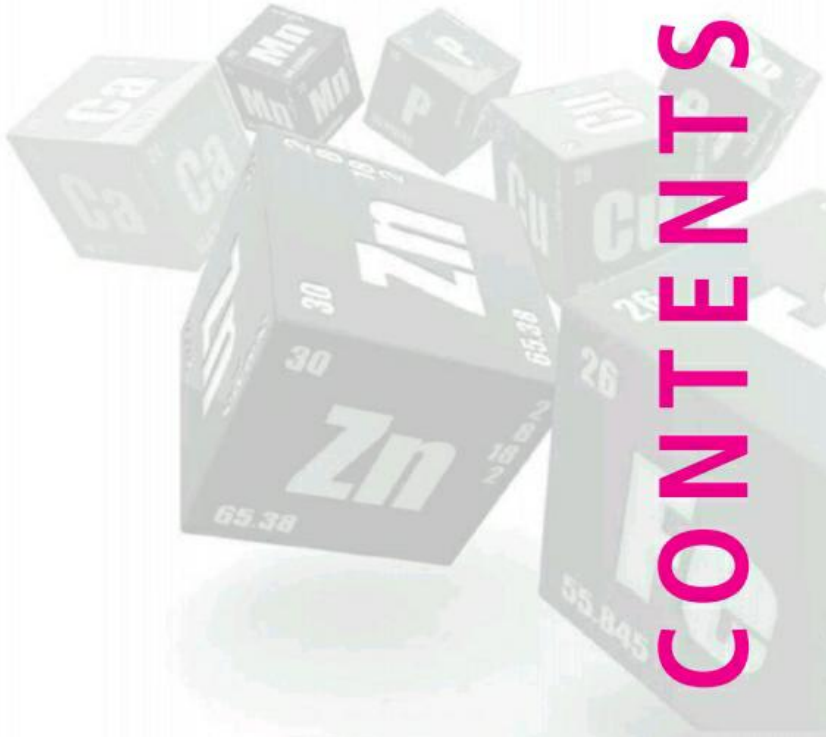

CONTENTS

Competition Edge

Get Set Go for NEET 5
NEET Practice Paper 2020 8
Get Set Go for JEE 16
Gear Up for JEE Main 2020 20
JEE Advanced Practice Paper 2020 26
Concept Map 35
BITSAT Practice Paper 2020 37
Monthly Test Drive XI 45
Learn Fast 48
Monthly Test Drive XII 58
NCERT Corner 62
Exam Prep 69
You Ask, We Answer 77

Subscribe online at www.mtg.in

Individual Subscription Rates				Combined Subscription Rates			
	9 months	15 months	27 months		9 months	15 months	27 months
Mathematics Today	300	500	850	PCM	900	1400	2500
Chemistry Today	300	500	850	PCB	900	1400	2500
Physics For You	300	500	850	PCMB	1200	1900	3400
Biology Today	300	500	850				

Send D.D/M.O in favour of MTG Learning Media (P) Ltd.
Payments should be made directly to : MTG Learning Media (P) Ltd,
Plot No. 99, Sector 44, Gurugram - 122003 (Haryana)
We have not appointed any subscription agent.

Printed and Published by Mahabir Singh on behalf of MTG Learning Media Pvt. Ltd. Printed at HT Media Ltd., B-2, Sector-63, Noida, UP-201307 and published at 406, Taj Apartment, Ring Road, Near Safdarjung Hospital, New Delhi - 110029.
Editor : Anil Ahlawat

Readers are adviced to make appropriate thorough enquiries before acting upon any advertisements published in this magazine. Focus/Infocus features are marketing incentives. MTG does not vouch or subscribe to the claims and representations made by advertisers. All disputes are subject to Delhi jurisdiction only.
Copyright© MTG Learning Media (P) Ltd.
All rights reserved. Reproduction in any form is prohibited.

MtG

Reach the peak of readiness for JEE Main July 2020

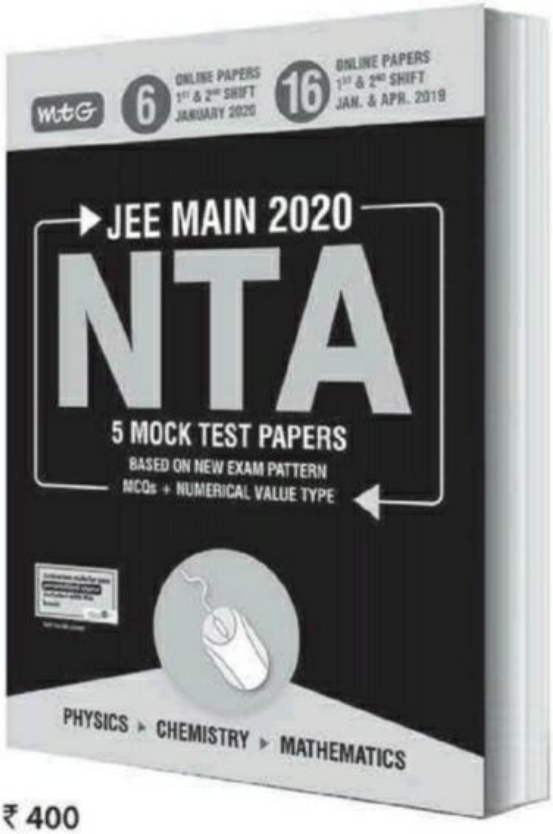

₹ 400

WITH JANUARY 2020 ONLINE PAPERS

The Wait is Over! MTG Presents you all the 6 Fully Solved Question Papers of **JEE Main (I) January, 2020** & 16 Fully Solved Question Papers of **JEE Main (I) January** and **JEE Main (II) April, 2019** conducted by NTA with Chapterwise graphical analysis showing the weightage of chapters and Mock Test Papers as per latest pattern of JEE Main. Get the maximum benefit from the book through personalised course on **Pedagogy app**. The best preparation for tomorrow is doing your best today so, go and get your copy.

Highlights

- Fully Solved Authentic Papers
- 6 (Jan, 2020) + 16 (Jan. & Apr., 2019) Online Papers
- 2,325 MCQs for Practice
- Chapterwise Tabular and Graphical Analysis Showing the Weightage of Chapters
- 5 MTPs as per the latest JEE Main pattern

Practice Online Tests to Predict Your Rank

MtG

Make It Happen, CRACK JEE Main

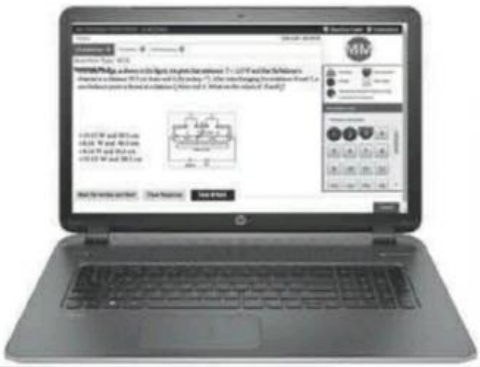

Get the complete feel of Online exam by attempting tests on computers

Take the Final Leap Towards ***JEE Main*** Success!

Available at all leading book shops throughout the country. To buy online visit www.mtg.in.
For more information or for help in placing your order, call 0124-6601200 or email: *info@mtg.in*

GET SET GO for NEET

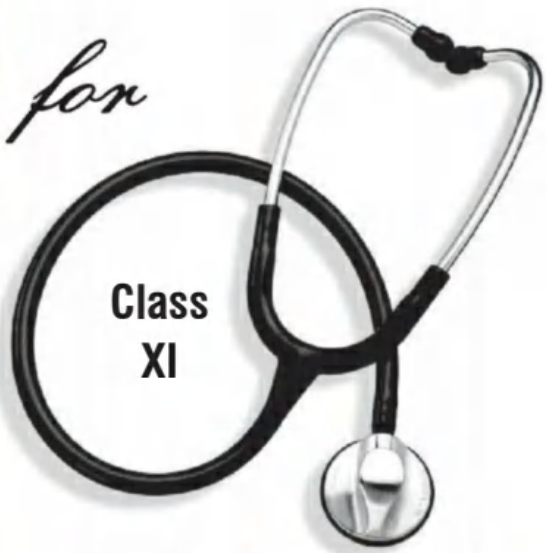

with exclusive and brain storming MCQs

Practicing these MCQs help to strengthen your concepts and give you extra edge in your NEET preparation

1. *A* is binary compound of an univalent metal. 1.422 g of *A* reacts completely with 0.321 g of sulphur in an evacuated and sealed tube to give 1.743 g of a white crystalline solid (*B*) that formed a hydrated double salt (*C*) with $Al_2(SO_4)_3$. *A* and *B* are respectively

(a) KO_2, K_2SO_4 (b) NaO_2, Na_2SO_4
(c) K_2O, K_2SO_4 (d) Na_2O, Na_2SO_4

2.

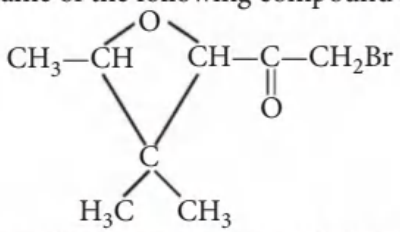

IUPAC name of the following compound is

(a) 1-bromo-3, 5-epoxy-4, 4-dimethyl-2-hexanone
(b) 1-bromo-3, 3-dimethyl-2-oxo-2-hexanone
(c) 1-bromo-3, 3-dimethyl acetone
(d) 1-bromo-4, 4-dimethyl-5-oxo-hexanone.

3. For the equilibrium, $2SO_{3(g)} \rightleftharpoons 2SO_{2(g)} + O_{2(g)}$, the partial pressures of SO_3, SO_2 and O_2 gases at 650 K are respectively 0.3 bar, 0.6 bar and 0.4 bar. If the moles of both the oxides of sulphur are so adjusted as equal, what will be the partial pressure of O_2 ?

(a) 0.4 (b) 1.0 (c) 1.3 (d) 1.6

4.

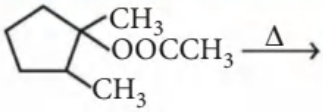

Which of the following is the product for the given reaction?

(a) 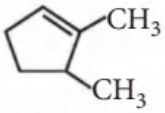
(b) 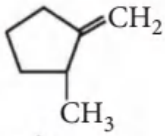
(c) 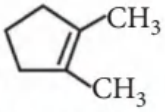
(d) 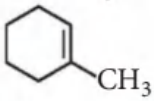

5. Amphoteric oxide (*X*) + 3C + $Cl_2 \longrightarrow$ Poisonous gas + anhydrous chloride (*Y*)

Hydrated chloride $\xrightarrow{\Delta} Z$

Element present in (*Y*) other than 'Cl' reacts with concentrated HCl but leads to passivation with conc. HNO_3. Select the correct option.

(a) $X = Z$ and *Y* on reacting with LiH forms strong oxidising agent.
(b) $X = Z$ and *Y* on reacting with LiH forms strong reducing agent.
(c) $X \neq Z$ and *Y* is used as a catalyst in Friedel—Crafts reaction.
(d) $X \neq Z$ and *Y* on reacting with LiH forms strong oxidising agent.

6. $N_2 + 3H_2 \longrightarrow 2NH_3$

Molecular weights of NH_3 and N_2 are x_1 and x_2, their equivalent weights are y_1 and y_2 respectively. Then $(y_1 - y_2)$ is

(a) $\left(\frac{2x_1 - x_2}{6}\right)$ (b) $(x_1 - x_2)$

(c) $(3x_1 - x_2)$ (d) $(x_1 - 3x_2)$

7. By what method the quantity of organic pollutants in water can be determined?

(a) By measuring BOD

(b) By pH measurement

(c) By transparency measurement

(d) By measuring the change of colour

8. From the observations given below, suggest the relation between X, Y and Z.

Experiment	Heat supplied	Work done	ΔE
I	100 J supplied to the system	200 J work done by the system	X Joules
II	200 J supplied to the system	200 J work done on the system	Y Joules
III	400 J lost to the system	100 J work done by the system	Z Joules

(a) $X = Y = Z$ (b) $Y > X > Z$

(c) $Y > Z > X$ (d) $X > Z > Y$

9. $C_3H_{8(g)} + A \rightarrow$ syn gas $\xrightarrow[Fe_2O_3/Cr_2O_3]{X}$

$$Y + Z \xrightarrow[\text{High } P]{\text{Cold water}} Z_{(g)} + \text{a soln. of } Y.$$

Z has low chemical reactivity at room temperature but under vigorous suitable conditions it reacts with other elements to form very useful compounds.

Z is also being looked upon as prospective source of energy for future. Which two substances are same ?

(a) X and Z (b) A and X

(c) A and Y (d) A and Z

10. Which of the following statements is incorrect?

(a) Among O_2^+, O_2 and O_2^- the stability decreases as $O_2^+ > O_2 > O_2^-$.

(b) He_2 molecule does not exist as the effect of bonding and anti-bonding molecular orbitals cancel each other.

(c) C_2, O_2^{2-} and Li_2 are diamagnetic.

(d) In F_2 molecule, the energy of $\sigma 2p_z$ is more than π_{2px} and π_{2py}.

11.

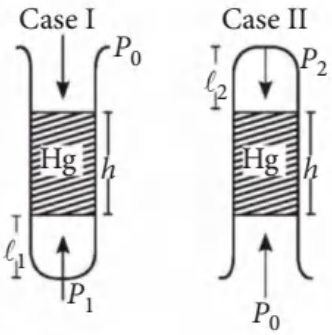

A gas column is trapped between closed end of a tube and a mercury column of length (h) when this tube is placed with its open end upwards the length of gas column is (ℓ_1), the length of gas column becomes (ℓ_2) when open end of tube is held downwards. Find atmospheric pressure in terms of height of Hg column.

(a) $\frac{h(\ell_1 - \ell_2)}{(\ell_1 + \ell_2)}$ (b) $\frac{h(\ell_1 + \ell_2)}{\ell_2 - \ell_1}$

(c) $h\left(\frac{(\ell_1 \times \ell_2)}{\ell_2 - \ell_1}\right)$ (d) None of these

12. For the element X, student Riya measured its radius as 102 nm, student Rajat as 203 nm. and Aman as 100 nm, using same apparatus. Their teacher explained that measurements were correct by saying that recorded values by three students were

(a) crystal, van der Waal and covalent radii

(b) covalent, crystal and van der Waal radii

(c) van der Waal, ionic and covalent radii

(d) none is correct.

13. The molar composition of polluted air is as follows :

Gas	At. wt.	Mole percentage
Oxygen	16	16%
Nitrogen	14	80%
Carbon dioxide	—	03%
Sulphur dioxide	—	01%

What is the average molecular weight of the given polluted air? (Given, atomic weights of C and S are 12 and 32 respectively.)

(a) 28.51 (b) 50.08 (c) 29.48 (d) 45.12

14. 0.395 g of an organic compound by Carius method for the estimation of sulphur gave 0.582 g of $BaSO_4$. The percentage of sulphur in the compound is

(a) 20.24 (b) 35 (c) 40 (d) 45

15. An electron in a hydrogen like atom makes transition from a state in which its de-Broglie wavelength is λ_1 to a state where its de-Broglie wavelength is λ_2 then wavelength of photon (λ) generated will be

(a) $\lambda = \lambda_1 - \lambda_2$ (b) $\lambda = \frac{4mc}{h}\left\{\frac{\lambda_1^2\lambda_2^2}{\lambda_1^2 - \lambda_2^2}\right\}$

(c) $\lambda = \sqrt{\frac{\lambda_1^2\lambda_2^2}{\lambda_1^2 - \lambda_2^2}}$ (d) $\lambda = \frac{2mc}{h}\left\{\frac{\lambda_1^2\lambda_2^2}{\lambda_1^2 - \lambda_2^2}\right\}$

SOLUTIONS

1. **(a) :** B forms double salt with $Al_2(SO_4)_3$ and thus, may be K_2SO_4. $(A) + S \longrightarrow (B)\ K_2SO_4$

$\because$ 1.743 g K_2SO_4 is obtained by 1.422 g of A

$\therefore$ 174 g K_2SO_4 is obtained by $\frac{1.422 \times 174}{1.743} = 142$ g of A

$\therefore$ 174 g K_2SO_4 requires 32 g of S

$\therefore$ 1.743 g K_2SO_4 requires $\frac{32 \times 1.743}{174} = 0.32$ g of S

Thus, given data confirms that (B) is K_2SO_4.

Now, $2(A) + S \longrightarrow K_2SO_4$

(A) potassium salt

M. wt. of $(A) \times 2 = 142$ $\therefore$ M. wt. of $(A) = 71$

Since (A) is potassium salt

$\therefore$ Molecular weight of left component = 71 – 39 = 32

Thus, salt is KO_2.

2. **(a)**

3. **(d) :** The equilibrium given as,

$2SO_{3(g)} \rightleftharpoons 2SO_{2(g)} + O_{2(g)}$

$\therefore\ K_p = \frac{p_{SO_2}^2 p_{O_2}}{p_{SO_3}^2} = \frac{0.6 \times 0.6 \times 0.4}{0.3 \times 0.3} = 1.6$ bar

Upon adjustment, K_p does not change,

$\therefore$ 1.6 bar $= K_p = \frac{x^2 p_{O_2}}{x^2}$

Partial pressure of oxygen = 1.6 bar

4. **(b)**

5. **(b) :** $\underset{X}{Al_2O_3} + 3C + Cl_2 \longrightarrow \underset{Y}{2AlCl_3} + 3CO$

Hydrated chloride on heating gives

$2Al(H_2O)_6Cl_3 \xrightarrow[\sim 400°C]{\text{strong heating}} ZAl_2O_3 + 9H_2O + 6HCl$

Al and Cl present in $AlCl_3$. Thus,

$2Al_{(s)} + 6HCl_{(aq)} \longrightarrow 2Al^{3+}_{(aq)} + 6Cl^-_{(aq)} + 3H_{2(g)}$

$2Al + 6HNO_{3(conc.)} \longrightarrow Al_2O_3 + 6NO_2 + 3H_2O$

Thin protective layer of Al_2O_3 on the surface of metal causes passivation.

$AlCl_3 + 4LiH \longrightarrow LiAlH_4 + 3LiCl$

6. **(a) :** For the given reaction, $N_2 + 3H_2 \longrightarrow 2NH_3$

Equivalent weight of $N_2(y_2) = x_2/6$

Equivalent weight of $NH_3(y_1) = x_1/3$

$y_1 - y_2 = \frac{x_1}{3} - \frac{x_2}{6} = \frac{2x_1 - x_2}{6}$

7. **(a)**

8. **(b) :** According to first two of thermodynamics,

$\Delta E = q + w$

For experiment I $q = +100$ J $w = -200$ J

$\Delta E = 100 - 200 = -100$ J $= X$

For experiment II $q = +200$ J $w = +200$ J

$\Delta E = 200 + 200 = 400$ J $= Y$

For experiment III $q = -400$ J $w = -100$ J

$\Delta E = -400 - 100 = -500$ J $= Z$

Thus, $Y > X > Z$.

9. **(b) :** $C_3H_{8(g)} + \underset{(A)}{3H_2O_{(g)}} \rightarrow \underbrace{3CO_{(g)} + 7H_{2(g)}}_{\text{Syn gas}}$

$\underset{(X)}{CO_{(g)} + H_2O_{(g)}} \xrightarrow{Fe_2O_3/Cr_2O_3} \underset{(Y)}{CO_{2(g)}} + \underset{(Z)}{H_{2(g)}}$

10. **(d)**

11. **(b) :** For gas $P_1 = (P_0 + h)$ $P_2 = (P_0 - h)$

$V_1 = \pi r^2 \ell_1$ $V_2 = \pi r^2 \ell_2$

at const. T and moles.

$P_1V_1 = P_2V_2$; $(P_0 + h)\pi r^2 \ell_1 = (P_0 - h)\pi r^2 \ell_2$

$P_0\ell_1 + h\ell_1 = P_0\ell_2 - h\ell_2$; $P_0\ell_2 - P_0\ell_1 = h\ell_1 + h\ell_2$

$P_0 = \left(\frac{h(\ell_1 + \ell_2)}{(\ell_2 - \ell_1)}\right)$ cm of Hg column

12. **(a)**

13. **(c) :** $M_{avg} = \frac{\sum_{j=1}^{j=n} n_j M_j}{\sum_{j=1}^{j=n} n_j}$ Here $\sum_{j=1}^{j=n} n_j = 100$

$M_{avg} = \frac{16 \times 32 + 80 \times 28 + 44 \times 3 + 64 \times 1}{100} = 29.48$

14. **(a) :** Mass of $BaSO_4 = 0.582$ g

We know, $\underset{233}{BaSO_4} = \underset{32}{S}$

233 g of $BaSO_4$ contains sulphur = 32 g

0.582 g of $BaSO_4$ contains sulphur $= \frac{32}{233} \times 0.582$

Percentage of sulphur $= \frac{\text{wt. of sulphur}}{\text{wt. of compound}} \times 100$

$= \frac{32 \times 0.582}{233 \times 0.395} \times 100 = 20.24\%$

15. **(d) :** $hc/\lambda = E_2 - E_1 = KE_2 - KE_1$

$\therefore\ \lambda = \frac{h}{mV}$, $(mV)^2 = \left(\frac{h}{\lambda}\right)^2$, $\frac{1}{2}\frac{m^2V^2}{m} = \frac{1}{2m}\frac{h^2}{\lambda^2}$

$\therefore\ \frac{hc}{\lambda} = \frac{h^2}{2m\lambda_2^2} - \frac{h^2}{2m\lambda_1^2}$ $\therefore\ \lambda = \frac{2mc}{h}\left\{\frac{\lambda_1^2\lambda_2^2}{\lambda_1^2 - \lambda_2^2}\right\}$

PRACTICE PAPER

NEET

Exam on
26th July 2020

1.

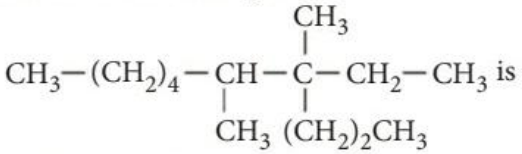

IUPAC name of the compound,

(a) 3,4-dimethyl-3-*n*-propylnonane
(b) 4-ethyl-4,5-dimethyldecane
(c) 6,7-dimethyl-7-*n*-propylnonane
(d) 6,7-dimethyl-7-ethyldecane.

2. Which of the following increasing order is not correct as mentioned in the property with it?
(a) $HClO < HClO_2 < HClO_3 < HClO_4$ (thermal stability)
(b) $HClO_4 < HClO_3 < HClO_2 < HClO$ (oxidising power)
(c) $F^- < Cl^- < Br^- < I^-$ (reducing nature)
(d) $HIO_4 < ICl < I_2 < HI$ (oxidation number of iodine)

3. Which of the following pairs of isomers is not correctly matched with its type of isomerism?
(a) $[Co(NH_3)_6][Cr(CN)_6]$ and $[Cr(NH_3)_6][Co(CN)_6]$ – Coordination isomerism
(b) $[Co(NH_3)_5NO_2]Cl_2$ and $[Co(NH_3)_5ONO]Cl_2$ – Linkage isomerism
(c) $[Co(py)_2(H_2O)_2Cl_2]Cl$ and $[Co(py)_2(H_2O)Cl_3]H_2O$ – Coordination isomerism
(d) $[Pt(NH_3)_4Br_2]Cl_2$ and $[Pt(NH_3)_4Cl_2]Br_2$ – Ionisation isomerism

4. Proteins are denatured in
(a) mouth (b) stomach
(c) small intestine (d) large intestine.

5.

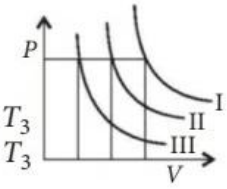

I, II, III are three isotherms respectively at T_1, T_2 and T_3. Temperature will be in order

(a) $T_1 = T_2 = T_3$ (b) $T_1 < T_2 < T_3$
(c) $T_1 > T_2 > T_3$ (d) $T_1 > T_2 = T_3$

6.

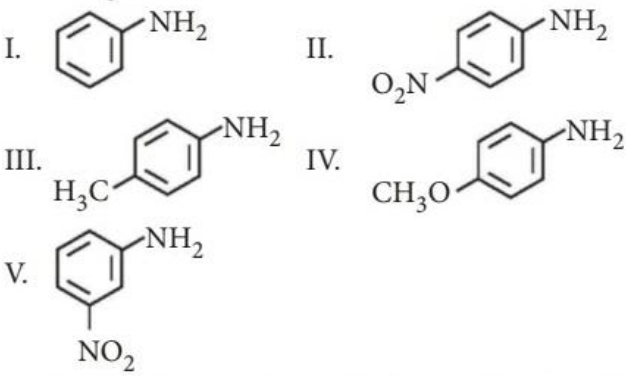

The correct order of increasing basic nature of the following bases is

(a) II < V < I < III < IV (b) V < II < I < III < IV
(c) II < V < I < IV < III (d) V < II < I < IV < III

7. $CH_3-C(CH_3)_2-CH=CH_2 \xrightarrow[H_2O_2,\ OH^-]{B_2H_6,\ THF} A$

The product *A* is

(a) $CH_3-C(CH_3)(OH)-CH(CH_3)-CH_3$

(b) $CH_3-C(OH)(CH_3)-CH(CH_3)-CH_3$

(c) $CH_3-C(CH_3)_2-CH_2-CH_2OH$

(d) $CH_2(OH)-C(CH_3)_2-CH_2-CH_3$

8. Phenol associates in benzene to a certain extent to form dimer. A solution containing 2.0×10^{-2} kg of

mtG

Last-minute check on your NEET readiness

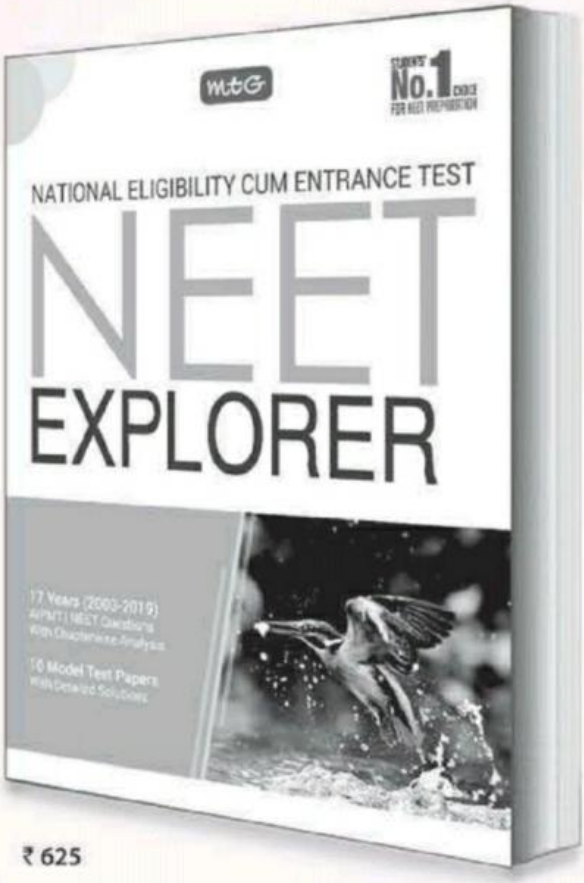

₹ 625

STUDENTS' No.1 CHOICE for NEET preparation

MTG's NEET Explorer helps students self-assess their readiness for success in NEET. Attempting the tests put together by MTG's experienced team of editors and experts strictly on the NEET pattern and matching difficulty levels, students can easily measure their preparedness for success.
Order now!

*Scan now with your smartphone or tablet**

HIGHLIGHTS:

- 10 Model Test Papers based on latest NEET syllabus
- Last 17 years' solved test papers of AIPMT / NEET
- Includes NEET 2019 solved paper
- Detailed solutions for self-assessment and to practice time management

mtG Learning Media

Available at all leading book shops throughout India.
For more information or for help in placing your order:
Call 0124-6601200 or email: info@mtg.in

**Application to read QR codes required*

Visit **www.mtg.in** for latest offers and to buy online!

phenol in 1.0 kg of benzene has its freezing point decreased by 0.69 K. The degree of association of phenol is (K_f for benzene = 5.12 K kg mol^{-1})

(a) 73.4% (b) 50.1% (c) 42.3% (d) 25.1%

9. Which of the following is not correct for ideal gas?

(a) $\left(\frac{\partial U}{\partial V}\right)_T = 0$ (b) $\left(\frac{\partial H}{\partial P}\right)_T = 0$

(c) $\left(\frac{\partial T}{\partial P}\right)_H = 0$ (d) $\left(\frac{\partial P}{\partial T}\right)_V = 0$

10. Among the following series of transition metal ions, the one where all metal ions have $3d^2$ electronic configuration is

(a) $Ti^{3+}, V^{2+}, Cr^{3+}, Mn^{4+}$
(b) $Ti^{+}, V^{4+}, Cr^{6+}, Mn^{7+}$
(c) $Ti^{4+}, V^{3+}, Cr^{2+}, Mn^{3+}$
(d) $Ti^{2+}, V^{3+}, Cr^{4+}, Mn^{5+}$.

11. If the equilibrium constants of the following equilibria,

$SO_2 + \frac{1}{2}O_2 \rightleftharpoons SO_3$ and $2SO_3 \rightleftharpoons 2SO_2 + O_2$

are given by K_1 and K_2 respectively, which of the following relation is correct?

(a) $K_2 = \left(\frac{1}{K_1}\right)^2$ (b) $K_1 = \left(\frac{1}{K_2}\right)^3$

(c) $K_2 = \left(\frac{1}{K_1}\right)$ (d) $K_2 = (K_1)^2$

12. Which of the following is an optically active compound?

(a) 1-Butanol (b) 1-Propanol
(c) 2-Chlorobutane (d) 4-Hydroxyheptane

13. Which one of the following products is formed when calcium salt of adipic acid is heated?

(a) 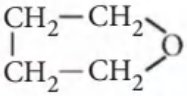
(b) 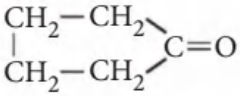
(c) 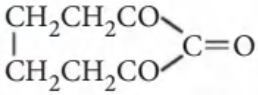
(d) 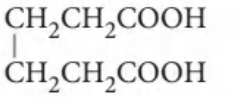

14. Which one of the following represents smallest quantity?

(a) 1850 ng (b) 1.85×10^{-4} g
(c) 1.85×10^{3} μg (d) 1.85×10^{-6} kg

15. Which of the following systems is most stable for a chelate?

(a) Two fused cyclic system
(b) Three fused cyclic system
(c) Four fused cyclic system
(d) Five fused cyclic system

16. Which of the following exhibits aromaticity by using Huckel's rule?

(a) 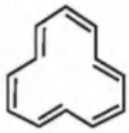
(b) 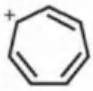
(c) 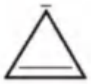
(d) 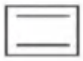

17. The order of reactivity of methyl halides in the formation of Grignard reagent is

(a) $CH_3I > CH_3Br > CH_3Cl$
(b) $CH_3Cl > CH_3Br > CH_3I$
(c) $CH_3Br > CH_3Cl > CH_3I$
(d) $CH_3Br > CH_3I > CH_3Cl$

18.

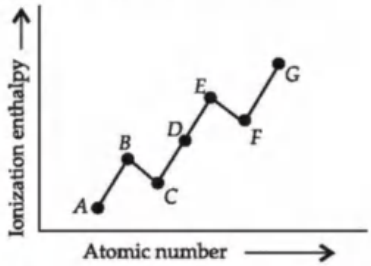

The ionization enthalpies of second period elements vary with atomic numbers as

The elements present at points *B* and *E* are

(a) Be, C (b) B, N (c) Be, O (d) Be, N

19. The structure of the compound that gives a tribromo derivative on treatment with bromine water is

(a) 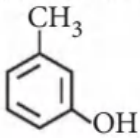
(b) 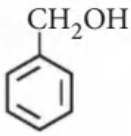
(c) 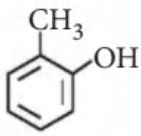
(d) 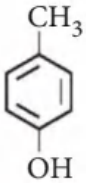

20. Two solutions of *X* and *Y* electrolytes are taken in two beakers and diluted by adding 500 mL of water. Λ_m of *X* increases by 1.5 times while that of *Y* increases by 20 times, what could be the electrolytes *X* and *Y*?

(a) *X* – NaCl, *Y* – KCl
(b) *X* – NaCl, *Y* – CH_3COOH
(c) *X* – KOH, *Y* – NaOH
(d) *X* – CH_3COOH, *Y* – NaCl

21. During adsorption the change in enthalpy is negative and the magnitude of negative value

(a) goes on increasing
(b) goes on decreasing
(c) remains same
(d) first increases then decreases.

22. C_2H_5OH and C_6H_5OH can be distinguished by
(a) $Br_2 + H_2O$ (b) $FeCl_3$
(c) $I_2 + NaOH$ (d) both (b) and (c).

23. Which transition in the hydrogen atomic spectrum will have the same wavelength as the transition, $n = 4$ to $n = 2$ of He^+ spectrum?
(a) $n = 4$ to $n = 3$ (b) $n = 3$ to $n = 2$
(c) $n = 4$ to $n = 2$ (d) $n = 2$ to $n = 1$

24.

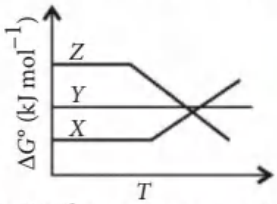

In the following Ellingham diagram *X*, *Y* and *Z* represents graph for metal oxides. Select the correct option.
(a) *Y* will reduce oxide *Z*.
(b) *Y* will reduce oxide *X*.
(c) *Z* will reduce oxide *X*.
(d) *Z* will reduce oxide *Y*.

25. A salt on treatment with dilute HCl gives a pungent smelling gas and a yellow precipitate. The salt gives green-flame test and a yellow precipitate with potassium chromate. The salt is
(a) $NiSO_4$ (b) BaS_2O_3 (c) PbS_2O_3 (d) $CuSO_4$

26. Match the column I with column II and mark the appropriate choice.

Column I	Column II
(A) Electrical industry	(i) Zinc
(B) Batteries	(ii) Steel
(C) Gutter pipes	(iii) Copper
(D) Gas stoves	(iv) Cast iron

(a) (A) → (i), (B) → (ii), (C) → (iii), (D) → (iv)
(b) (A) → (ii), (B) → (iii), (C) → (iv), (D) → (i)
(c) (A) → (iv), (B) → (iii), (C) → (ii), (D) → (i)
(d) (A) → (iii), (B) → (i), (C) → (iv),(D) → (ii)

27. An organic compound '*A*' having molecular formula, C_2H_3N on reduction gave another compound '*B*'. Upon treatment with nitrous acid '*B*' gave ethyl alcohol. On warming with chloroform and alcoholic KOH, '*B*' forms an offensive smelling compound '*C*'. The compound '*C*' is
(a) $CH_3CH_2NH_2$ (b) $CH_3CH_2N{\overset{\rightarrow}{=}}C$
(c) $CH_3C{\equiv}N$ (d) CH_3CH_2OH

28. Match the plots given in List I with their slopes given in List II and select the correct answer using the codes given below the lists :

	List I		List II
P.	*C vs t* (abscissa) for zero order reaction	1.	Unity
Q.	log *C vs t* (abscissa) for first order reaction	2.	Zero
R.	$\left(-\frac{dC}{dt}\right)$ *vs C* for zero order reaction	3.	$-k$
S.	$\ln\left(-\frac{dC}{dt}\right)$ *vs* ln *C* for first order reaction	4.	$-\frac{k}{2.303}$

	P	Q	R	S
(a)	4	3	2	1
(b)	3	4	2	1
(c)	2	4	3	1
(d)	3	2	4	1

29. The decreasing order of boiling points of the following hydrides is
(a) $H_2O > SbH_3 > AsH_3 > PH_3 > NH_3$
(b) $H_2O > NH_3 > SbH_3 > AsH_3 > PH_3$
(c) $H_2O > SbH_3 > NH_3 > AsH_3 > PH_3$
(d) $H_2O > PH_3 > AsH_3 > SbH_3 > NH_3$

30. Which of the following enzymes are used to convert starch into alcohol?
(a) Maltase, diastase (b) Invertase, zymase
(c) Diastase, maltase, zymase
(d) Invertase, diastase, zymase

31. Which of the following represents the correct decreasing order of relative reactivity towards an electrophile, E^+ ?
(a) $C_6H_5 - CH_3$, p-$CH_3 - C_6H_4 - CH_3$, p-$CH_3 - C_6H_4 - NO_2$, p-$NO_2 - C_6H_4 - NO_2$
(b) p-$CH_3 - C_6H_4 - CH_3$, p-$CH_3 - C_6H_4 - NO_2$, p-$NO_2 - C_6H_4 - NO_2$, $C_6H_5 - CH_3$
(c) p-$CH_3 - C_6H_4 - NO_2$, $C_6H_5 - CH_3$, p-$CH_3 - C_6H_4 - CH_3$, p-$NO_2 - C_6H_4 - NO_2$
(d) p-$CH_3 - C_6H_4 - CH_3$, $C_6H_5 - CH_3$, p-$CH_3 - C_6H_4 - NO_2$, p-$NO_2 - C_6H_4 - NO_2$

32. A metal nitrate reacts with KI to give a black precipitate which on addition of excess of KI converts into orange colour solution. The cation of metal nitrate is
(a) Hg^{2+} (b) Bi^{3+} (c) Pb^{2+} (d) Cu^+

33. An acid solution has a pH = 6. It is diluted 100 times, the pH of the resultant solution would be
(a) 5.95 (b) 6.95 (c) 7 (d) 8

34. Which amino acid has imidazole ring?
(a) Alanine (b) Leucine
(c) Tyrosine (d) Histidine

35.

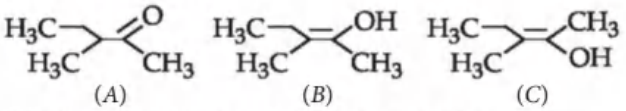

The incorrect statement concerning the structures of *A*, *B* and *C* is

(*A*) (*B*) (*C*)

(a) *A*, *B* and *C* are resonance structures
(b) *A*, *B* and *A*, *C* are tautomers
(c) *B* and *C* are geometrical isomers
(d) *B* and *C* are diastereomers.

36. Which complex compound obeys 18-electron rule?
(a) $[V(CO)_5]$ (b) $[Fe(NH_3)_6]^{2+}$
(c) $[Ni(CO)_6]$ (d) $[Mn(H_2O)_6]^{2+}$

37. Which of these does not contain —COOH group?
(a) Aspirin (b) Benzoic acid
(c) Picric acid (d) Salicylic acid

38. The number of radial nodes and angular nodes for *d*-orbital can be represented as
(a) $(n-2)$ radial nodes + 1 angular node $= (n-1)$ total nodes
(b) $(n-1)$ radial nodes + 1 angular node $= (n-1)$ total nodes
(c) $(n-3)$ radial nodes + 2 angular nodes $= (n-l-1)$ total nodes
(d) $(n-3)$ radial nodes + 2 angular nodes $= (n-l)$ total nodes

39. Cerium ($Z = 58$) is an important member of the lanthanides. Which of the following statements about cerium is incorrect?
(a) The common oxidation states of cerium are + 3 and + 4.
(b) The + 3 oxidation state of cerium is more stable than the + 4 oxidation state.
(c) The + 4 oxidation state of cerium is not known in solutions.
(d) Cerium (IV) acts as an oxidising agent.

40. In which of the given reactions do we find α, β-unsaturated carbonyl compounds undergoing a ring closure reaction with conjugated dienes?
(a) Perkin reaction (b) Diels–Alder reaction
(c) Claisen rearrangement
(d) Hofmann reaction

41. The non-breakable plastic household crockery is prepared by using
(a) melamine and tetrafluoroethane
(b) malonic acid and hexamethyleneamine
(c) melamine and vinyl acetate
(d) melamine and formaldehyde.

42. Match List I with List II and select the correct answer using the codes given below the lists :

	List I		List II
P.	Heavy water	(i)	Bicarbonates of Mg and Ca in water
Q.	Temporary hard water	(ii)	No foreign ions in water
R.	Soft water	(iii)	D_2O
S.	Permanent hard water	(iv)	Sulphates and chlorides of Mg and Ca in water

Code :
(a) P-(iii), Q-(iv), R-(ii), S-(i)
(b) P-(ii), Q-(i), R-(iii), S-(iv)
(c) P-(ii), Q-(iv), R-(iii), S-(i)
(d) P-(iii), Q-(i), R-(ii), S-(iv)

43. Which one of the following sequences represents the correct increasing order of bond angles in the given molecules ?
(a) $H_2O < OF_2 < OCl_2 < ClO_2$
(b) $OCl_2 < ClO_2 < H_2O < OF_2$
(c) $OF_2 < H_2O < OCl_2 < ClO_2$
(d) $ClO_2 < OF_2 < OCl_2 < H_2O$

44. Identify '*D*' in the following reaction :

$$CH{\equiv}CH + CH_3MgBr \xrightarrow[-CH_4]{} A \xrightarrow[\text{(ii) } H_3O^+]{\text{(i) } CO_2} B \xrightarrow{HgSO_4/H_2SO_4} C \xrightarrow{\text{Tautomerisation}} D$$

(a) HOOC—CH_2—COOH
(b) OHC—CH_2—COOH
(c) OHC—CH_2—CHO
(d) HO—CH=CH—COOH

45. Which of the following is present in animals like cow, buffaloes, etc. to digest compound like paper, cloth, etc.?
(a) Urease (b) Cellulase
(c) Lipase (d) Sucrase

SOLUTIONS

1. (b) :

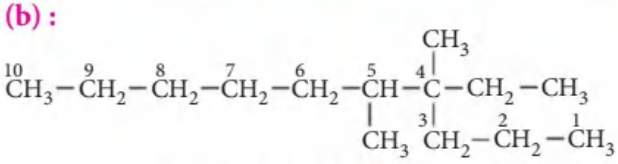

4-Ethyl-4,5-dimethyldecane

2. (d): Increasing oxidation number of iodine is in the order :

$HI < I_2 < ICl < HIO_4$

3. **(c) :** $[Co(py)_2(H_2O)_2Cl_2]Cl$ and $[Co(py)_2(H_2O)Cl_3]H_2O$ show hydrate isomerism.

4. **(b) :** In stomach pH is 2 (acidic) therefore, proteins get denatured.

5. **(c) :** Draw a line at constant pressure parallel to volume-axis. Take volume corresponding to each temperature.
From volume axis, $V_1 > V_2 > V_3$
Hence, $T_1 > T_2 > T_3$.

6.

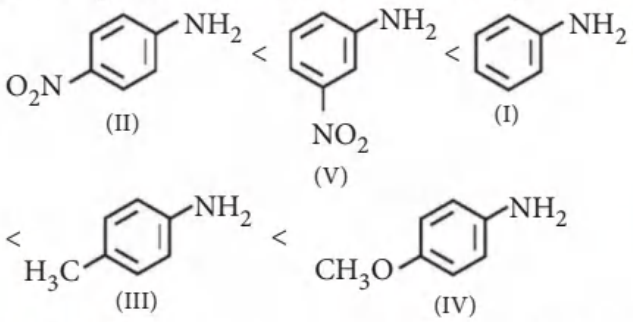

(a) : $—OCH_3$ is strongest electron releasing group (+*M* effect) which opposes most the dispersion of lone pair of electrons of nitrogen into the ring. Thus, $—OCH_3$ being at *para* position imparts highest basicity. $—NO_2$ being at *meta* position stabilises the electron pair of nitrogen only by –*I* effect. While $—NO_2$ being present at *para* position due to –*M* effect and –*I* effect stabilises the lone pair of electrons of nitrogen most and imparts least basicity.

7. **(c) :** It is a hydroboration oxidation reaction. It is the addition of H_2O according to anti-Markownikoff's rule. Hence, terminal carbon gets the —OH group.

8. **(a) :** $M_{2(obs.)} = \dfrac{K_f \times w \times 1000}{W \times \Delta T_f}$

$$= \frac{5.12 \times 2.0 \times 10^{-2} \times 1000}{1.0 \times 0.69} = 148.4$$

Calculated molecular mass of phenol = 94

$$i = \frac{M_{2(cal.)}}{M_{2(obs.)}} = \frac{94}{148.4} = 0.633$$

$$\underset{1-\alpha}{2C_6H_5OH} \rightleftharpoons \underset{\alpha/2}{(C_6H_5OH)_2}$$

Total species $= (1-\alpha) + \dfrac{\alpha}{2} = 1 - \dfrac{\alpha}{2}$

$i = \dfrac{1-\alpha/2}{1}$ or $\dfrac{\alpha}{2} = 1 - i$

or $\alpha = 2(1 - i) = 2(1 - 0.633) = 0.734 = 73.4\%$

9. **(d) :** The forces of attraction between the molecules of an ideal gas are negligible so

$$\left(\frac{\partial U}{\partial V}\right)_T = 0, \left(\frac{\partial H}{\partial P}\right)_T = 0 \text{ and } \left(\frac{\partial T}{\partial P}\right)_H = 0.$$

10. **(d) :** $Ti(Z = 22) \rightarrow 3d^2 4s^2$; $Ti^{2+} \rightarrow 3d^2$
$V(Z = 23) \rightarrow 3d^3 4s^2$; $V^{3+} \rightarrow 3d^2$
$Cr(Z = 24) \rightarrow 3d^5 4s^1$; $Cr^{4+} \rightarrow 3d^2$
$Mn(Z = 25) \rightarrow 3d^5 4s^2$; $Mn^{5+} \rightarrow 3d^2$

11. **(a) :** $SO_2 + \frac{1}{2}O_2 \rightleftharpoons SO_3$

$$K_1 = \frac{[SO_3]}{[SO_2][O_2]^{1/2}} \quad ...(i)$$

$$2SO_3 \rightleftharpoons 2SO_2 + O_2$$

Thus, $K_2 = \dfrac{[SO_2]^2[O_2]}{[SO_3]^2}$ ...(ii)

Comparing (i) and (ii) we get,

$$K_2 = \frac{1}{K_1^2} \text{ or } K_2 = \left(\frac{1}{K_1}\right)^2$$

12. **(c) :** $CH_3—CH_2—\overset{*}{\underset{\underset{Cl}{|}}{C}}H—CH_3$

2-Chlorobutane contains a chiral carbon atom and hence, is optically active compound.

13.

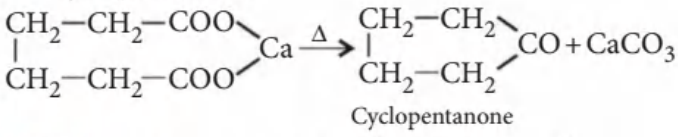

(b) : Calcium salt of adipic acid on heating gives cyclopentanone.

14. **(a) :** 1850 ng = 1850×10^{-9} g = 1.85×10^{-6} g
1.85×10^3 μg = $1.85 \times 10^3 \times 10^{-6}$ g = 1.85×10^{-3} g
1.85×10^{-6} kg = $1.85 \times 10^{-6} \times 10^3$ g = 1.85×10^{-3} g

15. **(d) :** Greater is the number of chelate rings, greater is stability of the chelate. Hence, five fused cyclic system is most stable for a chelate.

16. **(b) :**

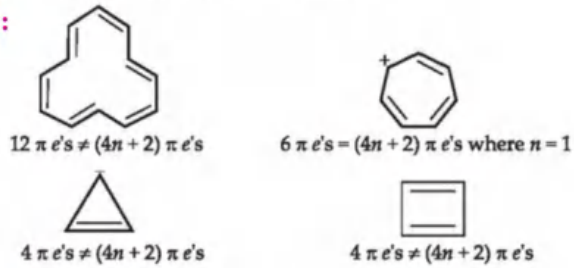

17. **(a) :** Among alkyl halides, iodides are least stable, hence these form Grigand reagent easily. Hence, the correct order of reactivity in formation of Grignard reagent is

$CH_3I > CH_3Br > CH_3Cl$

18. (d): The electronic configuration of Be = $1s^2, 2s^2$ (Fully filled).
The electronic configuration of N = $1s^2, 2s^2, 2p^3$ (Half filled).
Due to stable electronic configuration of Be and N the *IE* of these elements is more than elements of the next group.

19. (a)

20. (b): Electrolyte *X* is strong electrolyte as on dilution the number of ions remains same, only interionic attraction decreases and hence, not much increase in Λ_m is seen. While *Y* is a weak electrolyte since, Λ_m for a weak electrolyte like CH_3COOH increases significantly on dilution.

21. (b): During adsorption the –ve value of ΔH goes on decreasing because as adsorption proceeds number of adsorption sites decreases and hence, exothermicity decreases.

22. (d): C_2H_5OH and C_6H_5OH can be distinguished by neutral $FeCl_3$ solution or I_2 + NaOH solution. C_2H_5OH gives iodoform test with I_2 + NaOH solution while phenol does not give yellow ppt. of iodoform.

$$C_2H_5OH + 4I_2 + 6NaOH \xrightarrow{\Delta} \underset{\text{Iodoform}}{CHI_3} + HCOONa + 5NaI + 5H_2O$$

$C_6H_5OH + I_2 + NaOH \rightarrow$ No reaction

C_6H_5OH reacts with neutral $FeCl_3$ solution to give purple colour while C_2H_5OH does not give any colour with neutral $FeCl_3$ solution.

23. (d): For He^+ ion,

$$\frac{1}{\lambda} = Z^2R\left[\frac{1}{n_1^2} - \frac{1}{n_2^2}\right] \Rightarrow (2)^2R\left[\frac{1}{2^2} - \frac{1}{4^2}\right] = \frac{3R}{4}$$

For hydrogen atom, $\frac{1}{\lambda} = R\left[\frac{1}{n_1^2} - \frac{1}{n_2^2}\right]$

$$\frac{3R}{4} = R\left[\frac{1}{n_1^2} - \frac{1}{n_2^2}\right] \text{ or } \frac{1}{n_1^2} - \frac{1}{n_2^2} = \frac{3}{4}$$

$n_1 = 1$ and $n_2 = 2$.

24. (a): $\Delta G°$ of *Y* is less than *Z* and hence, it will reduce oxide of *Z*.

25. (b): Since, the salt on treatment with dil. HCl give a pungent smelling gas (SO_2) and a yellow ppt., it must contain $S_2O_3^{2-}$ (thiosulphate ion) and further since it gives green flame test, it must contain Ba^{2+} ion. Therefore, salt is BaS_2O_3.

26. (d)

27. (b):

$$\underset{\text{Methyl cyanide}\ (A)}{CH_3-C\equiv N} \xrightarrow{\text{Reduction}} \underset{\text{Ethanamine}\ (B)}{CH_3CH_2NH_2} \xrightarrow{\text{HONO}} \underset{\text{Ethanol}}{CH_3CH_2OH}$$

$$\underset{(B)}{CH_3CH_2NH_2} \xrightarrow{CHCl_3,\ KOH} \underset{\text{Ethyl isocyanide}\ (C)}{CH_3CH_2N\equiv C}$$

28. (b): (P) For a zero order reaction, $C = C_0 - kt$

(Q) For a first order reaction,

$$\log C = \log C_0 - \frac{k}{2.303} \times t$$

(R) For a zero order reaction, $-\frac{dC}{dt} = k$ (constant)

Hence, slope of $-\frac{dC}{dt}$ *vs* $C = 0$

(S) For a first order reaction, $-\frac{dC}{dt} = kC$,

$$\ln\left(-\frac{dC}{dt}\right) = \ln k + \ln C$$

Hence, plot of $\ln\left(-\frac{dC}{dt}\right)$ against $\ln C$ will have slope equal to unity.

29. (c): H_2O and NH_3 have abnormally high boiling points because of their tendency to form hydrogen bonds. NH_3 has higher boiling point than phosphine and the boiling point increases down the group because of increase in size. Hence, the order of boiling point will be

$$H_2O > SbH_3 > NH_3 > AsH_3 > PH_3$$

30. (c):

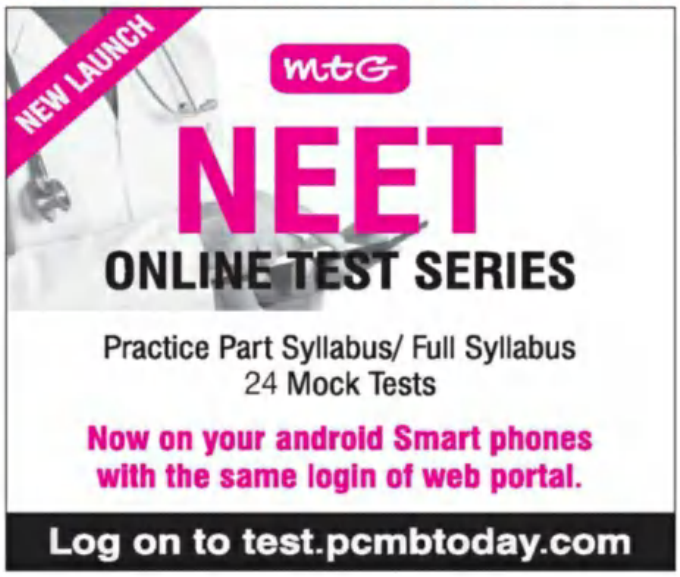

$$\underset{\text{Starch}}{(C_6H_{10}O_5)_n} \xrightarrow{\text{Diastase}} \underset{\text{Maltose}}{C_{12}H_{22}O_{11}} \xrightarrow{\text{Maltase}} \underset{\text{Glucose}}{C_6H_{12}O_6} \xrightarrow{\text{Zymase}} \underset{\text{Ethanol}}{C_2H_5OH} + CO_2$$

31. (d): p-$CH_3—C_6H_4—CH_3$ with two electron donating methyl groups is the most reactive, followed by $CH_3—C_6H_5$ with one methyl group. Out of the remaining, p-CH_3 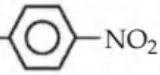 with one electron withdrawing $—NO_2$ group is more reactive than NO_2 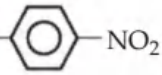 NO_2 with two nitro groups.

32. (b): $Bi(NO_3)_{2(aq)} + 3KI_{(aq)} \rightarrow \underset{\text{Black ppt.}}{BiI_{3(s)}} + 3KNO_{3(aq)}$

$BiI_{3(s)} + KI_{(aq)} \rightarrow \underset{\text{Orange colour}}{K[BiI_4]}$

33. (b): pH = 6 or $[H^+] = 10^{-6}$; when it is diluted 100 times.

i.e., $[H^+] = 10^{-6} \times 10^{-2} = 10^{-8}$

But pH of an acid cannot exceed 7. Here we should also consider $[H^+]$ that comes from water.

Now $[H^+] = [H^+]$ from HCl + $[H^+]$ from H_2O

$= 10^{-8} + 10^{-7} = 10^{-8} + 10 \times 10^{-8} = 11 \times 10^{-8}$

pH = $-\log(11 \times 10^{-8}) = -(1.0413 - 8) = 6.9587$

34.

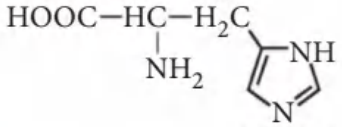

(d): Histidine is the unique amino acid which contains imidazole ring.

Histidine Imidazole ring

35. (a) :

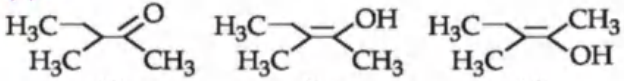

(A) (B) (C)

A, *B* and *A*, *C* are tautomers to each other. *B* and *C* are geometrical isomers as their methyl groups can be *cis* and *trans* position to each other. Also all geometrical isomers are diastereomers to each other.

36. (b): The complex which contains 18 valence electrons, follows 18-electron rule.

(a) $[V(CO)_5]$: The number of valence electrons $= 5 + (2 \times 5) = 15\ e^-$

(b) $[Fe(NH_3)_6]^{2+}$: The number of valence electrons $= 6 + (6 \times 2) = 6 + 12 = 18\ e^-$

(c) $[Ni(CO)_6]$, : The number of valence electrons $= 10 + (2 \times 6) = 22\ e^-$

(d) $[Mn(H_2O)_6]^{2+}$: The number of valence electrons $= 5 + (6 \times 2) = 17\ e^-$

Thus, only $[Fe(NH_3)_6]^{2+}$ follows 18-electron rule.

37. (c) : Picric acid does not contain —COOH group. It is 2, 4, 6-trinitrophenol.

38. (d): Total number of nodes = $n - 1$

For d-orbital, radial nodes = $n - l - 1 = n - 3$ and there are 2 angular nodes.

The number of angular nodes is given by l. *i.e.*, for p, 1 angular node, for d, 2 angular nodes and so on.

39. (c) : + 3 and + 4 states are shown by Ce in aqueous solution.

40.

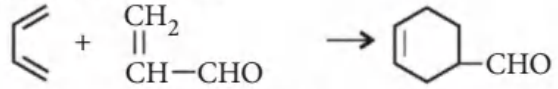

(b): The addition of α, β-unsaturated carbonyl compound, with conjugated diene is called Diels–Alder reaction.

Diene Acrolein (Dienophile) Adduct

41.

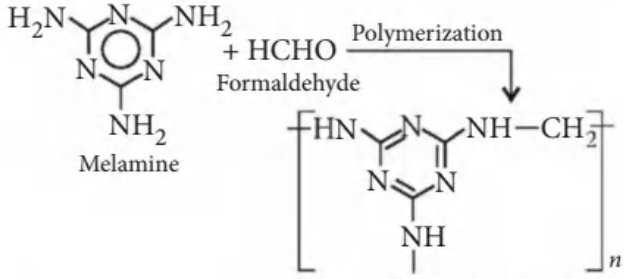

(d): The non-breakable plastic household crockery is made from copolymer of formaldehyde (HCHO) and melamine.

Melamine-formaldehyde polymer

42. (d)

43.

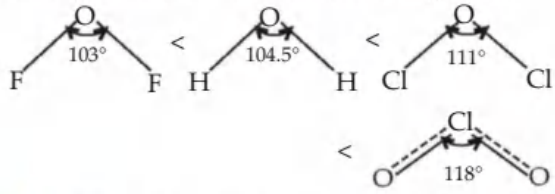

(c) : H_2O is sp^3 hybridised with bond angle 104.5° due to presence of two lone pairs. OF_2 has structure similar to H_2O with bond angle 103° due to higher electronegativity of fluorine. OCl_2 also has similar structure with bond angle 111° because of steric crowding of two chlorine atoms. However, ClO_2 has π-bond character with an odd electron so that bond angle is 118°. Thus, four compounds can be arranged in order of their bond angles, as

44.

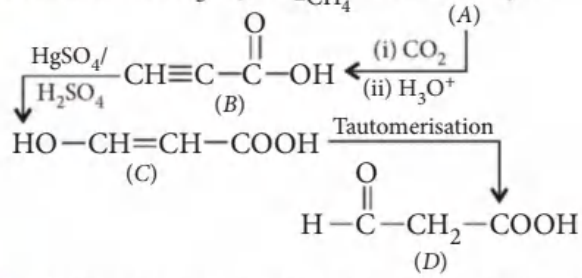

(b): $CH{\equiv}CH + CH_3MgBr \xrightarrow[-CH_4]{} \underset{(A)}{CH{\equiv}CMgBr}$

45. (b): Cellulase enzyme is present in the stomach of grazing mammals. It digests cellulose.

GET SET GO for JEE

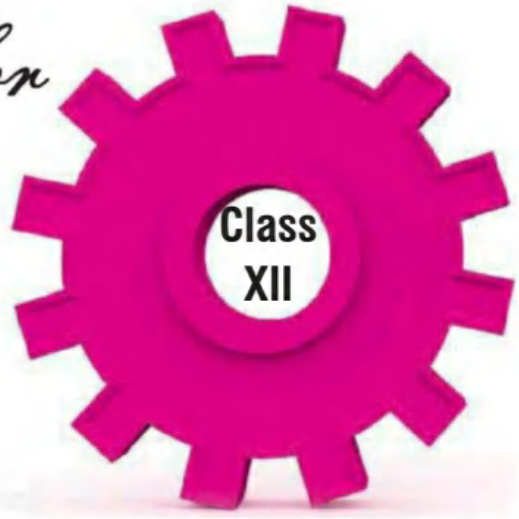

with exclusive and brain storming MCQs

Practicing these MCQs help to strengthen your concepts and give you extra edge in your JEE preparation

Only One Option Correct Type

1. Pure water is saturated with pure solid AgCl, a silver rod is placed in the solution and the potential is measured against normal calomel electrode at 25°C. This experiment is then repeated with a saturated solution of AgI. If the difference in potential is 0.177 V, what is the ratio of solubility product (K_{sp}) of AgCl and AgI at the temperature of the experiment ? (In both cases normal calomel electrode is cathode)

(a) 10^3 (b) 10^6 (c) 10^{-3} (d) 10^{-6}

2. pH of 0.1 M monobasic acid is measured to be 2. Its osmotic pressure at a given temperature T K is

(a) 0.1 RT (b) 0.11 RT
(c) 1.1 RT (d) 0.01 RT

3. Which of the following will produce isopropyl amine?

I. $(CH_3)_2CO \xrightarrow{NH_2OH} X \xrightarrow{LiAlH_4}$

II. $CH_3-CH_2-CHO \xrightarrow[heat]{NH_3} X \xrightarrow{LiAlH_4}$

III. $(CH_3)_2CH-OH + PCl_5 \longrightarrow X \xrightarrow{NH_3}$

IV. $CH_3-CH_2-CH_2-NH_2 \xrightarrow{heat}$

(a) I, II (b) II, III
(c) I, III (d) IV only

4. Match each coordination compound in column I with an appropriate pair of characteristics in column II and select the correct answer using the code given below :

	Column I		Column II
A.	$[Cr(NH_3)_4Cl_2]Cl$	1.	Paramagnetic and exhibits ionisation isomerism
B.	$[Ti(H_2O)_5Cl](NO_3)_2$	2.	Diamagnetic and exhibits *cis-trans* isomerism
C.	$[Pt(en)(NH_3)Cl]NO_3$	3.	Paramagnetic and exhibits *cis-trans*-isomerism
D.	$[Co(NH_3)_4(NO_3)_2]NO_3$	4.	Diamagnetic and exhibits ionisation isomerism

	A	B	C	D
(a)	4	2	3	1
(b)	3	1	4	2
(c)	2	1	3	4
(d)	1	3	4	2

5. Read the following reactions :

I. $H_3C-\overset{O}{\overset{\|}{C}}-OEt \xrightarrow[(ii)\ H^+]{(i)\ CH_3MgBr(excess)}$

II. $H-\overset{O}{\overset{\|}{C}}-OEt \xrightarrow[(ii)\ H^+]{(i)\ PhMgBr\ (excess)}$

III. $H-\overset{\overset{O}{\|}}{C}-OEt \xrightarrow[\text{(ii) } H^+]{\text{(i) } CH_3MgBr \text{ (excess)}}$

IV. $ClCH_2COOEt \xrightarrow[\text{(ii) } H^+]{\text{(i) } CH_3MgBr \text{ (excess)}}$

In which set of the reactions the product will be 3° alcohol?

(a) I, II, III (b) I, III
(c) II, IV (d) I, IV

6. Consider the following isolation/purification processes.

I. Heating impure metal with I_2 at 150 – 200°C and passing the resulting volatile iodide on hot tungsten filament at 1400°C to get the pure metal.

II. Heating the sulphide ore in air until a part is converted to oxide and then further heating in the absence of air to let the oxide react unchanged metal sulphide to get the metal.

III. Electrolysis of the molten electrolyte containing metal oxide and cryolite or fluorspar to obtain the metal.

The processes used for obtaining aluminium, titanium and lead are respectively

(a) I, II and III (b) II, III and I
(c) III, I and II (d) II, I and III

7. An ester (*A*) with molecular formula, $C_9H_{10}O_2$ was treated with excess of CH_3MgBr and the complex so formed was treated with H_2SO_4 to give an olefin (*B*). Ozonolysis of (*B*) gave a ketone with molecular formula C_8H_8O which shows +ve iodoform test. The structure of (*A*) is

(a) $C_6H_5COOC_2H_5$
(b) $C_2H_5COOC_6H_5$
(c) $H_3COCH_2COC_6H_5$
(d) $p-H_3CO-C_6H_4-COCH_3$

8. A certain hypohalite on treating with hot and conc. NaOH forms anions *P* and *Q*. Stable anion among *P* and *Q* can be obtained by neutralising its conjugate acid *X*.

Upon heating to very high temperature a compound *Y* is formed, which is used in estimation of a toxic gas which have 300 times stronger affinity for haemoglobin than dioxygen. Then which of the following statements are true?

(a) *X* is HI.
(b) *Y* is Cl_2O_5
(c) Final product, *Y* has total no. of bonds 5.
(d) *Y* on reacting with the toxic gas produces a gas which is used in fire extinguisher.

9. The density of solid argon is 1.65 g/mL at –233°C. If the argon atom is assumed to be sphere of radius 1.54×10^{-8} cm, what percentage of solid argon is apparently empty space ?

(a) 62% (b) 38% (c) 50% (d) 84%

10. The pair of compounds in which both the compounds give positive test with Tollens' reagent is

(a) glucose and sucrose (b) fructose and sucrose
(c) acetophenone and hexanal
(d) glucose and fructose.

More Than One Options Correct Type

11. $4\,AgNO_3 + 2H_2O + H_3PO_2 \xrightarrow{\text{boil}} 4Ag + \text{'}X\text{'} + \text{'}Y\text{'}$

If *X* is oxyacid of nitrogen and *Y* is oxyacid of phosphorous then correct statement(s) is/are

(a) *X* is HNO_3 (b) *Y* is H_3PO_4
(c) the oxidation number of 'P' changed from + 1 to +5
(d) all of these.

12. Which compound in each of the following pairs is most reactive to the conditions indicated?

I. 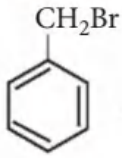

and

II. 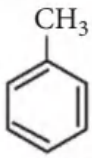

(KOH in CH_3OH)

III. 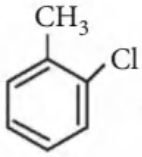

and

IV. 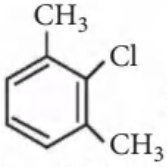

($NaNH_2$ in NH_3)

(a) I and III (b) II and III
(c) I and IV (d) II and IV

Quotable Quote

You cannot teach a man anything; you can only help him discover it in himself.

Galileo

13.

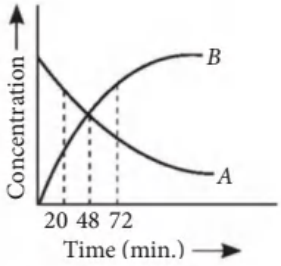

For a first order reaction, $nA \longrightarrow B$ whose concentration vs time curve is as shown in the figure. If half life for the reaction is 24 minutes. Find out the value of n.

(a) 1 (b) 2 (c) 3 (d) 4

14. Select the correct statement.

(a) Langmuir adsorption isotherm is expected to be applicable at low gas pressure and moderately high temperature.

(b) The rate of an enzyme catalysed reaction depends upon enzyme concentration.

(c) A negative catalyst raises the activation energy barrier of a reaction and thus reduces its rate.

(d) Gases having lower critical temperature are adsorbed to a greater extent than those with higher critical temperature.

15. $FeCr_2O_4 + Na_2CO_3 + O_2 \xrightarrow{\text{Fusion}} (X) \xrightarrow[H_2O]{H^+} (Y) \xrightarrow[H_2O_2]{H^+} (Z)$

Which of the following statement is true for the compounds (X), (Y) and (Z)?

(a) In all three compounds, the chromium is in +6 oxidation state.

(b) (Z) is a deep blue-violet coloured compound which decomposes rapidly in aqueous solution into Cr^{3+} and dioxygen.

(c) Saturated solution of (Y) gives bright orange compound, chromic anhydride, with concentrated H_2SO_4.

(d) All of these.

SOLUTIONS

1. **(b) :** $Ag \longrightarrow Ag^+ + e^-$

$E_1 = E_{oxid} + E_{calomel}$

$$= E' - \frac{0.0591}{1}\log\sqrt{K_{sp_1}} + E_{calomel}$$

$$E_2 = E' - \frac{0.0591}{1}\log\sqrt{K_{sp_2}} + E_{calomel}$$

$$E_2 - E_1 = 0.177 = 0.0591\log\sqrt{\frac{K_{sp_1}}{K_{sp_2}}} \Rightarrow \frac{K_{sp_1}}{K_{sp_2}} = 10^6$$

2. **(b) :**

	HA	$\rightleftharpoons H^+$	$+ A^-$
$t = 0$	0	0	0
t_{eq}	$C - C\alpha$	$C\alpha$	$C\alpha$

$[H^+] = C\alpha$, $[H^+] = 10^{-pH}$

$\therefore \quad C\alpha = 10^{-2}$

$0.1\,\alpha = 10^{-2} \Rightarrow \alpha = 0.1$

$$\alpha = \frac{i-1}{n-1}; 0.1 = \frac{i-1}{2-1}$$

$i = 1.1$

$\therefore \quad \pi = iCRT = 1.1 \times 0.1 \times RT = 0.11\,RT$

3. **(c) :** $(CH_3)_2CO \xrightarrow{NH_2OH} (CH_3)_2C{=}N{-}OH \xrightarrow{LiAlH_4} (CH_3)_2CHNH_2$

$(CH_3)_2CHOH \xrightarrow{PCl_5} (CH_3)_2CHCl \xrightarrow{NH_3} (CH_3)_2CHNH_2$

4. **(b) :** (A) $[Cr(NH_3)_4Cl_2]Cl \rightarrow Cr^{+3}$ is d^3. It is paramagnetic and it shows *cis-trans* isomerism.

(B) $[Ti(H_2O)_5Cl](NO_3)_2 \rightarrow Ti^{+3}$ is d^1. It is paramagnetic and it show ionisation isomerism.

(C) $[Pt(en)(NH_3)Cl]NO_3 \rightarrow Pt^{+2}$ is d^8. But this complex is square planar and all electrons are paired. So it is diamagnetic. It exhibit ionisation isomerism.

(D) $[Co(NH_3)_4(NO_3)_2]NO_3 \rightarrow Co^{+3}$ is d^6. Since ligands are strong, so electron are paired. It is diamagnetic. It exhibit *cis-trans* isomerism.

5. **(d) :** I. $CH_3{-}\overset{O}{\overset{\|}{C}}{-}OEt \xrightarrow[\text{(ii) } H^+]{\text{(i) } CH_3MgBr\text{(excess)}} CH_3{-}\overset{OH}{\overset{|}{\underset{CH_3}{\underset{|}{C}}}}{-}CH_3$ (3° alcohol)

II. $H{-}\overset{O}{\overset{\|}{C}}{-}OEt \xrightarrow[\text{(ii) } H^+]{\text{(i) PhMgBr (excess)}} H{-}\overset{OH}{\overset{|}{\underset{Ph}{\underset{|}{C}}}}{-}Ph$ (2° alcohol)

III. $H{-}\overset{O}{\overset{\|}{C}}{-}OEt \xrightarrow[\text{(ii) } H^+]{\text{(i) } CH_3MgBr\text{ (excess)}} H{-}\overset{OH}{\overset{|}{\underset{CH_3}{\underset{|}{C}}}}{-}CH_3$ (2° alcohol)

IV. $ClCH_2COOEt \xrightarrow[\text{(ii) } H^+]{\text{(i) } CH_3MgBr\text{ (excess)}} Cl{-}CH_2{-}\overset{OH}{\overset{|}{\underset{CH_3}{\underset{|}{C}}}}{-}CH_3$ (3° alcohol)

6. **(c)**

7.

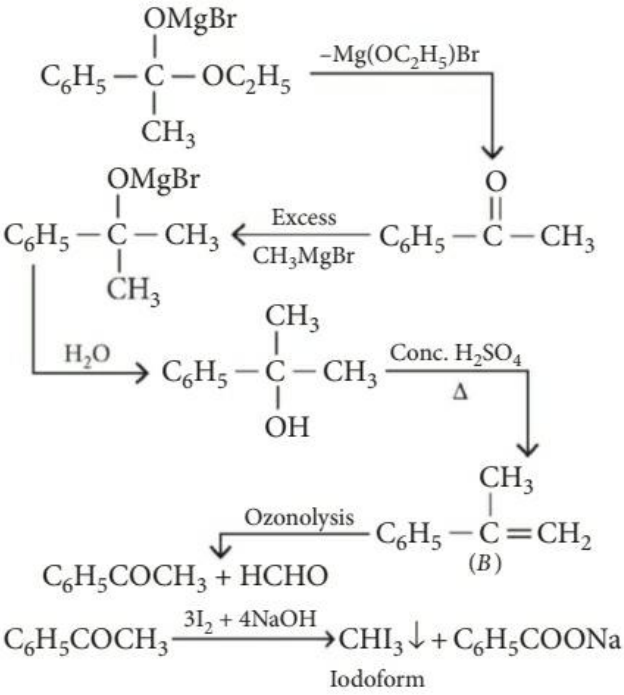

(a) : $C_6H_5COOC_2H_5 \xrightarrow{CH_3MgBr}$ (*A*)

$C_6H_5COCH_3 \xrightarrow{3I_2 + 4NaOH} CHI_3\downarrow + C_6H_5COONa$

Iodoform

8. **(d) :** $IO^- \xrightarrow[\text{Hot and conc.}]{OH^-} \underset{P}{I^-} + \underset{Q}{IO_3^-}$

Q is more stable anion its conjugate acid is HIO_3.

$\underset{X}{2HIO_3} \xrightleftharpoons{240°C} \underset{Y}{I_2O_5} + H_2O$

$I_2O_5 + 5CO \longrightarrow I_2 + 5CO_2$

(Useful in fire extinguishing)

9. **(a) :** Volume of one atom of Ar $= \frac{4}{3}\pi r^3$

Also, number of atoms in 1.65 g or one mL

$$= \frac{1.65}{40} \times 6.023 \times 10^{23}$$

$\therefore$ Total volume of all atoms of Ar in solid state

$$= \frac{4}{3}\pi r^3 \times \frac{1.65}{40} \times 6.023 \times 10^{23}$$

$$= \frac{4}{3} \times \frac{22}{7} \times (1.54 \times 10^{-8})^3 \times \frac{1.65}{40} \times 6.023 \times 10^{23}$$

$= 0.380\ cm^3$

Volume of solid argon = 1 cm^3

$\therefore$ % empty space $= \frac{[1 - 0.380]}{1} \times 100 = 62\%$

10. **(d) :** Glucose being an aldose responds to Tollens' test while fructose, although a ketose, undergoes rearrangement in presence of basic medium (provided by Tollens' reagent) to form glucose, which then responds to Tollens' test.

11. **(d) :** $4AgNO_3 + 2H_2O + H_3PO_2 \longrightarrow 4Ag + \underset{(X)}{4HNO_3} + \underset{(Y)}{H_3PO_4}$

12. **(a) :** In the first case the reaction gives side chain substitution product which is easier in *A*. In the second case the reaction will proceed by benzyne mechanism for which *ortho* position w.r.t. Cl must have H-atoms.

13. **(c) :** $\underset{a}{nA} \longrightarrow B$

$a - x \qquad x/n \qquad t_{1/2} = 24$ min

at $t = 48 \qquad a - x = \frac{x}{n}$

$a = \frac{(1+n)x}{n}; \frac{na}{1+n} = x$

$\frac{\ln 2}{24} = \frac{1}{48} \ln \frac{a}{a - \frac{na}{(1+n)}} \Rightarrow 4 = \frac{a(1+n)}{a} \Rightarrow n = 3$

14. **(c)**

15. **(d) :** $4FeCr_2O_4 + 8Na_2CO_3 + 7O_2 \xrightarrow{\text{Fusion}} \overset{+VI}{Na_2CrO_4}$ (*X*)

$\xrightarrow[H_2O]{H^+} \underset{(Y)}{\overset{+VI}{Na_2Cr_2O_7}} \xrightarrow{H^+/H_2O_2} \underset{(Z)}{\overset{+VI}{CrO(O_2)_2}} \xrightarrow{H_2O} O_2 + H_2O + Cr^{3+}$

(Deep blue violet)

$Na_2Cr_2O_7 + H_2SO_4 \xrightarrow{H_2O} 2CrO_3$

Chromic anhydride (bright orange)

COMIC CAPSULE

DON'T DRINK WATER WHILE STUDYING. BECAUSE CHEMISTRY SAYS THAT

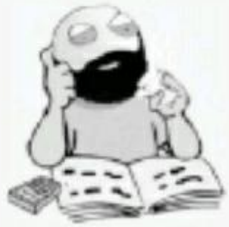

CONCENTRATION DECREASES ON ADDING WATER

GEAR UP FOR JEE MAIN

EXAM ON 18th-23rd July 2020

with Numerical Value Type Questions

1. Converting *n*-hexane into benzene in the presence of chromium oxide on alumina support is an example of a/an
   (a) hydrogenation reaction
   (b) isomerisation reaction
   (c) dehydrogenation reaction
   (d) substitution reaction.

2. Oxidation of benzene with air at 725 K in presence of V_2O_5 as catalyst gives
   (a) maleic acid (b) malic acid
   (c) malonic acid (d) maleic anhydride.

3. Identify *X* in the following reaction sequence :
   $$X \xrightarrow[H_2SO_4]{K_2Cr_2O_7} C_3H_6O \xrightarrow[I_2+NaOH]{warm} CHI_3$$
   (a) $CH_3CH_2CH_2OH$ (b) $CH_3CHOHCH_3$
   (c) $CH_3OCH_2CH_3$ (d) CH_3CH_2CHO

4. In a reaction which is carried out at 400 K, 0.0001% of the total number of collisions are effective. The energy of activation of the reaction is
   (a) zero (b) 7.37 kcal/mol
   (c) 9.212 kcal/mol (d) 11.05 kcal/mol

5. Phenol gives *sym*-tribromophenol when treated with bromine in aqueous solution but only *o*- and *p*-bromophenols in CCl_4 solution because
   (a) in aqueous solution the bromine is ionised
   (b) in aqueous solution, phenol exists in equilibrium with phenoxide ion which has more activating effect
   (c) in CCl_4, the electrophilicity of Br_2 increases
   (d) in CCl_4, the other positions of benzene rings are blocked by the solvent.

6.

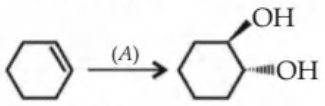

For the following conversion,

   reagent (*A*) is
   (a) OsO_4 (b) O_3
   (c) I_2 and silver acetate under wet condition
   (d) peracid following by acid hydrolysis.

7. Identify *A*, *B* and *C* in the following reaction sequence :
   $$NH_4Cl + (A) \longrightarrow \text{Microcosmic salt} \xrightarrow{Heat} (B) \xrightarrow[MnO]{Heat} (C)$$
   Violet bead
   (a) Na_3PO_4, $NaPO_3$, $Mn_3(PO_4)_2$
   (b) Na_2HPO_4, Na_3PO_4, $Mn_3(PO_4)_2$
   (c) Na_2HPO_4, $NaPO_3$, $Mn(PO_3)_2$
   (d) Na_2HPO_4, $NaPO_3$, $NaMnPO_4$

8. Which of the following is an incorrect statement?
   (a) Non-ionic detergents are neutral.
   (b) The hydrophilic portion of a non-ionic detergent functions by a hydrogen bonding mechanism.
   (c) Cationic detergents have a positively charged water soluble portion.
   (d) LABS detergent are not biodegradable.

9. For the complex, $[Co(NH_3)_5CO_3]ClO_4$ the coordination number, oxidation number, number of *d*-electrons and number of unpaired electrons on the metal are, respectively
   (a) 6, 3, 6, 0 (b) 7, 2, 7, 1
   (c) 7, 1, 6, 4 (d) 6, 3, 6, 4

10. The structure of the tetrathionate ion is
    (a) 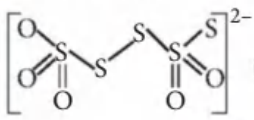
    (b) 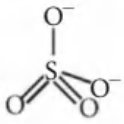
    (c) 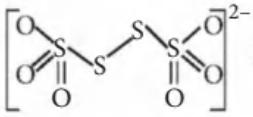
    (d) 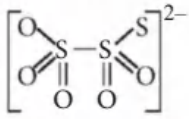

11. The dipole moment of HBr is 0.78×10^{-18} esu cm and interatomic spacing is 1.41 Å. The % ionic character of HBr is
    (a) 7·5 (b) 11·5 (c) 15 (d) 27

12. The disperse phase in colloidal iron(III) hydroxide and colloidal gold is positively and negatively charged respectively. Which of the following is not correct?

(a) Magnesium chloride solution coagulates the gold sol more readily than iron(III) hydroxide sol.

(b) Sodium sulphate solution causes coagulation in both sols.

(c) Mixing of the sols has no effect.

(d) Coagulation in both sols can be brought about by electrophoresis.

13. In a cubic crystal of CsCl (density = 3.97 g/cm^3) the eight corners are occupied by Cl^- ions with Cs^+ ions at the centre. The distance between the neighbouring Cs^+ and Cl^- ions is

(a) 4.21 Å (b) 3.00 Å (c) 3.57 Å (d) 4.57 Å

14. The type of hybrid orbitals used by chlorine atom in ClO_3^- is

(a) sp^3 (b) sp^2

(c) sp (d) none of these.

15. If $\Delta G = \Delta H - T\Delta S$ and $\Delta G = \Delta H + T\left[\frac{d(\Delta G)}{dT}\right]_P$ then variation of EMF of a cell, with temperature T, is given by

(a) $\frac{\Delta S}{nF}$ (b) $-\frac{\Delta S}{nF}$ (c) $\frac{\Delta H}{nF}$ (d) $\frac{\Delta G}{nF}$

16. When K_2CrO_4 is added to $CuSO_4$ solution, there is formation of $CuCrO_4$ and $CuCr_2O_7$. Formation of $CuCr_2O_7$ is due to

(a) basic nature of $CuSO_4$ solution which converts CrO_4^{2-} to $Cr_2O_7^{2-}$

(b) acidic nature of $CuSO_4$ solution which converts CrO_4^{2-} to $Cr_2O_7^{2-}$

(c) $CuSO_4$ has a typical property of converting CrO_4^{2-} to $Cr_2O_7^{2-}$

(d) none of the above is correct.

17. Time taken for an electron to complete one revolution in the Bohr orbit of hydrogen atom is

(a) $\frac{4\pi^2 mr^2}{nh}$ (b) $\frac{nh}{4\pi^2 mr}$

(c) $\frac{2\pi mr}{n^2h^2}$ (d) $\frac{h}{2\pi mr}$

18. The acid used for the determination of molecular weight of amines is

(a) H_2PtCl_6 (b) picric acid

(c) $HAuCl_4$ (d) H_2SO_4

19. A complex of a certain metal ion has a magnetic moment of 4.90 B.M. Another complex of the same metal in the same oxidation state has a zero magnetic moment. The central metal ion could be

(a) Cr^{3+} (b) Mn^{2+} (c) Fe^{3+} (d) Fe^{2+}

20. Which of the following reactions is a condensation reaction?

(a) $HCHO \longrightarrow$ Paraformaldehyde

(b) $CH_3CHO \longrightarrow$ Paraldehyde

(c) $CH_3COCH_3 \longrightarrow$ Mesityl oxide

(d) $CH_2{=}CH_2 \longrightarrow$ Polyethylene

NUMERICAL VALUE TYPE

21. The reaction, $2AB_{(g)} + 2C_{(g)} \rightarrow A_{2(g)} + 2BC_{(g)}$, proceeds according to the mechanism :

(I) $2AB \rightleftharpoons A_2B_2$ (fast)

(II) $A_2B_2 + C \longrightarrow A_2B + BC$ (slow)

(III) $A_2B + C \longrightarrow A_2 + BC$ (fast)

The K_c for the step I is 10^2 M^{-1} and rate constant for the step II is 3.0×10^{-3} mol^{-1} L min^{-1}.

The initial rate taking $[AB] = 0.2$ M and $[C] = 0.5$ M will be $x \times 10^{-3}$ M min^{-1}. The value of x is _____.

22.

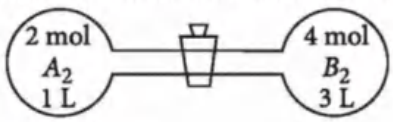

When A_2 and B_2 are allowed to react, the equilibrium constant of the reaction at 27 °C is found ($K_c = 4$).

$A_{2(g)} + B_{2(g)} \rightleftharpoons 2AB_{(g)}$

The equilibrium concentration of AB will be _____.

23. The longest wavelength doublet absorption transition is observed at 589 and 589.6 nm. Energy difference between two excited states is $x \times 10^{-25}$ kJ. The value of x is_____.

24. The pH at which $Mg(OH)_2$ begins to precipitate from a solution containing 0.1 M Mg^{2+} ions is ____. [K_{sp} for $Mg(OH)_2 = 1.0 \times 10^{-11}$]

25. A 2 L vessel is filled with air at 50 °C and a pressure of 3 atm. The temperature is now raised to 200 °C. A valve is now opened so that the pressure inside drops to one atm. The fraction of the total number of moles, inside escaped on opening the valve will be_____.

(Assume no change in the volume of the container).

SOLUTIONS

1. (c) : Conversion of *n*-hexane into benzene involves removal of six H-atoms. Therefore, this process is either called dehydrogenation or aromatization.

2. (d) :

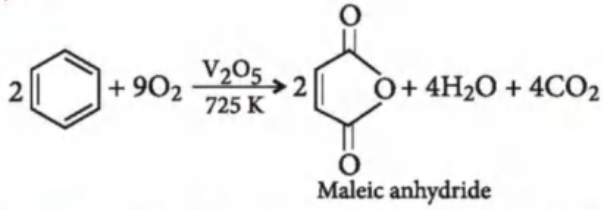

3. (b) : Since C_3H_6O on treatment with I_2 + NaOH gives CHI_3, therefore, C_3H_6O must be a dimethyl ketone, *i.e.*, CH_3COCH_3. If this is so then, *X* must be $CH_3CHOHCH_3$.

4. (d) : $f = e^{-E_a/RT}$

$$\ln\frac{1}{f} = \frac{E_a}{RT} \Rightarrow \ln\frac{1}{0.0001\times\frac{1}{100}} = \frac{E_a}{2\times 400}$$

$E_a = 11.05$ kcal/mol

5.

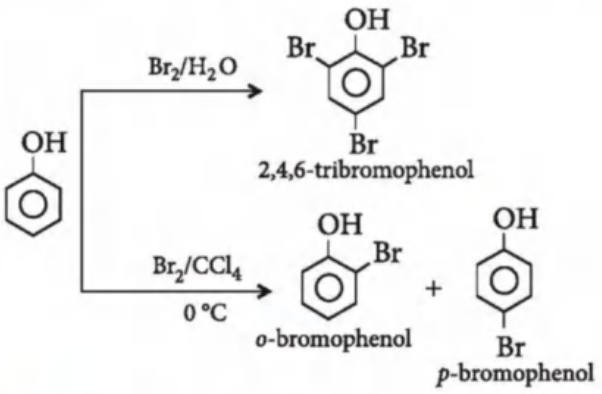

(b) : In aqueous solution, phenol ionises to form phenoxide ion. Due to the presence of negative charge, the oxygen of the phenoxide ion donates electrons to the benzene ring to a large extent. As a result, the ring gets highly activated and hence, trisubstituion occurs.

On the other hand, in non-polar solvents the ionization of phenol is greatly suppressed. Consequently, the ring is activated only slightly and hence, only monosubstitution occurs.

6.

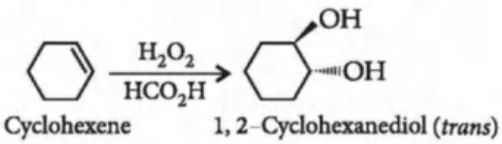

(d) : Hydroxylation of alkene using H_2O_2/HCO_2H (peracid) is *anti*-addition.

7. (d) : $NH_4Cl + Na_2HPO_4 \rightarrow NaNH_4HPO_4 \cdot 4H_2O$

(*A*) Microcosmic salt

$\downarrow$ Heat

$NaMnPO_4 \xleftarrow[MnO]{Heat} NaPO_3$

Violet bead (*C*) (*B*)

8. (d) : All LABS detergents are not biodegradable and some of them cause pollution and are hazaradous to human civilization.

9. (a) : Coordination number of Co in $[Co(NH_3)_5CO_3]ClO_4 = 6$

Oxidation number of Co in $[Co(NH_3)_5CO_3]^+$

$\Rightarrow\ x - 2 = +1 \Rightarrow x = +3$

Co^{3+} $(Z = 27) : 3d^6$

$\therefore$ Number of *d*-electrons = 6

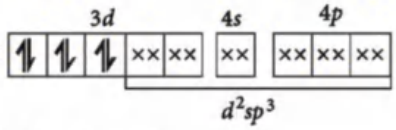

$[Co(NH_3)_5CO_3]^+$:

There are no unpaired electrons.

10.

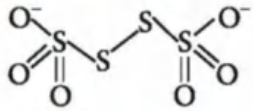

(c) : Tetrathionate ion $(S_4O_6^{2-})$:

11. (b) : Dipole moment of HBr (when 100% ionic)

$= 4{\cdot}8 \times 10^{-10} \times 1{\cdot}41 \times 10^{-8}$ cm

$= 6{\cdot}768 \times 10^{-18}$ esu cm

Actual dipole moment $= 0{\cdot}78 \times 10^{-18}$ esu cm

$\therefore$ % ionic character

$$= \frac{0\cdot 78\times 10^{-18}}{6\cdot 768\times 10^{-18}}\times 100 = 11\cdot 52 \approx 11.5$$

12. (c) : When positive and negative sols are mixed, they coagulate each other.

13. (c) : In a unit cell, there is one Cs^+ (from body centre) and $\left(\frac{1}{8}\times 8 = 1\right)$ one Cl^-, *i.e.*, one CsCl molecule.

$$\because\quad \rho = \frac{Z\times M}{a^3\times N_A}$$

$$\therefore\quad 3.97 = \frac{1\times 168.36}{a^3\times 6.023\times 10^{23}}$$

$\Rightarrow\ a = 4.13 \times 10^{-8}$ cm $= 4.13$ Å

For a cube of side length 4.13 Å,

Diagonal $= \sqrt{3}a = \sqrt{3}\times 4.13 = 7.15$ Å

As it is a *bcc* with Cs^+ at centre (radius r^+) and Cl^- at corners (radius r^-), so

BEST TOOLS FOR SUCCESS IN

JEE Main

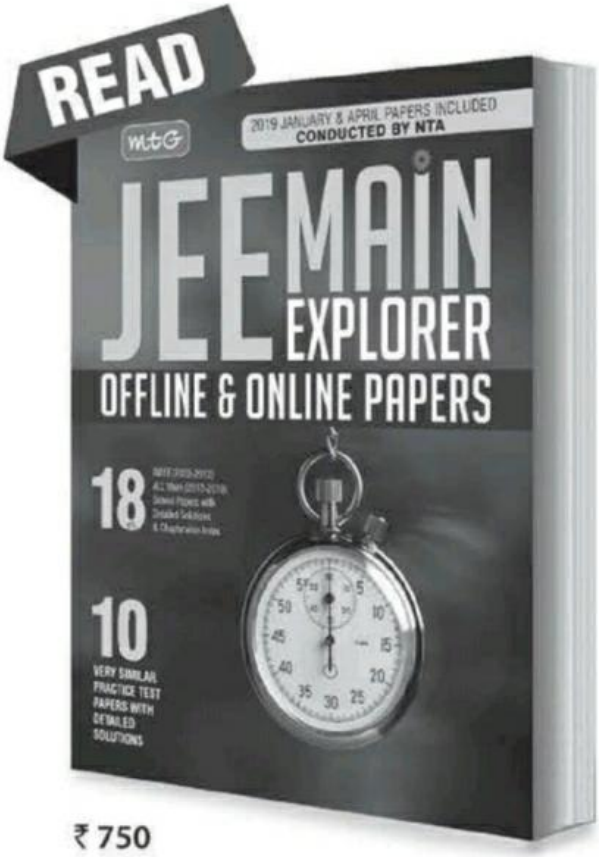

₹ 750

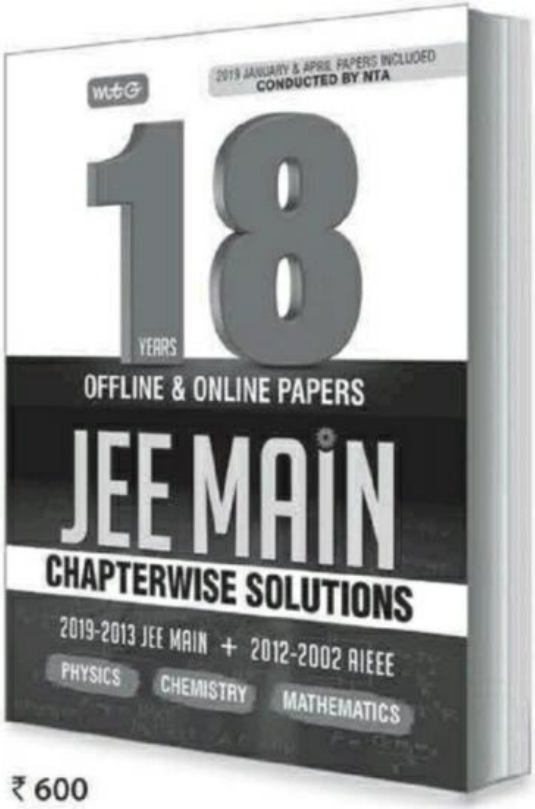

₹ 600

10 Very Similar Practice Test Papers with Detailed Solutions

18 Years JEE MAIN 2019-2015(Offline & Online)-2013 & AIEEE (2012-2002)

Visit www.mtg.in for latest offers and to buy online!

mtG Learning Media

Available at all leading book shops throughout India.
For more information or for help in placing your order:
Call 0124-6601200 or email: info@mtg.in

$2r^+ + 2r^- = 7.15$ Å or $r^+ + r^- = 3.57$ Å

i.e., Distance between neighbouring Cs^+ and Cl^- = 3.57 Å

14. (a) : Hybridisation $(H) = GA + (VE - V - C)/2$

GA = Group atoms attached to central atom

VE = Valence electrons of central atom

V = Valency of central atom

C = Charge over the molecule

$\therefore \quad H = 3 + (7 - 6 - (-1))/2 = 4$

As molecule is having hybridisation number 4. So, it has sp^3 hybridisation.

15. (a) : On comparison,

$$\Delta S = -\left[\frac{d(\Delta G)}{dT}\right]; \Delta S = -\frac{d(-nFE)}{dT} = nF\left(\frac{dE}{dT}\right)$$

$$\therefore \quad \left(\frac{dE}{dT}\right) = \frac{\Delta S}{nF}$$

16. (b)

17. (a) : By Bohr's postulate,

$$mvr = n\frac{h}{2\pi} \text{ or, } v = \frac{nh}{2\pi mr}$$

No. of revolutions per second

$$= \frac{\text{velocity}}{\text{circumference of the orbit}}$$

$$= \frac{v}{2\pi r} = \frac{nh}{2\pi mr} \times \frac{1}{2\pi r} = \frac{nh}{4\pi^2 mr^2}$$

$\therefore$ Time taken for one revolution $= \dfrac{4\pi^2 mr^2}{nh}$

18. (a) : The acid used is H_2PtCl_6. It is a solution of platinic chloride, $PtCl_4$ in conc. HCl.

$$\underset{\text{Alkyl amine}}{2R - NH_2} + \underset{\text{Platinichloride}}{H_2[PtCl_6]} \longrightarrow [R - \overset{+}{N}H_3]_2 + [PtCl_6]^{2-}$$

Chloroplatinates on ignition leave a residue of metallic platinum. This reaction is employed in determining molecular weight of amines.

19. (d) : Magnetic moment = 4.90 B.M. ; 4 unpaired electrons

Magnetic moment = 0 ; 0 unpaired electron

To have either four or zero unpaired electrons, the configuration must be d^6. Hence, the central metal ion should be Fe^{2+}.

20.

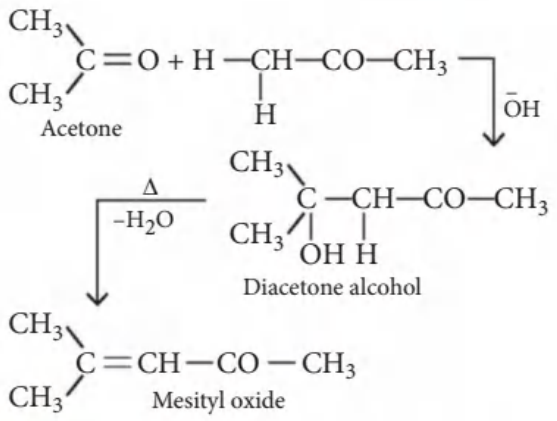

(c) : The formation of mesityl oxide from acetone is a condensation reaction. On treatment with conc. NaOH in the presence of dry HCl gas, acetone forms mesityl oxide through the intermediate formation of diacetone alcohol.

21. (6) : Rate of reaction = Rate of step II (the slowest step)

$\Rightarrow$ Rate of reaction $\propto [A_2B_2][C] = k[A_2B_2][C]$ ...(i)

where, k is the rate constant

The equilibrium constant, K_c for the step I is

$$K_c = \frac{[A_2B_2]}{[AB]^2} \Rightarrow [A_2B_2] = K_c[AB]^2$$

Putting this in equation (i), we get

Rate of reaction $= k \cdot K_c[AB]^2[C]$

$= k'[AB]^2[C]$

$\propto [AB]^2[C]$ ...(ii)

where $k' = k \cdot K_c$ = rate constant of reaction.

Equation (ii) is the rate law of reaction,

initial rate $= 3.0 \times 10^{-3} \times 10^2 \times (0.2)^2(0.5)$

$= 0.3 \times 0.04 \times 0.5 = 0.006$ M min^{-1}

$= 6 \times 10^{-3}$ M min^{-1}

22. (0.66) : $A_{2(g)} + B_{(g)} \rightleftharpoons 2AB_{(g)}$

t_0	$\frac{2}{4}$	$\frac{4}{4}$	0
t_{eq}	$\frac{2-x}{4}$	$\frac{4-x}{4}$	$\frac{2x}{4}$

$$K_c = \frac{[AB]^2}{[A_2][B_2]}$$

$$4 = \frac{[2x/4]^2}{\left(\frac{2-x}{4}\right)\left(\frac{4-x}{4}\right)} \Rightarrow 4 = \frac{4x^2}{x^2 - 6x + 8}$$

Monthly Test Drive CLASS XII ANSWER KEY

1. (b)	**2.** (c)	**3.** (d)	**4.** (d)	**5.** (d)
6. (c)	**7.** (d)	**8.** (c)	**9.** (c)	**10.** (a)
11. (d)	**12.** (c)	**13.** (a)	**14.** (b)	**15.** (c)
16. (c)	**17.** (d)	**18.** (b)	**19.** (c)	**20.** (c,d)
21. (b,c)	**22.** (a,c,d)	**23.** (a,b,c,d)	**24.** (4)	**25.** (2)
26. (7)	**27.** (c)	**28.** (c)	**29.** (c)	**30.** (b)

$x^2 - 6x + 8 = x^2, \therefore \quad x = \frac{4}{3}$

$[AB] = \frac{2x}{4} = \frac{2}{4} \times \frac{4}{3} = 0.66$ M

23. (3.31): Step I : Wavelength (λ) = 589 nm
$= 589 \times 10^{-9}$ m

Frequency (υ) = $\frac{c}{\lambda} = \frac{3 \times 10^8}{589 \times 10^{-9}}$

$= 5.093 \times 10^{14}$ cycles per sec

Step II : Wavelength (λ) = 589.6 nm = 589.6×10^{-9} m

$\therefore \quad \upsilon = \frac{c}{\lambda} = \frac{3 \times 10^8}{589.6 \times 10^{-9}}$

$= 5.088 \times 10^{14}$ cycles per sec

Energy difference between two excited states,

$\Delta E = 6.626 \times 10^{-34} (5.093 - 5.088) 10^{14}$

$= 6.626 \times 10^{-34} \times 5 \times 10^{-3} \times 10^{14} = 3.31 \times 10^{-22}$ J

$= 3.31 \times 10^{-25}$ kJ

24. (9) : K_{sp} for $Mg(OH)_2 = 1.0 \times 10^{-11}$

$[Mg^{2+}] [OH^-]^2 = (0.1) \times [OH^-]^2 = 1.0 \times 10^{-11}$

$[OH^-]^2 = \frac{1 \times 10^{-11}}{0.1} = 10^{-10}$

$[OH^-] = 10^{-5}; [H^+] = \frac{10^{-14}}{10^{-5}} = 10^{-9}$; pH = 9

25. (0.77): Given that , $V = 2$ L,

$T_1 = 50 + 273 = 323$ K, $P_1 = 3$ atm

On heating $V = 2$L

$T_2 = 200 + 273 = 473$

$P_2 = ?$

Using P-T law, $\frac{P_1}{T_1} = \frac{P_2}{T_2}$

$P_2 = \frac{3 \times 473}{323} = 4.39$ atm

and $n = \frac{PV}{RT} = \frac{3 \times 2}{0.0821 \times 323} = 0.226$

Now valve is opened till the pressure is maintained at 1 atm.

Thus, at constant V and T, $P \propto n$

$\therefore \quad P_2 \propto n \quad \therefore \quad 1 \propto n_{left}$

$\therefore \quad \frac{P_2}{1} = \frac{n}{n_{left}} \quad \therefore \quad n_{left} = \frac{0.226}{4.39} = 0.052$

$\therefore$ Moles escaped out = 0.226 – 0.052 = 0.174

$\therefore$ Fraction of moles escaped out $= \frac{0.174}{0.226} = 0.77$

AVAILABLE BOUND VOLUMES

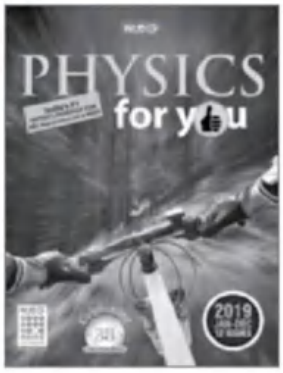

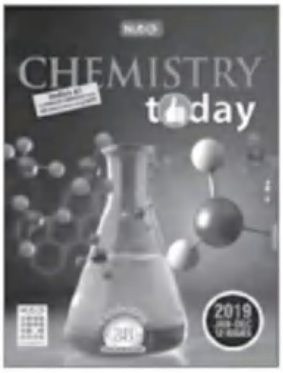

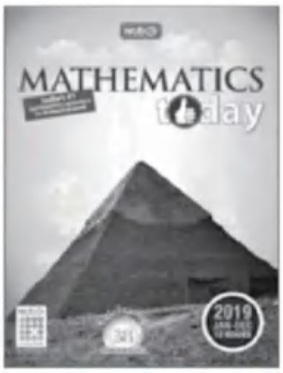

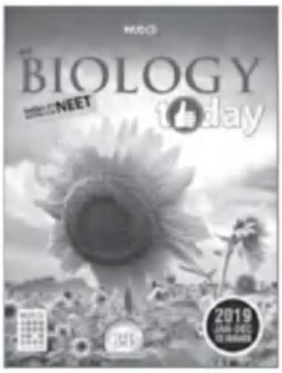

buy online at www.mtg.in

Physics For You 2019 (January - December)	₹ 380 12 issues
Chemistry Today 2019 (January - December)	₹ 380 12 issues
Mathematics Today 2019 (January - December)	₹ 380 12 issues
Biology Today 2019 (January - December)	₹ 380 12 issues
Physics For You 2018 (January - December)	₹ 380 12 issues
Chemistry Today 2018 (January - December)	₹ 380 12 issues
Mathematics Today 2018 (January - December)	₹ 380 12 issues
Biology Today 2018 (January - December)	₹ 380 12 issues
Physics For You 2017 (January - December)	₹ 325 12 issues
Chemistry Today 2017 (January - December)	₹ 325 12 issues
Mathematics Today 2017 (January - December)	₹ 325 12 issues
Biology Today 2017 (January - December)	₹ 325 12 issues
Physics For You 2016 (January - June)	₹ 175 6 issues
Mathematics Today 2016 (January - December)	₹ 325 12 issues
Biology Today 2016 (January - June)	₹ 175 6 issues
Chemistry Today 2016 (January - June)	₹ 175 6 issues

of your favourite magazines

How to order : Send money by demand draft/money order. Demand Draft should be drawn in favour of **MTG Learning Media (P) Ltd.** Mention the volume you require along with you name and address. OR buy online from www.mtg.in

Add ₹ 90 as postal charges

Older issues can be accessed on **digital.mtg.in** in digital form.

Mail your order to :

Circulation Manager,
MTG Learning Media (P) Ltd.
Plot No. 99, Sector 44
Institutional Area, Gurugram, (HR)
Tel.: (0124) 6601200
E-mail : info@mtg.in
Web : www.mtg.in

JEE 2020 ADVANCED

PRACTICE PAPER

Exam on 23rd August

PAPER - I

SECTION 1 (Maximum Marks : 12)

- *This section contains FOUR (04) questions.*
- *Each question has FOUR options. ONLY ONE of these four options is the correct answer.*
- *For each question, choose the option corresponding to the correct answer.*
- *Answer to each question will be evaluated according to the following marking scheme :*

Full Marks : +3 *If ONLY the correct option is chosen.*

Zero Marks : 0 *If none of the options is chosen (i.e. the question is unanswered).*

Negative Marks : –1 *In all other cases.*

1. A certain dye absorbs light of $\lambda = 4530$ Å and then fluorescence light of 5080 Å. Assuming that under given conditions 47% of the absorbed energy is re-emitted out as fluorescence, calculate the ratio of quanta emitted out to the no. of quanta absorbed.

(a) 0.901 (b) 0.527 (c) 0.725 (d) 1.09

2. KI in acetone, undergoes S_N2 reaction with each *P*, *Q*, *R* and *S*. The rates of the reaction vary as

$H_3C–Cl$ (*P*)

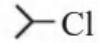
(*Q*)

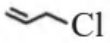
(*R*)

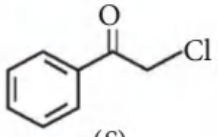
(*S*)

(a) $P > Q > R > S$ (b) $S > P > R > Q$

(c) $P > R > Q > S$ (d) $R > P > S > Q$

3. Calculate the amount of polythene formed from 20 kg of calcium carbide from the reactions given below :

$$CaC_2 + 2H_2O \longrightarrow Ca(OH)_2 + C_2H_2$$

$$HC{\equiv}CH + H_2 \xrightarrow{Pd\text{–}BaSO_4} CH_2{=}CH_2$$

$$nCH_2{=}CH_2 \longrightarrow \underset{\text{Polythene}}{\left(CH_2{-}CH_2\right)_n}$$

(a) 28 g (b) 6 g (c) 9 kg (d) 64 kg

4. $FeCr_2O_4$ (chromite) is converted to Cr by following steps :

$$\text{Chromite} \xrightarrow{I} Na_2CrO_4 \xrightarrow{II} Cr_2O_3 \xrightarrow{III} Cr$$

I, II and III are

	I	II	III
(a)	Na_2CO_3/air, Δ	C	C
(b)	NaOH/air, Δ	C, Δ	Al, Δ
(c)	NaOH/air, Δ	C, Δ	Pb, Δ
(d)	conc. H_2SO_4, Δ	NH_4Cl	C, Δ

SECTION 2 (Maximum Marks : 32)

- *This section contains EIGHT (08) questions.*
- *Each question has FOUR options. ONE OR MORE THAN ONE of these four option(s) is(are) correct answer(s).*
- *For each question, choose the option(s) corresponding to (all) the correct answer(s).*
- *Answer to each question will be evaluated according to the following marking scheme :*

Full Marks : +4 *If only (all) the correct option(s) is (are) chosen.*

Partial Marks : +3 *If all the four options are correct but ONLY three options are chosen.*

Partial Marks : +2 *If three or more options are correct but ONLY two options are chosen and both of which are correct.*

Partial Marks : +1 *If two or more options are correct but ONLY one option is chosen and it is a correct option.*

Zero Marks : 0 *If none of the options is chosen (i.e. the question is unanswered).*

Negative Marks : –1 *In all other cases.*

- ***For example, in a question, if (a), (b) and (d) are the ONLY three options corresponding to correct answers, then choosing ONLY (a), (b) and (d) will get +4 marks;***
  choosing ONLY (a) and (b) will get +2 marks;
  choosing ONLY (a) and (d) will get +2 marks;
  choosing ONLY (b) and (d) will get +2 marks;
  choosing ONLY (a) will get +1 mark;
  choosing ONLY (b) will get +1 mark;
  choosing ONLY (d) will get +1 mark;
  choosing no option (i.e. the question is unanswered) will get 0 marks ; and
  choosing any other combination of options will get –1 mark.

5.

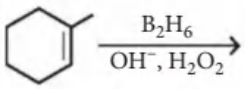

Choose the inappropriate statement(s) regarding the following reaction :

(a) Syn addition of –H (from BH_3) and –OH (from solution) occurs.
(b) Syn addition of –H (from BH_3) and –OH (from H_2O_2) occurs.
(c) The product is optically active.
(d) Addition follows anti-Markownikoff's orientation.

6. In a 1st order reaction, amount of the substance left after n half-lives and average life of a 1st order reaction respectively are

(a) $\frac{[A_0]}{2^n}, \frac{1}{k}$ (b) $\frac{[A_0]}{n^2}, \frac{1}{k}$
(c) $\frac{[A_0]}{2^n}, 1.44 \times t_{1/2}$ (d) $\frac{[A_0]}{n^2}, 1.44 \times t_{1/2}$

7. Which of the following statements are correct?
(a) Each atom has at least one orbital, symmetrical about the nucleus.
(b) Each orbit has at least one orbital, symmetrical about the nucleus.
(c) Number of electrons in Ne having their angular momentum equal to zero are four.
(d) Number of waves made by an electron in an orbit is equal to number of orbit.

8. $KMnO_4$ + gas 'B'
H_2O_2 + gas 'B' → Aq. suspension of white solid
Br_2–water + gas 'B'
$\xrightarrow[\text{'}P\text{'}]{\text{Reagent}} H_2SO_4$

Which of the following reagents can be used as 'P'?

(a) O_3 (b) Excess Cl_2 water
(c) Conc. HNO_3 (d) HCl

9. $Na_2C_2O_4 + H_2SO_4 \longrightarrow (A) + Na_2SO_4$
$\downarrow \Delta$
$H_2O + (X) + (Y)$
$(X) \rightarrow$ Burns with yellow flame
$(Y) \rightarrow$ Turns lime water milky

Which of the following reactions will give both gases (X) and (Y)?

(a) $H_2C_2O_4 \xrightarrow{\Delta}$ (b) $FeC_2O_4 \xrightarrow{\Delta}$
(c) $HCOONa \xrightarrow{\Delta}$ (d) $HCOOAg \xrightarrow{\Delta}$

10. Identify the binary mixture(s) that can be separated into individual compounds, by differential extraction, as shown in the given scheme :

Binary mixture containing Compound 1 and Compound 2
$\xrightarrow{NaOH_{(aq)}}$ Compound 1 + Compound 2
$\xrightarrow{NaHCO_{3(aq)}}$ Compound 1 + Compound 2

(a) C_6H_5OH and C_6H_5COOH
(b) C_6H_5COOH and $C_6H_5CH_2OH$
(c) $C_6H_5CH_2OH$ and C_6H_5OH
(d) $C_6H_5CH_2OH$ and $C_6H_5CH_2COOH$

11. Which of the following represents the correct order?
(a) Stability : $\overset{+}{C}H_3 < CH_3-\overset{+}{C}H_2 < CH_3-\overset{+}{C}H-CH_3 < (CH_3)_3\overset{+}{C}$
(b) Stability : $\dot{C}H_3 < CH_3-\dot{C}H_2 < CH_3-\dot{C}H-CH_3 < (CH_3)_3\dot{C}$
(c) Hyperconjugation : $CH_3- < CH_3-CH_2- < (CH_3)_2CH- < (CH_3)_3C-$
(d) Basic nature : $\bar{C}H_3 > \bar{N}H_2 > \bar{O}H > \bar{F}$

12. If T is the time required by electron in taking one round in an orbit, n represents the number of waves in an orbit, r represents the radius of orbit, then which have the value of 1/2 for 2nd orbit of H and 4th orbit of He^+?

(a) $\frac{r_{2(H)}}{r_{4(He^+)}}$ (b) $\frac{T_{2(H)}}{T_{4(He^+)}}$
(c) $\frac{n_{2(H)}}{n_{4(He^+)}}$ (d) $\frac{E_{2(H)}}{E_{4(He^+)}}$

SECTION 3 (Maximum Marks : 18)

- *This section contains SIX (06) questions. The answer to each question is a NUMERICAL VALUE.*
- *For each question, enter the correct numerical value of the answer using the mouse and the on-screen virtual numeric keypad in the place designated to enter the answer. If the numerical value has more than two decimal places, truncate/round-off the value to TWO decimal places.*
- *Answer to each question will be evaluated according to the following marking scheme :*

  Full Marks : +3 *If ONLY the correct numerical value is entered.*

  Zero Marks : 0 *In all other cases.*

13. How many terminal alkynes isomers are possible for the formula C_6H_{10}?

14. How many of the isomeric ketones having the molecular formula $C_6H_{12}O$ undergo iodoform test?

15.

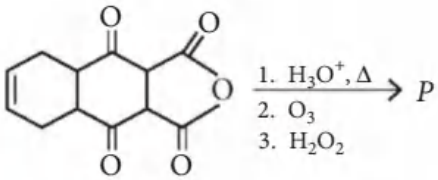

The total number of carboxylic acid groups in the product *P* is

16. A tetrapeptide has — COOH group on alanine. This produces glycine (Gly), valine (Val), phenyl alanine (Phe) and alanine (Ala), on complete hydrolysis. For this tetrapeptide, the number of possible sequences (primary structures) with $-NH_2$ group attached to a chiral center is

17. If edge fraction unoccupied in ideal anti-fluorite structure is *x*. Calculate the value of *Z* $\left(\text{where, } Z = \frac{x}{0.097}\right)$.

18. *m*-Phenylenediamine when treated with $NaNO_2$ and HCl at 0-5 °C undergoes self-coupling reaction to produce a trimer, known as Bismarck brown. The total number of nitrogen atoms in the final product is

PAPER - II

SECTION 1 (Maximum Marks : 32)

- *This section contains EIGHT (08) questions.*
- *Each question has FOUR options. ONE OR MORE THAN ONE of these four option(s) is(are) correct answer(s).*
- *For each question, choose the option(s) corresponding to (all) correct answer(s).*
- *Answer to each question will be evaluated according to the following marking scheme :*
- *Full Marks :* +4 *If only (all) the correct option(s) is (are) chosen.*
- *Partial Marks :* +3 *If all the four options are correct but ONLY three options are chosen.*
- *Partial Marks :* +2 *If three or more options are correct but ONLY two options are chosen and both of which are correct.*
- *Partial Marks :* +1 *If two or more options are correct but ONLY one option is chosen and it is a correct option.*
- *Zero Marks :* 0 *If none of the options is chosen (i.e. the question is unanswered).*
- *Negative Marks :* –1 *In all other cases.*
- *For example, in a question, if (a), (b) and (d) are the ONLY three options corresponding to correct answers, then choosing ONLY (a), (b) and (d) will get +4 marks;*
- *choosing ONLY (a) and (b) will get +2 marks;*
- *choosing ONLY (a) and (d) will get +2 marks;*
- *choosing ONLY (b) and (d) will get +2 marks;*
- *choosing ONLY (a) will get +1 mark;*
- *choosing ONLY (b) will get +1 mark;*
- *choosing ONLY (d) will get +1 mark;*
- *choosing no option (i.e. the question is unanswered) will get 0 marks ; and*
- *choosing any other combination of options will get –1 mark.*

1. A mixture of two inorganic salts gives following chemical reactivity :

(i) Mixture on reaction with dilute H_2SO_4 produces a colourless and unpleasant gas which turns acidified potassium dichromate paper green.

(ii) Mixture on reaction with concentrated H_2SO_4 gives reddish brown gas which does not produce orange red spots on starch paper.

(iii) The mixture gives white precipitate with barium chloride solution which is soluble in dilute HCl.

(iv) The sodium carbonate extract of mixture responds to brown ring test.

The mixture contains

(a) SO_3^{2-} and NO_3^- anions

(b) S^{2-} and NO_3^- anions

(c) SO_3^{2-} and NO_2^- anions

(d) SO_3^{2-} and Br^- anions.

2. From the following data, mark the option(s) where ΔH is correctly written for the given reaction.

Given: $H^+_{(aq)} + OH^-_{(aq)} \longrightarrow H_2O_{(l)}$; $\Delta H = -57.3$ kJ/mol

$\Delta H_{solution}$ of $HA_{(g)}$ = –70.7 kJ/mol

$\Delta H_{solution}$ of $BOH_{(g)}$ = 20 kJ/mol

$\Delta H_{ionisation}$ of HA = 15 kJ/mol and BOH is a strong base.

Reaction	$\Delta_r H$(kJ/mol)
(a) $HA_{(aq)} + BOH_{(aq)} \longrightarrow BA_{(aq)} + H_2O$	–42.3
(b) $HA_{(g)} + BOH_{(g)} \longrightarrow BA_{(aq)} + H_2O$	–93
(c) $HA_{(g)} \longrightarrow H^+_{(aq)} + A^-_{(aq)}$	–55.7
(d) $BOH_{(g)} \longrightarrow B^+_{(aq)} + OH^-_{(aq)}$	–20

3. The hemiacetal form of glucose is indicated by
(a) reaction with $(CH_3CO)_2O$
(b) oxidation with Tollens' reagent
(c) reduction with HI/P
(d) glycoside formation.

4. $MeCOOEt \xrightarrow[\text{(ii) } HNO_2 \text{ (iii) } OH^-]{\text{(i) } NH_2NH_2} (B) \xrightarrow{MeOH} (C)$

Which of the following statements are correct about the given reactions sequence?
(a) The compounds (B) and (C), respectively, are $Me-N=C=O$ and MeNHCOOMe.
(b) The compounds (B) and (C), respectively, are $Et-N=C=O$ and $MeNH_2$.
(c) The reaction proceeds via the formation of acyl nitrene ($MeCO\ddot{N}$:) as the intermediate species.
(d) The reaction proceeds via the formation of acyl nitrene ($EtCO\ddot{N}$:) as the intermediate species.

5. Which of the following substrates will give rearranged product in hydration reaction?
(a) $CH_3-\underset{\underset{CH_3}{|}}{CH}-CH=CH_2$
(b) $CH_3-\ddot{\underset{\cdot\cdot}{S}}-CH_2-CH=CH_2$
(c) $CH_3-CH=CH_2$
(d) 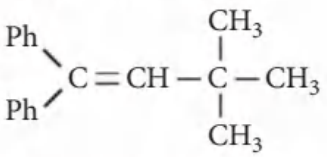

6. Identify compound(s) in which gauche conformer is more stable than staggered.
(a) 1, 2-Difluoroethane (b) Chloropropane
(c) Ethylene glycol (d) Succinic acid

7. Which among the following statements is/are correct?
(a) XeF_4 and SbF_5 combine to form salt.
(b) He and Ne do not form clathrates.
(c) He has lowest b.pt. in its group.
(d) He diffuses through rubber and polyvinyl chloride.

8. Which statements are correct about lactose?
(a) (C_1 – β) (OH) of glucose is linked with (C_4—OH) of galactose.
(b) (C_1 – β) (OH) of galactose is linked with (C_4—OH) of β-glucose.
(c) It is hydrolysed both by amylase and lactase.
(d) It exhibits mutarotation.

Section 2 (Maximum Marks : 18)

- ***This section contains SIX (06) questions. The answer to each question is a NUMERICAL VALUE.***
- ***For each question, enter the correct numerical value of the answer using the mouse and the on-screen virtual numeric keypad in the place designated to enter the answer. If the numerical value has more than two decimal places, truncate/round-off the value to TWO decimal places.***
- ***Answer to each question will be evaluated according to the following marking scheme :***
- ***Full Marks :*** *+3 If ONLY the correct numerical value is entered.*
- ***Zero Marks :*** *0 In all other cases.*

9. A 20 mL urea solution of 2% (w/v) is mixed with 80 mL of glucose solution of 4% (w/v) at 300 K. The osmotic pressure of the solution in atm will be _____.

10. A compound of mol. wt. 180 is acetylated to give a compound of mol. wt. 390. The number of amino groups in the initial compound is ____.

11. A decapeptide (mol. wt. 796) on complete hydrolysis gives glycine, alanine and phenylalanine. Glycine contributes 47.0% to the total weight of the hydrolysed products. The number of glycine units present in the decapeptide is

12. When (S)-2-chloropentane reacts with NaOH in 75 per cent ethanol and 25 per cent acetone follows rate law :

13. 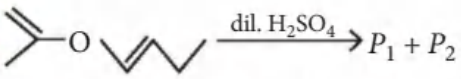

P_1 and P_2 products are identified by
(a) Tollens' reagent (b) Iodoform test
(c) $Br_2 + H_2O$ test (d) 1% of alkaline $KMnO_4$.

14. Mark the incorrect statement(s).

(a) Potassium dichromate oxidises a secondary alcohol into a ketone.

(b) Potassium permanganate is a weaker oxidising agent than potassium dichromate.

(c) Potassium dichromate oxidises a secondary alcohol into aldehyde.

(d) Alkaline $KMnO_4$ solution oxidises tertiary alcohol to a mixture of a ketone and an acid.

SECTION 3 (Maximum Marks : 12)

- ***This section contains FOUR (04) questions.***
- ***Each question has TWO (02) matching lists: LIST-I and LIST-II.***
- ***FOUR options are given representing matching of elements from LIST-I and LIST-II. ONLY ONE of these four options corresponds to a correct matching.***
- ***For each question, choose the option corresponding to the correct matching.***

For each question, marks will be awarded according to the following marking scheme:

Full Marks : *+3 If ONLY the option corresponding to the correct matching is chosen.*

Zero Marks : *0 If none of the options is chosen (i.e., the question is unanswered).*

Negative Marks : *–1 In all other cases.*

15. Match List-I with List-II.

List-I	List-II
A. $N_{2(g)} + 3H_{2(g)} \rightleftharpoons 2NH_{3(g)}$; ΔH =–ve	p. K increases with increase in temperature
B. $N_{2(g)} + O_{2(g)} \rightleftharpoons 2NO_{(g)}$; ΔH =+ve	q. K decreases with increase in temperature
C. $A_{(g)} + B_{(g)} \rightleftharpoons 2C_{(g)} + D_{(g)}$; ΔH = +ve	r. Pressure has no effect
D. $PCl_{5(g)} \rightleftharpoons PCl_{3(g)} + Cl_{2(g)}$; ΔH =+ve	s. Moles of product increase due to addition of inert gas at constant pressure

The correct option is

(a) A → p, s ; B → q ; C → r ; D → q, s

(b) A → q ; B → p, r ; C → q, s ; D → p, s

(c) A → p ; B → q, r ; C → q, s ; D → s

(d) A → q, r ; B → p ; C → q, s ; D → p, r

16. Match compounds in List-I with characteristics in List-II.

List-I	List-II
A. K_2MnO_4	p. Transition element in +6 state
B. $KMnO_4$	q. Oxidising agent in acidic medium
C. $K_2Cr_2O_7$	r. Manufactured from pyrolusite ore
D. K_2CrO_4	s. Manufactured from chromite ore

The correct option is

(a) A → q, r ; B → s ; C → p, q ; D → r, s

(b) A → r, s ; B → p, q ; C → r, s ; D → q

(c) A → p, r ; B → p, s ; C → q, s ; D → r, s

(d) A → p, r ; B → q, r ; C → p, q, s ; D → p, s

17. Match the compound in List-I with their common name in List-II.

List-I	List-II
A. $HOCH_2(CHOH)_4CH_2OH$	p. Oil of mirbane
B. $(H_2N)_2C=NH$	q. Carbolic acid
C. C_6H_5OH	r. Sorbitol
D. $C_6H_5NO_2$	s. Guanidine

The correct option is

(a) A → q ; B → r ; C → p ; D → s

(b) A → s ; B → p ; C → r ; D → q

(c) A → r ; B → s ; C → q ; D → p

(d) A → p ; B → q ; C → r ; D → s

18. Match the reaction in List-I with their name/process in List-II.

List-I	List-II
A. $CH_3-O^- + CH_3-CH_2X \longrightarrow CH_3OC_2H_5$	p. Oxidation
B. 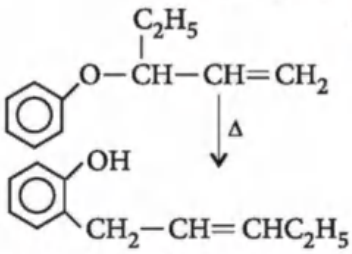	q. Williamson's synthesis
C. $2CH_3CH_2OH + H_2SO_4 \xrightarrow{\Delta} CH_3CH_2OCH_2CH_3$	r. Dehydration
D. $(CH_3)_2O + O_2 \longrightarrow (CH_2OOH)OCH_3$	s. Claisen rearrangement

The correct option is

(a) A → s ; B → p ; C → r ; D → q

(b) A → q ; B → s ; C → r ; D → p

(c) A → r ; B → p ; C → q ; D → s

(d) A → p ; B → r ; C → s ; D → q

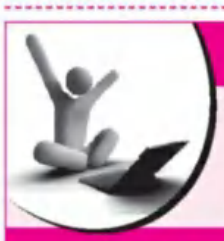

BUY ONLINE

Now you can buy

MTG Books & Magazines

Log on to : www.mtg.in

PAPER - I

1. (b): E of light absorbed in one photon $= \dfrac{hc}{\lambda_{absorbed}}$

Let n_1 photons are absorbed, therefore,

Total energy absorbed $= \dfrac{n_1 hc}{\lambda_{absorbed}}$

Now, E of light re-emitted out in one photon

$= \dfrac{hc}{\lambda_{emitted}}$

Let n_2 photons are re-emitted then,

Total energy re-emitted out $= n_2 \times \dfrac{hc}{\lambda_{emitted}}$

As given, $E_{absorbed} \times \dfrac{47}{100} = E_{re\text{-}emitted}$

$$\frac{hc}{\lambda_{absorbed}} \times n_1 \times \frac{47}{100} = n_2 \times \frac{hc}{\lambda_{emitted}}$$

$$\therefore \quad \frac{n_2}{n_1} = \frac{47}{100} \times \frac{\lambda_{emitted}}{\lambda_{absorbed}} = \frac{47}{100} \times \frac{5080}{4530}$$

$$\therefore \quad \frac{n_2}{n_1} = 0.527$$

2. (b): $-I$ effect at α carbon (carbon attached to leaving group) will be exerted by 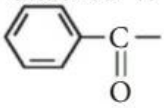 hence (S) will be most reactive.

3. (c) : Molecular mass of $CaC_2 = 40 + 24 = 64$

64 kg of CaC_2 gives = 28 kg of ethene

20 kg of CaC_2 will give $= \dfrac{28}{64} \times 20 = 8.75$ kg

$\approx$ 9 kg polythene

4. (b): $FeCr_2O_4 \xrightarrow[\Delta]{NaOH/air} Na_2CrO_4 \xrightarrow{C,\ \Delta} Cr_2O_3 \xrightarrow{Al,\ \Delta} Cr$

5.

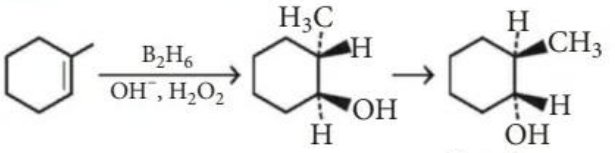

(a, c) : –OH comes from H_2O_2,

Enantiomers
(Racemic mixture)

6. (a, c) : Amount of the substance left after one half-life $= \dfrac{[A_0]}{2}$

Amount of the substance left after two half-lives

$$= \frac{1}{2}\frac{[A_0]}{2} = \frac{[A_0]}{2^2}$$

Amount of substance left after three half-lives

$$= \frac{1}{2} \times \frac{[A_0]}{2^2} = \frac{[A_0]}{2^3}$$

Amount of the substance left after n half-lives $= \dfrac{[A_0]}{2^n}$

and avg. life $(\tau) = \dfrac{1}{k} = \dfrac{t_{1/2}}{0.693} = 1.44 \times t_{1/2}$

7. (a, b, c, d,)

8. (a, b, c) : O_3, Cl_2 water and conc. HNO_3 being strong oxidants will oxidise sulphur (present in aq. suspension of white solid) into H_2SO_4.

9. (a, b) : $Na_2C_2O_4 + H_2SO_4 \longrightarrow \underset{(A)}{H_2C_2O_4} + Na_2SO_4$

$H_2C_2O_4 \xrightarrow{\Delta} H_2O + \underset{(X)}{CO} + \underset{(Y)}{CO_2}$

$FeC_2O_4 \xrightarrow{\Delta} FeO + CO + CO_2$

$2HCOONa \xrightarrow{\Delta} Na_2C_2O_4 + H_2$

$2HCOOAg \xrightarrow{\Delta} Ag + HCOOH + CO_2$

10. (b, d) :

(b) $\underset{1}{C_6H_5COOH} + \underset{2}{C_6H_5CH_2OH} \xrightarrow{aq.\ NaOH} 1\text{ (Soluble)} + 2\text{(insoluble)}$

$\downarrow$ aq. $NaHCO_3$

1 (soluble) + 2(insoluble)

(d) $\underset{1}{C_6H_5CH_2OH} + \underset{2}{C_6H_5CH_2COOH} \xrightarrow{aq.\ NaOH} 1\text{(insoluble)} + 2\text{(soluble)}$

$\downarrow$ aq. $NaHCO_3$

1(insoluble) + 2(soluble)

11. (a, b, c, d)

12. (a, b, c) : $r_n = r_1 \times n^2/Z$

$r_{2(H)} = r_{1(H)} \times 2^2 = 4r_{1(H)}$

$r_{4(He^+)} = \dfrac{r_{1(H)} \times 4^2}{Z} = \dfrac{r_{1(H)} \times 4^2}{2} \qquad \therefore \dfrac{r_{2(H)}}{r_{4He^+}} = \dfrac{1}{2}$

$T = \dfrac{2\pi r}{nh} \times 2\pi rm = \dfrac{4\pi^2 mr^2}{nh}$

$T = \dfrac{n^3}{Z^2} T_{(H)} \qquad \left(\because r \propto \dfrac{n^2}{Z}\right)$

$T_{2(H)} = \dfrac{(2)^3}{(1)^2} T_{(H)} = 8T_{(H)}$

$T_{4(He^+)} = \dfrac{(4)^3}{(2)^2} T_{(H)} = 16\, T_{(H)}$

$\dfrac{T_{2(H)}}{T_{4(He^+)}} = \dfrac{1}{2}$

No. of waves in an orbit = No. of orbit

$$\therefore \quad \frac{n_{2H}}{n_{4He^+}} = \frac{2}{4} = \frac{1}{2}$$

$$E_n = \frac{E_1}{n^2} \times Z^2 \quad \Rightarrow \quad E_{2(H)} = \frac{E_1}{4} \times 1^2$$

$$E_{4(He^+)} = \frac{E_1 \times 2^2}{4^2} \quad \therefore \quad \frac{E_{2(H)}}{E_{4(He^+)}} = 1$$

13. (4) : $CH_3CH_2CH_2CH_2C{\equiv}CH$

$(CH_3)_2CHCH_2C{\equiv}CH$, $(CH_3)_3CC{\equiv}CH$

$CH_3CH_2\underset{\underset{CH_3}{|}}{CH} - C{\equiv}CH$

14. (4) : Four isomeric ketones *i.e.*, $CH_3COCH_2CH_2CH_2CH_3$, $CH_3COCH(CH_3)CH_2CH_3$, $CH_3COCH_2CH(CH_3)_2$ and $CH_3COC(CH_3)_3$ undergo iodoform test.

15. (2) :

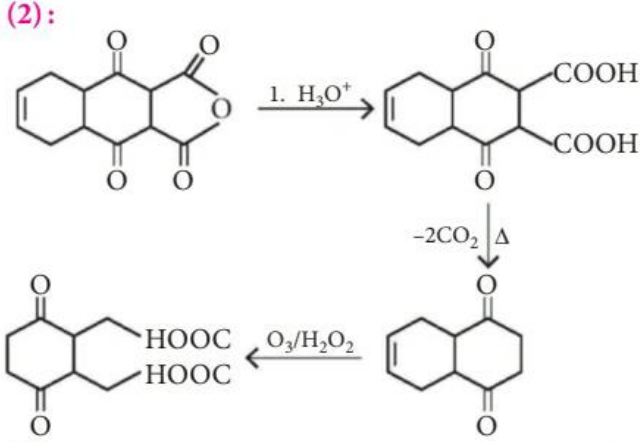

16. (4) : Following combinations are possible for tetrapeptide :

Val – Phe – Gly – Ala; Val – Gly – Phe – Ala

Phe – Gly – Val – Ala; Phe – Val – Gly – Ala

1. In all above sequence C-terminal is alanine.
2. Glycine is optically inactive amino acid, hence it should not be N-terminal so, only above combination are possible.

17. (3) : Fraction of edge unoccupied $(x) = \frac{a-2r}{a}$

$$a = 2\sqrt{2}r, \; x = \frac{2(\sqrt{2}-1)}{2\sqrt{2}} = \frac{0.414}{1.414} = 0.293$$

$$Z = \frac{x}{0.097} = \frac{0.293}{0.097} = 3$$

18. (8) :

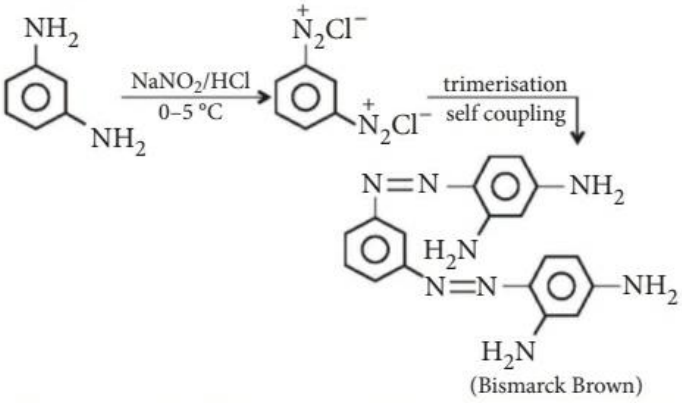

PAPER - II

1. (a,c) : (i) $Na_2SO_3 + H_2SO_4 \longrightarrow Na_2SO_4 + H_2O + SO_2\uparrow$

$K_2Cr_2O_7 + H_2SO_4 + 3SO_2 \longrightarrow K_2SO_4 + \underset{\text{(Green)}}{Cr_2(SO_4)_3} + H_2O$

(ii) $4NO_2^- + 2H_2SO_4 \longrightarrow 4NO_2\uparrow + O_2\uparrow + SO_4^{2-} + 2H_2O$

mtG How can history help to succeed in JEE!

42 Years Chapterwise Solutions are also available for each subject separately.

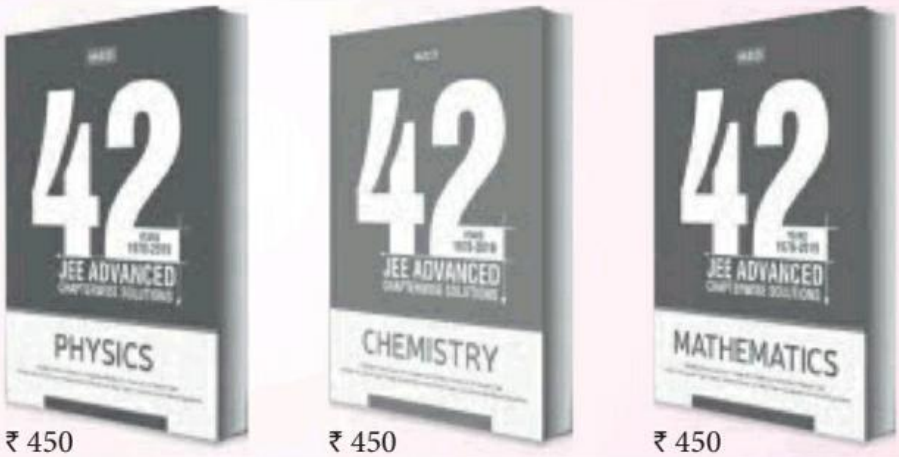

₹ 450 ₹ 450 ₹ 450

Visit www.mtg.in to buyonline!

As it does not produce orange red spots on starch paper, it cannot be Br_2. So, the anion is NO_3^-.

(iii) $SO_3^{2-} + Ba^{2+} \longrightarrow BaSO_3\downarrow$ (white)

$SO_3^{2-} + 2H^+ \longrightarrow SO_2\uparrow + H_2O$

(iv) $2NO_3^- + 4H_2SO_4 + 6Fe^{2+} \longrightarrow 6Fe^{3+} + 2NO\uparrow + 4SO_4^{2-} + 4H_2O$

$Fe^{2+} + 5H_2O + NO \longrightarrow [Fe(H_2O)_5NO]^{2+}$

2. (a, b, c) : (a) $\Delta_r H = 15 - 57.3 = -42.3$ kJ/mol

(b)

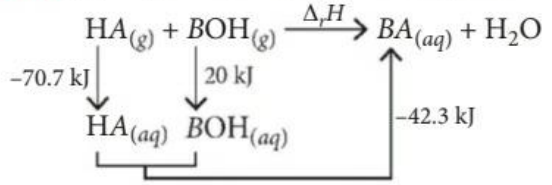

$\Delta_r H = -70.7 + 20 - 42.3 = -93$ kJ/mol

(c)

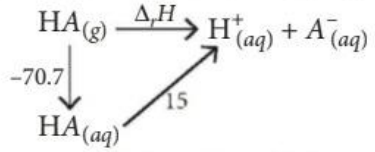

$\Delta_r H = -70.7 + 15 = -55.7$ kJ/mol

(d) $BOH_{(g)} \longrightarrow BOH_{(aq)}$; $\Delta H = 20$ kJ/mol

$BOH_{(aq)} \longrightarrow B^+_{(aq)} + OH^-_{(aq)}$; $\Delta H = -57.3$ kJ/mol

Total $\Delta_r H = 20 - 57.3 = -37.3$ kJ/mol

3. (a, d) :

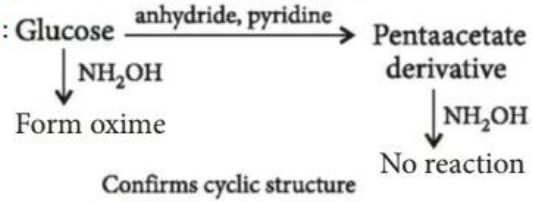

Glycoside is functionally acetal which is formed from hemiacetal.

4.

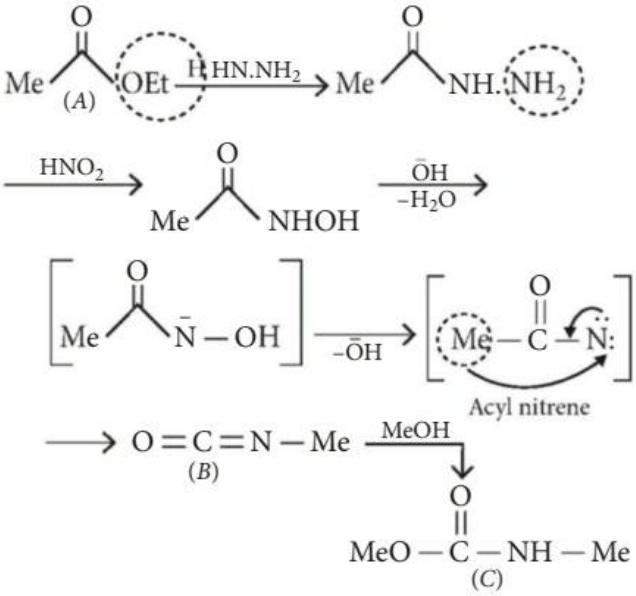

(a,c) : It is an example of Lossen rearrangement reaction.

5. (a) :

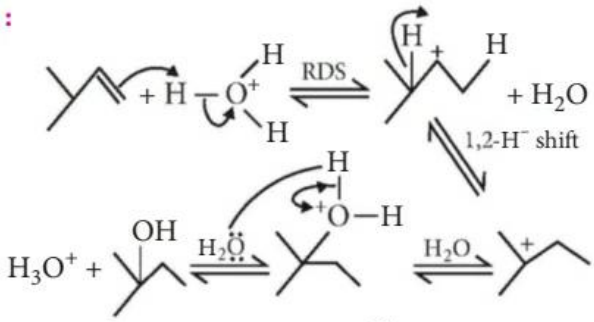

6. (a,b,c,d) :

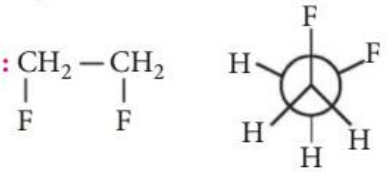

Delocalisation of bond-pair e^- of C–H bond in parallel ABMO of C–F is possible; leads to stability in gauche form

(b)

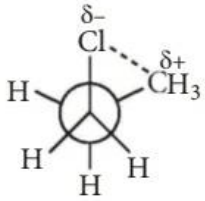

$Cl-CH_2-CH_2-CH_3$

Due to $+I$ nature of $-CH_3$, δ+ created on it while $-I$ nature of –Cl induce δ– on it. Thus, dipole-dipole interaction leads to stability of gauche conformation.

(c)

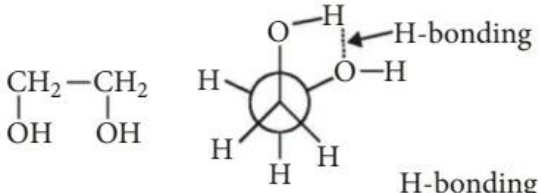

(d)

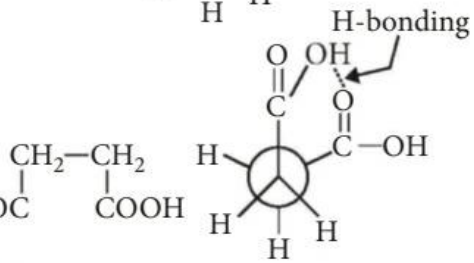

7. (a, b, c, d)

8. (b,d) : Amylase hydrolyses α-linkage. It exhibits mutarotation, since in β-*D*-glucose C-1 (OH) group is hemiacetalic.

9. (6.02) : $\because \pi = \frac{w}{MV}RT$

$$= \left[\left(\frac{w}{M}\right)_{urea} + \left(\frac{w}{M}\right)_{glucose}\right] \times \frac{RT}{V}$$

Now, w_{urea} in 20 mL $= \frac{2 \times 20}{100} = 0.4$ g

$w_{glucose}$ in 80 mL $= \frac{4 \times 80}{100} = 3.2$ g

$$\therefore\ \pi = \left[\frac{0.4}{60} + \frac{3.2}{180}\right] \times \frac{0.0821 \times 300 \times 1000}{100}$$

$$\left(\because\ V = 20 + 80 = 100\ \text{mL} = \frac{100}{1000}\ \text{L}\right)$$

$\pi = 6.02$ atm

10. (5) : Difference in mass of compounds

$= 390 - 180 = 210$

Weight of CH_3CO- group = 43

Replacement of —H by $-COCH_3$ group will cause increase of 42 in mass.

Therefore, no. of $-NH_2$ groups $= \frac{210}{42} = 5$

11. (6) : $\underbrace{\sim G-CO-NH-A-CO-NH-P \sim}_{\text{Decapeptide}}$

$$\xrightarrow{+9H_2O} (X)\ \underset{NH_2}{CH_2-COOH}\ \text{Glycine} +$$

$$(Y)\ \underset{NH_2}{\overset{CH_3}{CH}-COOH}\ \text{Alanine} +$$

$$(Z)\ Ph-CH_2-\underset{NH_2}{CH}-COOH$$

Phenylalanine

Total wt. of amino acids after addition of 9 mole of $H_2O = 796 + 9 \times 18 = 958$

Since contribution of glycine is 47%.

$\therefore$ Total mass of glycine $= 958 \times 0.47 \approx 450$

Molar mass of glycine = 75

Therefore, no. of glycine molecules = 450/75 = 6

12. (8) : $\%S_N1 = \dfrac{3 \times 10^{-6}\,[\text{substrate}]}{2.35 \times 10^{-5}\,[\text{subs.}] \times 1.5 + 3 \times 10^{-6}\,[\text{subs.}]} \times 100$

$= 7.824 \approx 8$

13. (a, b) :

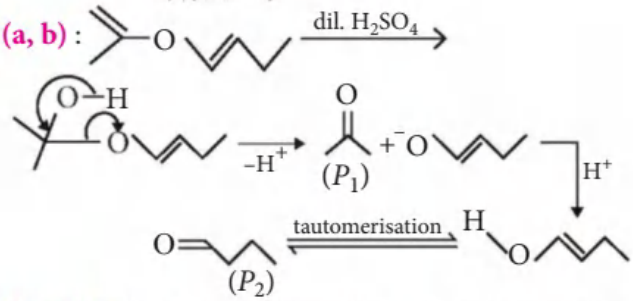

14. (b, c, d) : In acidic medium, $KMnO_4$ gives 5 oxygen while acidic $K_2Cr_2O_7$ gives 3 oxygen and secondary alcohols are oxidised to ketones.

Tertiary alcohols are resistance to oxidation in neutral or alkaline $KMnO_4$ solution but are readily oxidised in acidic solution ($KMnO_4/H_2SO_4$) to a mixture of a ketone and an acid each contains lesser number of carbon atoms than the original alcohol.

15. (b) **16. (d)**

17. (c) : (A) $HOCH_2(CHOH)_4CH_2OH$

Sorbitol

(B) $H_2N-\overset{\overset{NH}{||}}{C}-NH_2$ Guanidine

(C) 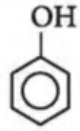

Carbolic acid

(D) 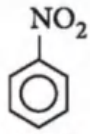

Oil of mirbane

18. (b)

mtG

Master Resource Books in Chemistry

Key Features

- Concise theory for competitive exams
- Illustrations with detailed solutions
- Twists and turns to learn important formulae
- Elaborate solutions to mysterious NCERT problems
- Practice assignments with pinch of hints
- Solved MCQs single and multiple option correct type, Assertion & Reason, Fill in the blanks, True or False, Comprehension, Integer & Matching types with Miscellaneous Questions

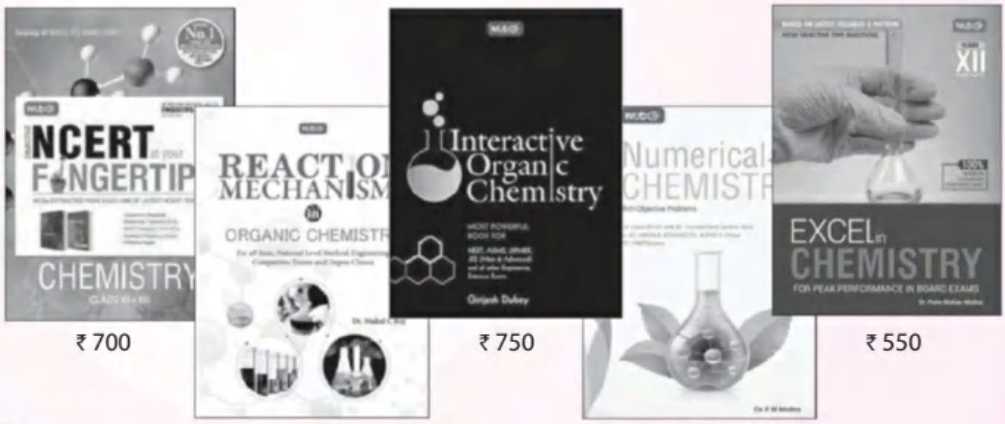

₹ 700 ₹ 350 ₹ 750 ₹ 350 ₹ 550

Visit www.mtg.in to buyonline!

CONCEPT **MAP**

ACID-BASE TITRATIONS

Titrations have wide applications in food industry, medical field as well as in automotive industry. In medical, it is used to determine proper concentration of anaesthetics and to measure glucose level in the blood. In automotive, it is used during production of biodiesel fuel.

Class XI

Titration Curves

Weak acid-Weak base

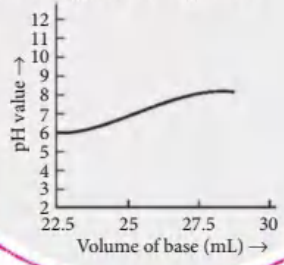

In the titration of CH_3COOH with NH_4OH the pH at the equivalence point lies between 6.5-7.5 but no sharp change in pH is observed in these titrations. Thus, no simple indicator can be used for the detection of the equivalence point.

Strong acid-Strong base

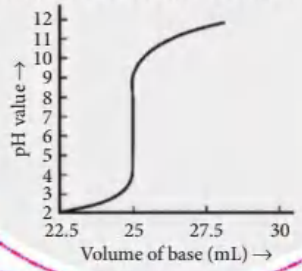

In the titration of HCl with NaOH , the equivalence point lies in the pH range of 4-10. Thus, methyl orange (pH range 3.2-4.5), methyl red (pH range 4.2-6.3) and phenolphthalein (pH range 8.3-10) will be the suitable indicators.

Weak acid-Strong base

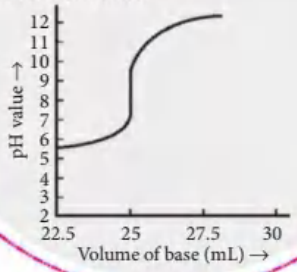

In the titration of CH_3COOH with NaOH, the equivalence point lies between the pH range 7.5-10. Hence, phenolphthalein (pH range 8.3-10) will be the suitable indicator.

Strong acid-Weak base

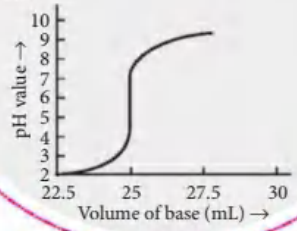

In the titration of HCl with NH_4OH, the pH at equivalence point lies between the pH range 4-6.5.Thus, methyl orange (pH range 3.1-4.4) or methyl red (pH range 4.2-6.3) will be the suitable indicators.

Important Terms

- *Titration* is the measurement of the volume of a solution of one reactant that is required to react completely with a measured amount of another reactant.
- The solution which is to be titrated is called *titrate*.
- The solution with which the titration is to be done is called the *titrant*.
- The substance usually added into the solution taken in the titration flask to detect the equivalence point is called an *indicator*. The *equivalence point* is the ideal point for the completion of titration, *i.e.*, it is the exact point in a titration when moles of one titrant becomes equal to the moles of the substance being titrated.
- The *end point* is the point at which the indicator just changes its colour. End point indicates that equivalence point has been reached.
- The point at which there is a sudden change in pH when a very small amount of the titrant is added to the titrate is called *point of inflection*.
- The curve between pH values of the solution and the volume of titrant added as the titration proceeds is called a *titration curve*.
- The determination of concentration of bases by titration with a standard acid is called *acidimetry*.
- The determination of concentration of acids by titration with a standard base is called *alkalimetry*.

Types of Indicators

- *Self indicator* : A substance is said to be self indicator if it itself acts as an indicator in titration *e.g.*, potassium permanganate ($KMnO_4$) and oxalic acid $(COOH)_2$.
- *External indicator* : In some redox titrations, the end point is detected with the help of a substance which is not added to the solution being titrated but used outside the titrating system, *e.g.*, potassium ferricyanide.
- *Internal indicator* : The substance or reagents which are added to the solution in the conical flask or beaker during the titration to find out the end point, *e.g.*, phenolphthalein, methyl orange, starch solution, etc.

EXTRACTION OF SOME METALS

Class XII

CONCEPT MAP

Technological development for extraction of metals from low grade ores is an emerging and important area due to depletion of high grade ore resources. Hydrometallurgy, in principle, can provide viable technical options for processing lean ores.

Iron (Fe)

(Pig iron)

- **Concentration :** The crushed ore is concentrated by gravity separation and froth floatation process (for sulphide ores).
- **Calcination :** Ore is heated strongly in the presence of a limited supply of air in a reverberatory furnace. Sulphide ores are roasted to their oxides.

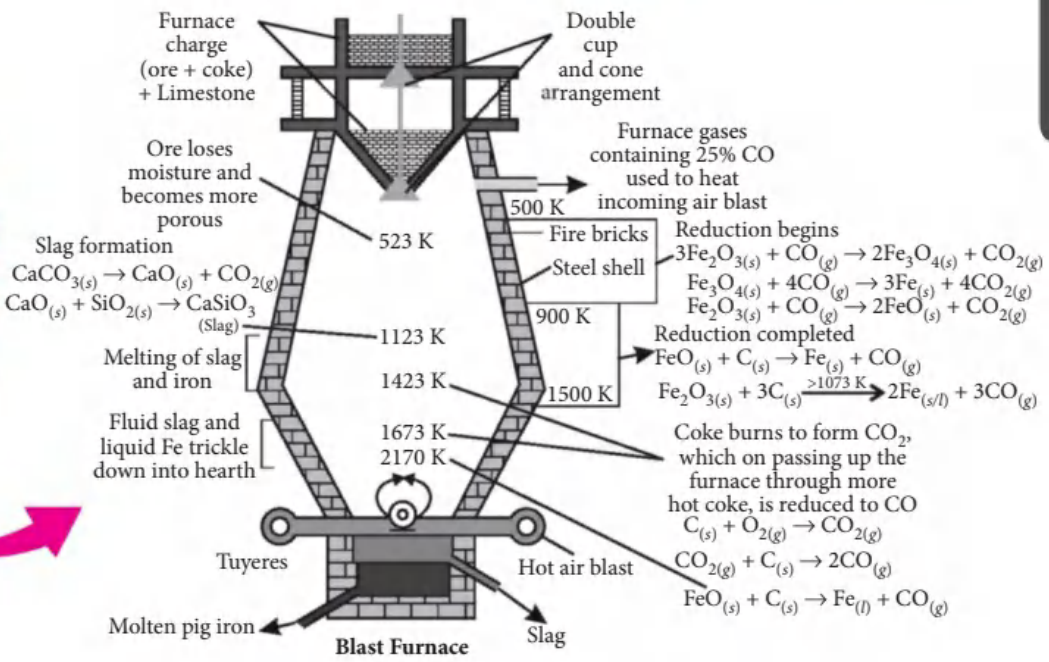

- **Smelting :** Calcined ore is smelted in a blast furnace.

Sodium (Na)

(Down's process)

- The oxides of highly electropositive metals like Na, K, Mg, Al requires very high temperature for reduction.
- These metals are extracted by the electrolysis of their oxides, hydroxides or chlorides in fused state.
- A small amount of some other salt is added to lower the fusion temperature or to increase the conductivity or both.

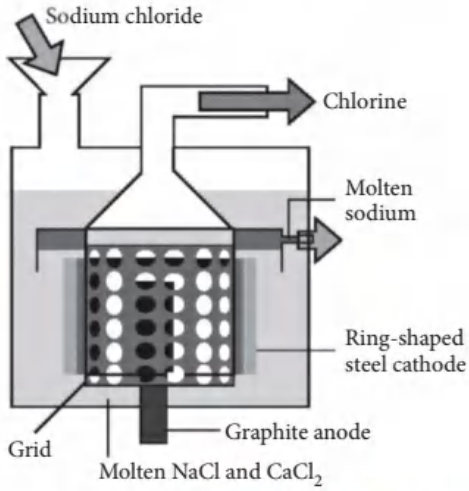

- Electrolysis of fused mixture of NaCl and $CaCl_2$:

Cathode : $Na^+ + e^- \rightarrow Na_{(l)}$

Anode : $Cl^- \rightarrow \frac{1}{2}Cl_{2(g)} + e^-$

Aluminium (Al)

(Hall – Heroult process)

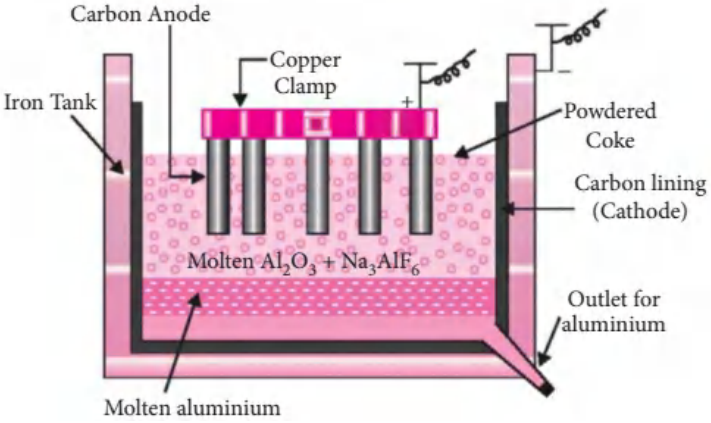

- Process of obtaining aluminium by electrolysis of a mixture of purified alumina, cryolite and fluorspar.

Purified alumina is obtained by calcination of bauxite ore ($Al_2O_3.xH_2O$).

Electrolytic reactions involved :

Cathode : $Al^{3+}_{(melt)} + 3e^- \rightarrow Al_{(l)}$

Anode : $C_{(s)} + O^{2-}_{(melt)} \rightarrow CO_{(g)} + 2e^-$

$C_{(s)} + 2O^{2-}_{(melt)} \rightarrow CO_{2(g)} + 4e^-$

PRACTICE PAPER
BITSAT

Exam date: 6th to 10th August 2020

1. Which of the following reactions show the reducing property of hydrochloric acid?
(a) $ZnCO_3 + 2HCl \rightarrow ZnCl_2 + H_2O + CO_2$
(b) $Mg + 2HCl \rightarrow MgCl_2 + H_2$
(c) $MnO_2 + 4HCl \rightarrow MnCl_2 + 2H_2O + Cl_2$
(d) $NH_4OH + HCl \rightarrow NH_4Cl + H_2O$

2. Reduction potentials of some ions are given below. Arrange them in decreasing order of oxidising power.

Ion	ClO_4^-	IO_4^-	BrO_4^-
Reduction potential ($E°$)	1.19 V	1.65 V	1.74 V

(a) $ClO_4^- > IO_4^- > BrO_4^-$ (b) $IO_4^- > BrO_4^- > ClO_4^-$
(c) $BrO_4^- > IO_4^- > ClO_4^-$ (d) $BrO_4^- > ClO_4^- > IO_4^-$

3. Which of the following will not give iodoform test?
(a) *n*-Butyl alcohol (b) *sec*-Butyl alcohol
(c) Acetophenone (d) Acetaldehyde

4. Energy of an electron in hydrogen atom is given by $E = -\frac{13.6}{n^2}$ eV. Which one of the following statements is true if n is changed from 1 to 3? Energy will
(a) decrease three times (b) increase three times
(c) increase nine times (d) decrease nine times.

5. In the coagulation of a positive sol, the flocculation powers of Cl^-, SO_4^{2-}, PO_4^{3-} and $[Fe(CN)_6]^{4-}$ are in the order
(a) $Cl^- > SO_4^{2-} > [Fe(CN)_6]^{4-} > PO_4^{3-}$
(b) $Cl^- > PO_4^{3-} > SO_4^{2-} > [Fe(CN)_6]^{4-}$
(c) $[Fe(CN)_6]^{4-} > PO_4^{3-} > SO_4^{2-} > Cl^-$
(d) $Cl^- > SO_4^{2-} > PO_4^{3-} > [Fe(CN)_6]^{4-}$

6. Which of the following complexes formed by Cu^{2+} ions is most stable?
(a) $Cu^{2+} + 4NH_3 \rightleftharpoons [Cu(NH_3)_4]^{2+}$; $\log K = 11.6$
(b) $Cu^{2+} + 4CN^- \rightleftharpoons [Cu(CN)_4]^{2-}$; $\log K = 27.3$
(c) $Cu^{2+} + 2en \rightleftharpoons [Cu(en)_2]^{2+}$; $\log K = 15.4$
(d) $Cu^{2+} + 4H_2O \rightleftharpoons [Cu(H_2O)_4]^{2+}$; $\log K = 8.9$

7. The correct decreasing order of acidic character is
(a) HClO > HBrO > HIO
(b) HIO > HBrO > HClO
(c) HBrO > HIO > HClO
(d) HClO > HIO > HBrO

8. Cellulose, the most important constituent of plant cell wall, is made up of
(a) branched chain of glucose molecules linked by α (1 → 6) glycosidic bonds at the site of branching
(b) unbranched chain of glucose molecules linked by α (1 → 4) glycosidic bonds
(c) branched chain of glucose molecules linked by β (1 → 4) glycosidic bond in straight chain and α (1 → 6) glycosidic bond at the site of branching
(d) unbranched chain of glucose molecules linked by β (1 → 4) glycosidic bonds.

9. 1.020 g of metallic oxide contains 0.540 g of the metal. If the specific heat of the metal, M is 0.216 cal $deg^{-1}g^{-1}$, the molecular formula of its oxide is
(a) MO (b) M_2O_3 (c) M_2O_4 (d) M_2O

10. The most stable conformation of chlorocyclohexane at room temperature is
(a) 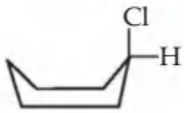

(b) 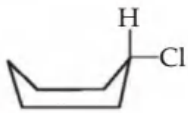

(c) 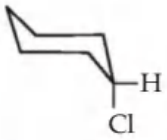

(d) 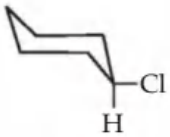

11. Identify the correct statement for change in Gibbs' energy for a system (ΔG_{system}) at constant temperature and pressure.
(a) If $\Delta G_{system} = 0$, the system has attained equilibrium.
(b) If $\Delta G_{system} = 0$, the system is still moving in a particular direction.
(c) If $\Delta G_{system} = 0$, the process is not spontaneous.
(d) If $\Delta G_{system} = 0$, the process is spontaneous.

12. The emf of the three galvanic cells given below are represented by E_1, E_2 and E_3.
I. $Zn \mid Zn^{2+}$ (1 M) $\mid\mid Cu^{2+}$ (1 M) $\mid Cu$
II. $Zn \mid Zn^{2+}$ (0.1 M) $\mid\mid Cu^{2+}$ (1 M) $\mid Cu$
III. $Zn \mid Zn^{2+}$ (1 M) $\mid\mid Cu^{2+}$ (0.1 M) $\mid Cu$
Which of the following is true?
(a) $E_1 > E_2 > E_3$ (b) $E_3 > E_2 > E_1$
(c) $E_3 > E_1 > E_2$ (d) $E_2 > E_1 > E_3$

13. 1500 mL flask contains 400 mg O_2 and 60 mg H_2 at 100°C. What is the total pressure in the flask?
(a) 0.66 atm (b) 0.867 atm
(c) 8.67 atm (d) 13.47 atm

14. Which of the following does not represent the correct order of the property indicated?
(a) $Sc^{3+} > Cr^{3+} > Fe^{3+} > Mn^{3+}$: Ionic radii
(b) $Sc < Ti < Cr < Mn$: Density
(c) $Mn^{2+} > Ni^{2+} < Co^{2+} < Fe^{2+}$: Ionic radii
(d) $FeO < CaO > MnO > CuO$: Basic nature

15. A red coloured oxide (X) on treatment with conc. HNO_3 gives a compound (Y). (Y) with HCl produces a chloride (Z) which is insoluble in cold water but soluble in hot water. (Z) can also be formed by treating (X) with conc. HCl. Compounds X, Y and Z are
(a) Pb_3O_4, PbO_2, $PbCl_2$
(b) Mn_3O_4, MnO_2, $MnCl_2$
(c) Fe_3O_4, Fe_2O_3, $FeCl_3$
(d) Fe_3O_4, FeO, $FeCl_2$

16. Which is not true about the coordination compound $[Co(en)_2Cl_2]Cl$?
(a) It exhibits geometrical isomerism.
(b) It exhibits optical isomerism.
(c) It exhibits ionisation isomerism.
(d) It is an octahedral complex.

17. Polarity in a molecule and hence, the dipole moment depends primarily on electronegativity of the constituent atoms and shape of a molecule. Which of the following has the highest dipole moment?
(a) CO_2 (b) HI (c) H_2O (d) SO_2

18. The rapid change of pH near the stoichiometric point of an acid-base titration is the basis of indicator detection. pH of the solution is related to the ratio of the concentration of conjugate acid (HIn) and base (In^-) forms of the indicator by the expression
(a) $\log\frac{[In^-]}{[HIn]} = pK_a + pH$
(b) $\log\frac{[HIn]}{[In^-]} = K_a + pH$
(c) $\log\frac{[HIn]}{[In^-]} = pH - pK_a$
(d) $\log\frac{[In^-]}{[HIn]} = pH - pK_a$

19. Correct set of four quantum numbers for the valence (outermost) electron of rubidium ($Z = 37$) is
(a) $5, 0, 0, +\frac{1}{2}$ (b) $5, 1, 0, +\frac{1}{2}$
(c) $5, 1, 1, +\frac{1}{2}$ (d) $6, 0, 0, +\frac{1}{2}$

20. If $K_{sp[AgCNS]} = 1 \times 10^{-12}$ and $K_{sp[AgBr]} = 5 \times 10^{-13}$ then the value of simultaneous solubility of AgCNS and AgBr in a solution of water will be
(a) 8.16×10^{-7}, 4.08×10^{-7}
(b) 4.08×10^{-7}, 8.16×10^{-7}
(c) 8.16, 4.08
(d) 1×10^{-12}, 5×10^{-13}

21. Which of the following reactions depicts the oxidising property of SO_2?
(a) $SO_2 + H_2O \rightarrow H_2SO_3$
(b) $2H_2S + SO_2 \rightarrow 3S + 2H_2O$
(c) $Cl_2 + SO_2 \rightarrow SO_2Cl_2$
(d) $2MnO_4^- + 5SO_2 + 2H_2O \rightarrow 5SO_4^{2-} + 2Mn^{2+} + 4H^+$

22. 500 mL of a hydrocarbon gas burnt in excess of oxygen yielded 2500 mL of CO_2 and 3.0 L of water vapour. The formula of the hydrocarbon is
(a) C_5H_{12} (b) CH_4 (c) C_2H_4 (d) C_3H_6

23. The compound in which carbon uses only sp^3-hybrid orbitals for bond formation is
(a) $(CH_3)_3C—CHO$ (b) $(CH_3)_3C—OH$
(c) NH_2CONH_2 (d) HCOOH

FULLY LOADED & COMPLETELY UPDATED

MTG's BITSAT Power Guide is not only the most exhaustive prep-tool, but also the only book available at present, updated as per the latest BITSAT syllabus for students aspiring for top rank in BITSAT 2020.

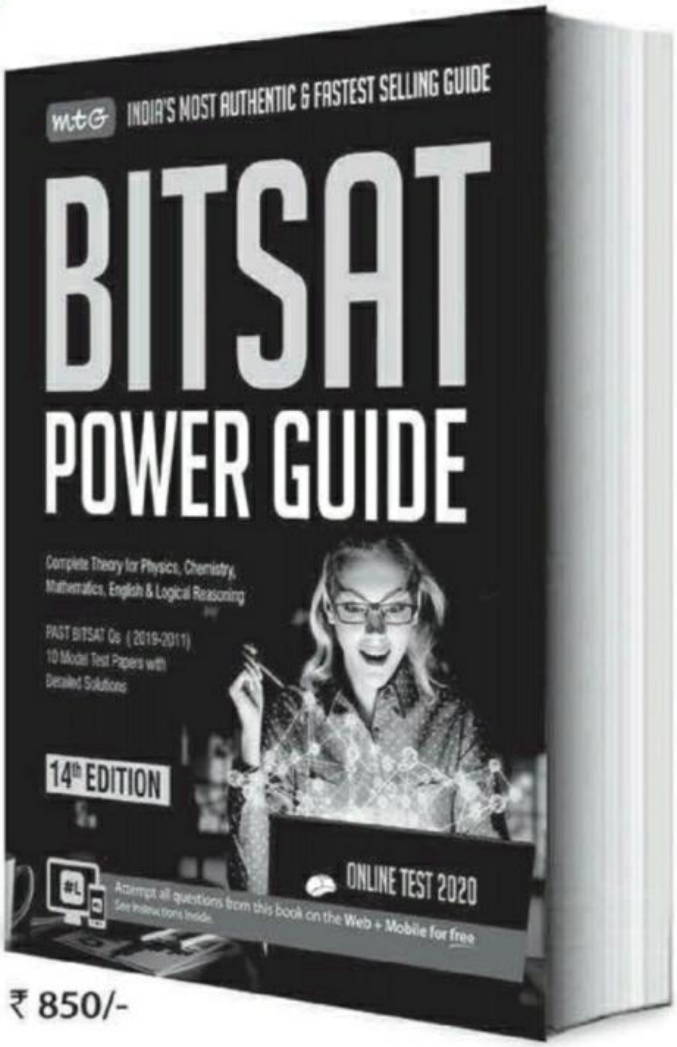

₹ 850/-

Attempt all questions from this book on the **Web + Mobile for free**

(For details see inside the book)

Get MTG's BITSAT Power Guide today for a real-world feel of BITSAT. Find out what's different about the BITSAT test, including its pattern of examination and key success factors. Be it with chapterwise MCQs or model test papers, check how good your chances are for glory in BITSAT 2020.

FEATURES

- Covers all 5 subjects - Physics, Chemistry, Mathematics, English & Logical Reasoning
- Chapterwise MCQs in each section for practice
- Past chapterwise BITSAT Qs (2019-2011)
- 10 Model Test Papers with detailed solutions
- Attempt all questions & tests from this book online, for free with #L

Visit **www.MTG.in** to buy online. Or visit a leading bookseller near you.
For more information, email *info@mtg.in* or call **1800-10-38673** (toll-free).

24. Which among the following is aromatic?

(a) 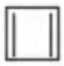 (b) 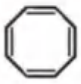

(c) 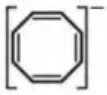 (d) 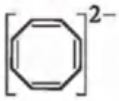

25. RCH_2CH_2OH can be converted to RCH_2CH_2COOH by the following sequence of reagents.

(a) PBr_3, KCN, H_3O^+ (b) PBr_3, KCN, H_2/Pt
(c) KCN, H_3O^+ (d) HCN, PBr_3, H_3O^+

26. Which of the following statements is not true?

(a) London smog is a mixture of smoke and fog.
(b) London smog is oxidising in nature.
(c) Photochemical smog causes irritation in eyes.
(d) Photochemical smog results in the formation of PAN.

27. An element with molar mass 2.7×10^{-2} kg mol^{-1} forms a cubic unit cell with edge length 405 pm. If its density is 2.7×10^3 kg m^{-3}, what is the nature of the cubic unit cell?

(a) Simple cubic (b) Face-centred
(c) Body-centred (d) End-centred

28. The ease of dehydrohalogenation with alcoholic KOH in case of 1-Chloroethane (I), 2-Chloropropane (II) and 2-Chloro-2-methylpropane (III) is of the order

(a) III > II > I (b) I > II > III
(c) II > I > III (d) I > III > II

29. The correct order of reactivity towards electrophilic substitution is

(a) benzene > phenol > benzoic acid > chlorobenzene
(b) phenol > benzene > chlorobenzene > benzoic acid
(c) chlorobenzene > benzoic acid > phenol > benzene
(d) benzoic acid > chlorobenzene > benzene > phenol.

30. For a reaction, $2K_{(g)} + L_{(g)} \rightarrow 2M_{(g)}$; $\Delta U° = -10.5$ kJ and $\Delta S° = -44.1$ J K^{-1}. Calculate $\Delta G°$ for the reaction and predict whether the reaction will be spontaneous or non-spontaneous?

(a) $\Delta G° = +0.16$ kJ, non-spontaneous
(b) $\Delta G° = -0.16$ kJ, spontaneous
(c) $\Delta G° = +26.12$ kJ, non-spontaneous
(d) $\Delta G° = -26.12$ kJ, spontaneous

31. The vapour pressure of benzene at a certain temperature is 640 mm of Hg. A non-volatile and non-electrolyte solid weighing 2.175 g is added to 39.08 g of benzene. The vapour pressure of the solution is 600 mm of Hg. What is the molecular weight of solid substance?

(a) 59.5 g mol^{-1} (b) 69.5 g mol^{-1}
(c) 79.6 g mol^{-1} (d) 79.9 g mol^{-1}

32. The two isomers *X* and *Y* with the formula $Cr(H_2O)_5ClBr_2$ were taken for experiment on depression in freezing point. It was found that one mole of *X* gave depression corresponding to 2 moles of particles and one mole of *Y* gave depression due to 3 moles of particles. The structural formulae of *X* and *Y* respectively are

(a) $[Cr(H_2O)_5Cl]Br_2$; $[Cr(H_2O)_4Br_2]Cl.\ H_2O$
(b) $[Cr(H_2O)_5Cl]Br_2$; $[Cr(H_2O)_3ClBr_2]\ .\ 2\ H_2O$
(c) $[Cr(H_2O)_5Br]BrCl$; $[Cr(H_2O)_4ClBr]Br.\ H_2O$
(d) $[Cr(H_2O)_4Br_2]Cl.H_2O$; $[Cr(H_2O)_5Cl]Br_2$

33.

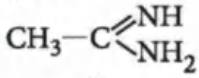

The correct order of basicities of the following compounds is

(I)

$CH_3CH_2NH_2$
(II)

$(CH_3)_2NH$

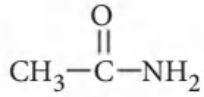

(III)

(IV)

(a) II > I > III > IV (b) I > III > II > IV
(c) III > I > II > IV (d) I > II > III > IV

34. In complex hydrides, hydride ions act as ligand and are coordinated to metal ions. These hydrides are good reducing agents. Which of the following hydrides is not a complex hydride?

(a) $LiAlH_4$ (b) $NaBH_4$
(c) $(AlH_3)_n$ (d) $LiBH_4$

35. Match the column I with column II and mark the appropriate choice.

	Column I (Property)		Column II (Metal)
(A)	Element with highest second ionisation enthalpy	(i)	Cr
(B)	Element with highest third ionisation enthalpy	(ii)	Cu
(C)	*M* in $M(CO)_6$ is	(iii)	Zn
(D)	Element with highest heat of atomisation	(iv)	Ni

(a) (A) → (ii), (B) → (iii), (C) → (i), (D) → (iv)
(b) (A) → (iv), (B) → (iii), (C) → (i), (D) → (ii)
(c) (A) → (iii), (B) → (i), (C) → (ii), (D) → (iv)
(d) (A) → (i), (B) → (ii), (C) → (iii), (D) → (iv)

36.

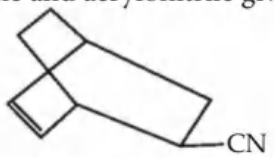

The Diels—Alder reaction between 1,3-cyclohexadiene and acrylonitrile gives the adduct,

Its IUPAC name is
(a) bicyclo [2.2.2] oct-2-en-5-nitrile
(b) bicyclo [2.2.2] oct-5-en-2-carbonitrile
(c) 3-cyano bicyclo [2.2.2] oct-5-ene
(d) 2-cyano bicyclo [2.2.2] oct-5-ene.

37. Give the decreasing order of reactivities of the following monomers towards cationic addition polymerisation.
I. $MeCH{=}CH_2$ II. $PhCH{=}CH_2$
III. $CH_2{=}CH{-}COOMe$ IV. $CH_2{=}CH{-}Cl$
(a) I > II > III > IV (b) II > I > IV > III
(c) II > I > III > IV (d) I > II > IV > III

38. For which of the following amino acids, van-Slyke estimation method is not applicable?
(a) Alanine (b) Aspartic acid
(c) Serine (d) Proline

39.

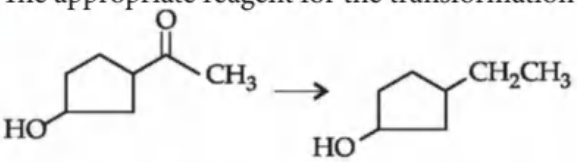

The appropriate reagent for the transformation

(a) Zn-Hg, HCl (b) NH_2NH_2, OH^-
(c) H_2/Ni (d) $NaBH_4$

40. Which of the following sets of reactants is used for the preparation of paracetamol from phenol?
(a) HNO_3, H_2/Pd, $(CH_3CO)_2O$
(b) H_2SO_4, H_2/Pd, $(CH_3CO)_2O$
(c) $C_6H_5N_2Cl$, $SnCl_2$/HCl, $(CH_3CO)_2O$
(d) Br_2/H_2O,Zn/HCl, $(CH_3CO)_2O$

SOLUTIONS

1. (c) : HCl is oxidised by strong oxidising agents like manganese dioxide, lead dioxide, potassium permanganate, potassium dichromate, etc. hence, acts as a reducing agent.

$$MnO_2 + 4HCl \rightarrow MnCl_2 + 2H_2O + Cl_2$$

2. (c) : Higher the reduction potential value of a species, greater is its tendency to undergo reduction and stronger is the oxidising power.

	BrO_4^-	> IO_4^-	> ClO_4^-
$E°$/V	1.74	1.65	1.19

3. (a) : Iodoform test is given by the compounds containing $CH_3CO{-}$ group or $CH_3CH(OH){-}$ group (which is oxidised to $CH_3CO{-}$ group). Sample is heated with I_2 and NaOH, the existence of yellow ppt. indicates the presence of $CH_3CO{-}$ group or $CH_3CH(OH){-}$ group.

e.g., $CH_3CHO + 3I_2 + 4NaOH \rightarrow$
$$\underset{\substack{\text{Iodoform}\\ \text{(yellow ppt.)}}}{CHI_3} + HCOONa + 3NaI + 3H_2O$$

$$CH_3CH_2OH \xrightarrow{[O]} CH_3CHO \xrightarrow[NaOH]{I_2} CHI_3$$

∴ *n*-Butyl alcohol ($CH_3CH_2CH_2CH_2OH$) does not give iodoform test as it does not possess the CH_3CO– or $CH_3CH(OH){-}$ group.

4. (d) : $E \propto \frac{1}{n^2}$ *i.e.*, when n = 3; E decreases nine times.

5. (c) : According to Hardy—Schulze rule, the flocculation power is directly proportional to the charge. Thus, correct order is :

$$[Fe(CN)_6]^{4-} > PO_4^{3-} > SO_4^{2-} > Cl^-$$

6. (b) : Stability of a complex depends upon the value of stability constant. Higher the value of K, more stable is the complex. Since, K is highest when log K is 27.3.
Thus, $[Cu(CN)_4]^{2-}$ is the most stable complex among the given complexes.

7. (a) : Acidity decreases as the electronegativity of the central halogen decreases from Cl to I in H*X*O (oxoacids).

8. (d)

9. (b) : Mass of oxygen in the oxide
$$= (1.020 - 0.540) = 0.480 \text{ g}$$

Equivalent mass of the metal $= \frac{0.540}{0.480} \times 8 = 9.0$

According to Dulong and Petit's law,

Approx. atomic mass $= \frac{6.4}{\text{sp. heat}} = \frac{6.4}{0.216} = 29.63$

Valency of the metal $= \frac{\text{at. mass}}{\text{eq. mass}} = \frac{29.63}{9.0} \approx 3$

Hence, the formula of the oxide is M_2O_3.

10. (d) : In this conformer Cl is at equatorial position and is least hindered.

11. (a) : When $\Delta G_{sys} = 0$, the system is in equilibrium.

12. (d): $E_{cell} = E^{\circ}_{cell} - \frac{RT}{nF}\ln\frac{[Zn^{2+}]}{[Cu^{2+}]}$

For I, $\frac{[Zn^{2+}]}{[Cu^{2+}]} = 1$, $\therefore\ E_{cell} = E^{\circ}_{cell}$

For II, $\frac{[Zn^{2+}]}{[Cu^{2+}]} = \frac{0.1}{1}$

$\therefore\quad E_{cell} = E^{\circ}_{cell} - \frac{0.0591}{n}\log 10^{-1} = E^{\circ}_{cell} + \frac{0.0591}{n}$

For III, $\frac{[Zn^{2+}]}{[Cu^{2+}]} = \frac{1}{0.1} = 10$

$\therefore\quad E_{cell} = E^{\circ}_{cell} - \frac{0.0591}{n}\log 10 = E^{\circ}_{cell} - \frac{0.0591}{n}$

$\therefore\quad E_2 > E_1 > E_3$

13. (b): Number of moles of $O_2 = \frac{w}{M} = \frac{400\times10^{-3}}{32}$
$= 0.0125$

Number of moles of $H_2 = \frac{w}{M} = \frac{60\times10^{-3}}{2} = 0.03$

From, $pV = nRT$,

Partial pressure of $O_2 = \frac{0.0125\times0.0821\times373}{1500\times10^{-3}}$
$= 0.255$ atm

Partial pressure of $H_2 = \frac{0.03\times0.0821\times373}{1500\times10^{-3}}$
$= 0.612$ atm

Total pressure = 0.255 + 0.612 = 0.867 atm

14. (a) : Ionic radius of Fe^{3+} (0.64 Å) is less than that of Mn^{3+} (0.66 Å). Other properties vary as indicated.

15. (a) : Compound X, Y and Z are Pb_3O_4, PbO_2 and $PbCl_2$.

$$\underset{(X)}{Pb_3O_4} + 4HNO_3 \rightarrow 2Pb(NO_3)_2 + \underset{(Y)}{PbO_2} + 2H_2O$$

$$PbO_2 + 4HCl \rightarrow \underset{(Z)}{PbCl_2} + 2H_2O + Cl_2$$

$PbCl_2$ is insoluble in cold water but soluble in hot water.

$$\underset{(X)}{Pb_3O_4} + 8HCl \rightarrow \underset{(Z)}{3PbCl_2} + 4H_2O + Cl_2$$

16. (c) : Ionisation isomerism arises when the coordination compounds give different ions in solution, this condition is not satisfied with $[Co(en)_2Cl_2]Cl$.

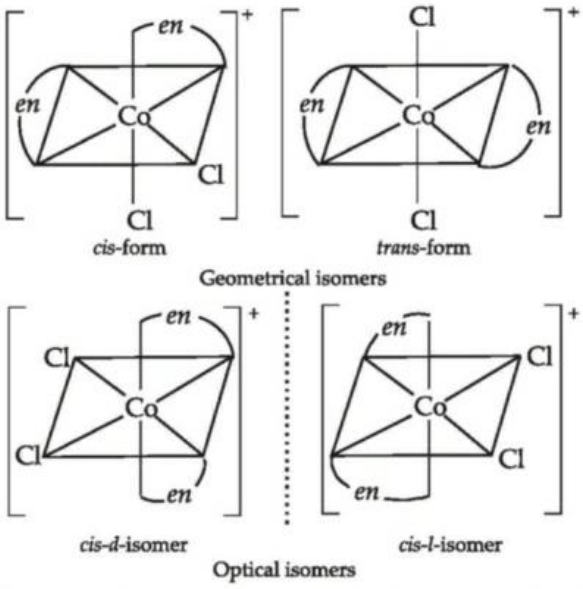

It is an octahedral complex.

17.

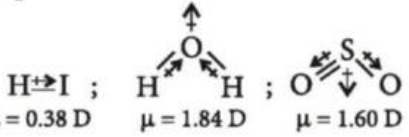

(c) : CO_2 being symmetrical has zero dipole moment. Among HI, SO_2 and H_2O, dipole moment is highest for H_2O as the central atom in it contains 2 lone pairs.

18. (d): For $HIn \rightleftharpoons H^+ + In^-$

$K_a = \frac{[H^+][In^-]}{[HIn]}$

$\therefore\quad pH = pK_a + \log\frac{[In^-]}{[HIn]}$

or $\quad pH - pK_a = \log\frac{[In^-]}{[HIn]}$

19. (a) : The electronic configuration of Rb is [Kr] $5s^1$

Thus, its valence electron enters in 5s-orbital.

For 5s orbital, $n = 5$

$l = 0$ (as orbital is s)

$m = -l$ to $+l$ including zero, $m = 0$; $s = +\frac{1}{2}$

Thus, the correct set of quantum numbers for the valence electron of rubidium is $5, 0, 0, +\frac{1}{2}$

20. (a) : Let the solubility of AgCNS and AgBr in water be x and y respectively.

$$AgCNS \rightleftharpoons \underset{x}{Ag^+} + \underset{x}{CNS^-}$$

$$AgBr \rightleftharpoons \underset{y}{Ag^+} + \underset{y}{Br^-}$$

$\therefore\quad [Ag^+] = (x + y)$, $[CNS^-] = x$, $[Br^-] = y$

$K_{sp[AgCNS]} = [Ag^+][CNS^-] = x(x + y)$

$\Rightarrow \quad 1 \times 10^{-12} = x(x + y)$ ...(i)

and $K_{sp[AgBr]} = [Ag^+][Br^-] = y(x + y)$

$\Rightarrow \quad 5 \times 10^{-13} = y(x + y)$ ...(ii)

On solving Eq. (i) and (ii), we get

$x = 8.16 \times 10^{-7}$ mol/L

$y = 4.08 \times 10^{-7}$ mol/L

21. (b): $2H_2S + SO_2 \rightarrow 3S + 2H_2O$

Here SO_2 acts as an oxidising agent and thus oxidises $H_2S(-2)$ to $S(0)$.

22. (a): $C_xH_y + \left[x + \frac{y}{4}\right] O_2 \rightarrow xCO_2 + \frac{y}{2} H_2O_{(v)}$

Initial vol.	500 mL	0	0
After reaction is complete	0	$500x$ mL	$\frac{y}{2} \times 500$ mL

Now, $500x = 2500$

$\therefore x = 5$

$\frac{500y}{2} = 3000$

$\therefore y = 12$

Thus, the formula of alkane is C_5H_{12}.

23. (b): The complete structures of the given compounds are as follows :

(a) 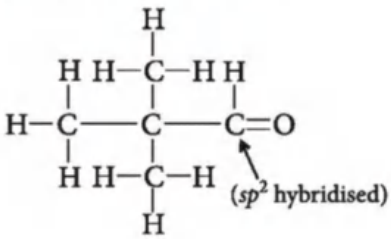

(b) 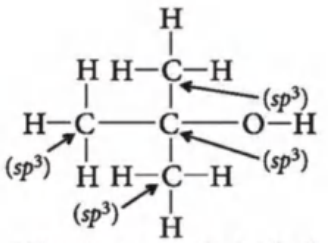

(All carbons are sp^3 hybridised)

(c) 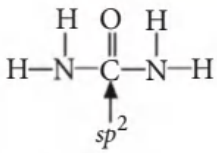

(d) 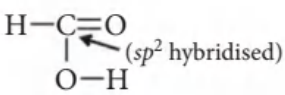

Thus, $(CH_3)_3C—OH$ uses only its sp^3-hybrid orbitals for bond formation.

24. (d): Compound 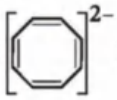 has $8 + 2 = 10\pi$-electrons, hence it is aromatic.

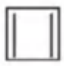 has $4\pi e^-$ and 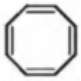 has $8\pi e^-$ then, these are antiaromatic compounds while 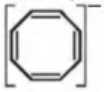 has $8 + 1 = 9\pi e^-$, hence, it is non-aromatic.

25. (a): $RCH_2CH_2OH \xrightarrow{PBr_3} RCH_2CH_2Br \xrightarrow{KCN}$

$RCH_2CH_2CN \xrightarrow{H_3O^+} RCH_2CH_2COOH$

26. (b): London or photochemical smog are the mixture of smoke and fog. London smog is formed in cool humid climate when carbon soot particles combine with gaseous oxides of sulphur. Since in this type of smog, carbon and SO_2 are present, it is reducing in nature. Photochemical smog, on the other hand occurs in warm, dry and sunny climate. It results in the formation of PAN. Since in photochemical smog, O_3 is present, it irritates the eyes, nose, lungs, etc.

27. (b): Number of atoms present in the unit cell

$$(Z) = \frac{d \times a^3 \times N_A}{M}$$

Given, $M = 2.7 \times 10^{-2}$ kg mol^{-1}

$a = 405$ pm $= 405 \times 10^{-12}$ m $= 4.05 \times 10^{-10}$ m

$d = 2.7 \times 10^3$ kg m^{-3}

$N_A = 6.022 \times 10^{23}$ mol^{-1}

Hence,

$$Z = \frac{(2.7 \times 10^3 \text{ kg m}^{-3})(4.05 \times 10^{-10} \text{ m})^3 \times (6.022 \times 10^{23} \text{ mol}^{-1})}{(2.7 \times 10^{-2} \text{ kg mol}^{-1})}$$

$= 4$

Since, there are four atoms per unit cell, the cubic unit cell must be face-centred.

28.

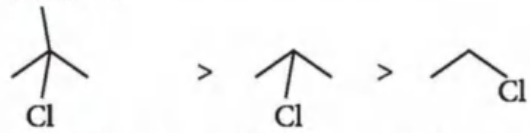

(a): Dehydrohalogenation reaction is also called β-elimination reaction and the reactivity of haloalkanes towards elimination reaction is:

3° > 2° > 1°.

2-Chloro-2-methylpropane	2-Chloropropane	1-Chloroethane
3°	2°	1°
III	II	I

29. (b): In general, electron releasing groups activate and electron withdrawing groups deactivate the benzene ring towards electrophilic substitution.

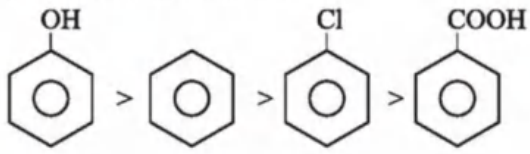

Hence, the correct order is :

30. (a) : $2K_{(g)} + L_{(g)} \rightarrow 2M_{(g)}$

$\Delta n_g = 2 - 3 = -1$

$\Delta H = \Delta U + \Delta n_g RT$

$= -10.5 \times 10^3 + (-1 \times 8.314 \times 298)$

$= -10500 + (-2477.572) = -12977.57\ J = -12.98\ kJ$

$\Delta G^\circ = \Delta H^\circ - T\Delta S^\circ$

$= -12.98 - 298\ (-44.1 \times 10^{-3})$

$= -12.98 + 13.14 = 0.16\ kJ$

Since ΔG° is +ve hence it is a non-spontaneous reaction.

31. (b) : $$\frac{P^\circ - P_s}{P^\circ} = \frac{\frac{w}{m}}{\frac{w}{m} + \frac{W}{M}}$$

w/m can be neglected in the denominator as compared to W/M.

$$\frac{w}{m} \times \frac{M}{W} = \frac{640 - 600}{640}$$

$$\frac{w}{m} \times \frac{M}{W} = \frac{40}{640} \Rightarrow \frac{2.175 \times 78}{m \times 39.08} = \frac{40}{640}$$

$$m = \frac{2.175 \times 78}{39.08} \times \frac{640}{40} = 69.46\ g\ mol^{-1}$$

32. (d) : The structural formula of the complex X is $[Cr(H_2O)_4Br_2]Cl{\cdot}H_2O$, one mole of which gives 2 moles of particles, *i.e.*, $[Cr(H_2O)_4Br_2]^+ + Cl^-$ and the formula of the complex Y is $[Cr(H_2O)_5Cl]Br_2$, one mole of which gives 3 moles of particles, *i.e.*, $[Cr(H_2O)_5Cl]^{2+} + 2Br^-$.

33.

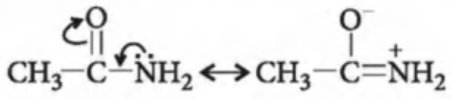

(b) : In $CH_3-C(=NH)-NH_2$, lone pair on $-NH_2$ remains more available for donation and its conjugate acid is resonance stabilised thus, it is most basic. Between $CH_3CH_2NH_2$ and $(CH_3)_2NH$, the later is more basic because of the presence of two alkyl groups which facilitate the donation of lone pair of electrons. $CH_3-C(=O)-NH_2$ is least basic as the lone pair of N is involve in resonance.

Thus, the correct order of basicity is I > III > II > IV.

34. (c) : $(AlH_3)_n$ is a polymeric hydride like $(BeH_2)_n$, $(MgH_2)_n$, etc.

35. (a)

36. (b) :

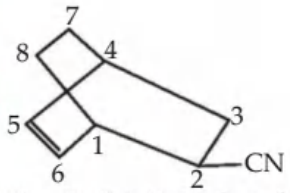

Bicyclo [2.2.2] oct-5-en-2-carbonitrile

37. (b) : Cationic polymerisation is favoured by the presence of electron donating group (*e.g.*, Me group). The more the electron donating group, the more stable is the intermediate carbocation, and as a result more favoured is the cationic polymerisation.

Stability of $(-\overset{+}{C})$ is

II. $Ph \rightarrow CH=CH_2 \xrightarrow{H^+} Ph-\overset{+}{C}H-CH_3$
(+*R* and –*I* effects of Ph)

I. $Me \rightarrow CH=CH_2 \xrightarrow{H^+} Me-\overset{+}{C}H-CH_3$
(+*I* effect of Me)

IV. $:\ddot{Cl} \leftarrow CH=CH_2 \xrightarrow{H^+} Cl \leftarrow \overset{+}{C}H-CH_3$
(–*I* and + *R* effect of Cl)

III. $CH_2=CH \rightarrow C(=O)-OMe \xrightarrow{H^+} CH_3-\overset{+}{C}H \rightarrow COOMe$
(–*I* effect of COOMe)

The decreasing reactivity order towards cation polymerisation is (II) > (I) > (IV) > (III).

38. (d) : Proline has a 2° amino group. Hence, it is not estimated by this method.

39. (b) : $-COCH_3$ group can be reduced to $-CH_2CH_3$ by either Zn-Hg, HCl or NH_2NH_2, OH^- but with Zn-Hg, HCl, dehydration of alcohol takes place.

40. (a) :

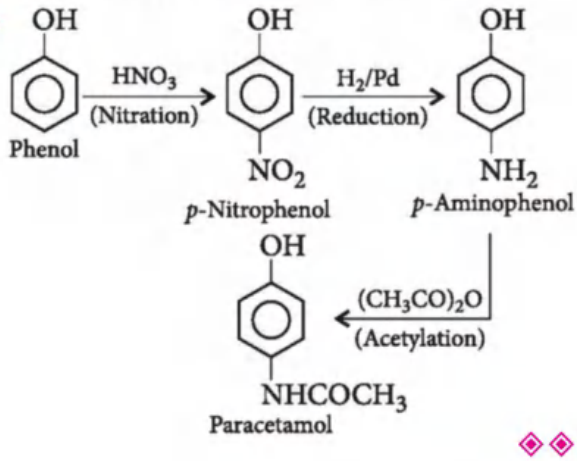

MONTHLY TEST DRIVE

XI

This specially designed column enables students to self analyse their extent of understanding of specified chapters. Give yourself four marks for correct answer and deduct one mark for wrong answer. Self check table given at the end will help you to check your readiness.

Total Marks : 120 **Time Taken : 60 Min.**

NEET

Only One Option Correct Type

1. At the same temperature calculate the ratio of average velocity of SO_2 to CH_4.
(a) 2 : 3 (b) 3 : 4 (c) 1 : 2 (d) 1 : 6

2. In which of the following the oxidation number of oxygen has been arranged in increasing order?
(a) $OF_2 < KO_2 < BaO_2 < O_3$
(b) $BaO_2 < KO_2 < O_3 < OF_2$
(c) $BaO_2 < O_3 < OF_2 < KO_2$
(d) $OF_2 < O_3 < KO_2 < BaO_2$

3. For an indicator, HIn

$$\underset{A}{HIn} \rightleftharpoons H^+ + \underset{B}{In^-}$$

as the pH changes from $pK_{In} - 1$ to $pK_{In} + 1$, $\frac{[B]}{[A]}$
(a) will vary from 0.1 to 10
(b) will vary from 10 to 0.1
(c) will vary from 1 to 10
(d) will vary from 10 to 1.

4. If 30 mL of H_2 and 20 mL of O_2 react to form water, what is left at the end of the reaction?
(a) 10 mL of H_2 (b) 5 mL of H_2
(c) 10 mL of O_2 (d) 5 mL of O_2

5. The enthalpy of hydrogenation of cyclohexene is -119.5 kJ mol^{-1}. If resonance energy of benzene is -150.4 kJ mol^{-1}, its enthalpy of hydrogenation would be
(a) -269.9 kJ mol^{-1} (b) -358.5 kJ mol^{-1}
(c) -508.9 kJ mol^{-1} (d) -208.1 kJ mol^{-1}

6. Borate salts when heated with conc. H_2SO_4 and C_2H_5OH produce characteristic green colouration on flame due to the formation of a volatile compound
(a) $(C_2H_5)_3B$ (b) B_2H_6
(c) $(C_2H_5)_3BO_3$ (d) B_2O_3

7. In diborane (B_2H_6) there are
(a) three $3c$-$2e^-$ bonds and three $2c$-$2e^-$ bonds
(b) four $3c$-$2e^-$ bonds and two $2c$-$2e^-$ bonds
(c) two $3c$-$2e^-$ bonds and four $2c$-$2e^-$ bonds
(d) none of the above.

8. Cl_2 and SO_2 are pollutants but used in bleaching of textiles. Bleaching action of Cl_2 and SO_2 is due to

	Cl_2	SO_2
(a)	oxidation	oxidation
(b)	reduction	reduction
(c)	reduction	oxidation
(d)	oxidation	reduction

9.

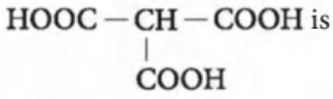

The correct IUPAC name of

is
(a) 2-carboxypropane-1, 3-dioic acid
(b) 2-carboxymalonic acid
(c) 1, 1,1-tricarboxymethane
(d) propane-1, 2, 3-tricarboxylic acid.

10.

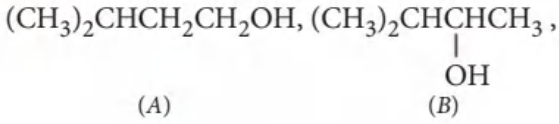

$(CH_3)_2CHCH{=}CH_2$ changes to *A*, *B* and *C* by using

(*A*) (*B*)

$(CH_3)_2\underset{\underset{C}{OH}}{CH}CH_2CH_3$

(a) H_2O/H^+, $BH_3{\cdot}THF/H_2O_2{\cdot}NaOH$, $Hg(OAc)_2/NaBH_4{\cdot}NaOH$

(b) H_2O/H^+, $Hg(OAc)_2/NaBH_4{\cdot}NaOH$, $BH_3{\cdot}THF/H_2O_2{\cdot}NaOH$

(c) $BH_3{\cdot}THF/H_2O_2{\cdot}NaOH$, $Hg(OAc)_2/NaBH_4{\cdot}NaOH$, H_2O/H^+

(d) $BH_3{\cdot}THF/H_2O_2{\cdot}NaOH$, H_2O/H^+, $Hg(OAc)_2/NaBH_4{\cdot}NaOH$

11. The number of electrons involved in the reduction of nitrate ion to hydrazine is

(a) 8 (b) 7
(c) 5 (d) 3

12. A certain mass of gas occupies a volume of 300 cc at 27°C and 620 mm pressure. The volume of this gas at 47°C and 640 mm pressure will be

(a) 400 cc (b) 510 cc
(c) 312 cc (d) 350 cc

Assertion & Reason Type

Directions : In the following questions, a statement of assertion is followed by a statement of reason. Mark the correct choice as :

(a) If both assertion and reason are true and reason is the correct explanation of assertion.
(b) If both assertion and reason are true but reason is not the correct explanation of assertion.
(c) If assertion is true but reason is false.
(d) If both assertion and reason are false.

13. **Assertion :** It is impossible to determine the exact position and exact momentum of an electron simultaneously.
Reason : The path of an electron in an atom is clearly defined.

14. **Assertion :** Kjeldahl method is not applicable to nitro compound, azo compound and pyridine.
Reason : Kjeldahl method is used for halogen estimation.

15. **Assertion :** Bromobenzene upon reaction with Br_2/Fe gives 1, 4-dibromobenzene as the major product.
Reason : In bromobenzene, the inductive effect of the bromo group is more dominant than the mesomeric effect in directing the incoming electrophile.

JEE MAIN / JEE ADVANCED

Only One Option Correct Type

16. An inorganic compound (X) which produces brick red colouration as flame. When (X) dissolves in water produces alkaline solution and a combustible gas (Y).(X) and (Y) are respectively.

(a) CaO, O_2 (b) Ca_3N_2, NH_3
(c) $CaCO_3, CO_2$ (d) CaH_2, H_2

17. The correct order of acidic strength is

(a) $Cl_2O_7 > SO_2 > P_4O_{10}$
(b) $K_2O > CaO > MgO$
(c) $CO_2 > N_2O_5 > SO_3$
(d) $Na_2O > MgO > Al_2O_3$

18. The degree of dissociation of dinitrogen tetraoxide, $N_2O_{4(g)} \longrightarrow 2NO_{2(g)}$ at temperature T and total pressure P is α. Which one of the following is the correct expression for the equilibrium constant (K_p) at this temperature?

(a) $\dfrac{2\alpha}{(1-\alpha)^2}$ (b) $\dfrac{\alpha^2 P}{(1-\alpha)}$

(c) $\dfrac{4\alpha^2}{(1-\alpha^2)}$ (d) $\dfrac{4\alpha^2 P}{(1-\alpha^2)}$

19.

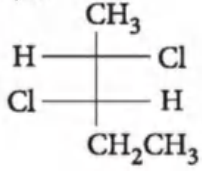

The configuration of 2, 3-dichloropentane whose structure is shown, is

(a) 2R, 3R (b) 2R, 3S
(c) 2S, 3R (d) 2S, 3S

More than One Options Correct Type

20. Which of the following are wrong statements?

(a) NO is more harmful than NO_2.
(b) SO_2 is more harmful than SO_3.
(c) Acid rain contains mainly HNO_3.
(d) Acid rain contains mainly H_2SO_4 and lesser concentrations of HNO_3 and HCl.

21. 22.44 kJ energy is required to convert 8 g of gaseous atom of metal M to $M^+_{(g)}$ if $I.E._1$ of metal M = 374 kJ/mol. Select correct statement for metal M.

(a) 0.6 mole gaseous ion (M^+) are formed.
(b) Same energy can convert all $M^+_{(g)}$ to $M^{2+}_{(g)}$.
(c) Atomic mass of metal = 133.33 g mol^{-1}.
(d) 3.613×10^{22} atoms of M are converted to $M^+_{(g)}$.

22. H_2 can be obtained from
(a) the reaction of water with ionic hydrides
(b) water gas by oxidation of CO into CO_2 (by steam) which can be easily removed by dissolving in H_2O
(c) electrolysis of water
(d) reaction of NaOH with Zn.

23. Isotones of $^{76}_{32}Ge$ are
(a) $^{77}_{32}Ge$ (b) $^{77}_{33}As$ (c) $^{77}_{34}Se$ (d) $^{78}_{34}Se$

Numerical Value Type

24. $CH_3-C\equiv CH \xrightarrow[2.\ D_3O^+]{1.\ NaNH_2} A \xrightarrow[Pd\text{-}BaSO_4]{D_2} B$

Total number of deuterium atoms in the final product is

25. How many of the following metals liberate dihydrogen from water either at room temperature or on heating?

Zn, Mg, Na, Al, Ti, Cr, W

26. The equilibrium constant K_{sp} for the given reaction is found to be $x \times 10^{-10}$.

$AgCl_{(s)} \rightleftharpoons Ag^+_{(aq)} + Cl^-_{(aq)}$

Using the data $\Delta G^\circ_f(AgCl) = -109.4$ kJ, $\Delta G^\circ_f(Ag^+) = 77.1$ kJ and $\Delta G^\circ_f(Cl^-) = -131.2$ kJ.
The value of x is

Matrix Match Type

BeO and $Be(OH)_2$ are amphoteric while the oxides and hydroxides of other alkaline earth metals are basic. The solubility of hydroxides increases as we move down the group from Be to Ba but the solubility of sulphates and carbonates decreases in that order. The thermal stability of carbonates and sulphates of alkaline earth metals increases from Be to Ba as we move from top to bottom in the group.

27. Which of the following metal carbonates decomposes on heating?
(a) $MgCO_3$ (b) Na_2CO_3
(c) K_2CO_3 (d) Rb_2CO_3

28. The solubility in water of sulphates down the Be group is Be > Mg > Ca > Sr > Ba. This is due to
(a) high heat of solvation for smaller ions like Be^{2+}
(b) increasing molecular weight
(c) decreasing lattice energy
(d) increase in melting points.

29. Match the molecules given in Column I with their characteristics given in Column II.

Column I	Column II
(A) O_2^-	(P) Bond order 2.5 and paramagnetic
(B) N_2	(Q) Bond order 1.5 and paramagnetic
(C) N_2^+	(R) Bond order 1 and paramagnetic
(D) B_2	(S) Bond order 3 and diamagnetic

	A	B	C	D
(a)	Q	S	P	R
(b)	P	S	R	Q
(c)	R	P	Q	S
(d)	Q	S	R	P

30. Match the terms given in Column I with the compounds given in Column II.

Column I	Column II
(A) Markovnikov product	(P) $CH_3-CH=CH_2 \xrightarrow[H_2O_2,\ h\nu]{HBr}$
(B) Anti-Markovnikov product	(Q) 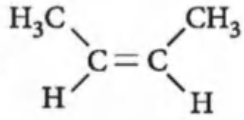 $\xrightarrow{CHCl_3 + KOH}$
(C) Peroxide effect	(R) 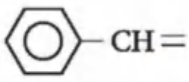 $\xrightarrow{HCl}$
(D) Mixture of stereoisomers	(S) $CF_3-CH=CH_2 \xrightarrow{HBr}$

	A	B	C	D
(a)	R	P, S	P	Q, R
(b)	P	P, S	Q, R	R
(c)	R	P, S	Q	R
(d)	Q, R	P, S	R	Q

Keys are published in this issue. Search now! ☺

SELF CHECK

No. of questions attempted	.....
No. of questions correct	.....
Marks scored in percentage	.....

Check your score! If your score is

> 90%	EXCELLENT WORK !	You are well prepared to take the challenge of final exam.
90-75%	GOOD WORK !	You can score good in the final exam.
74-60%	SATISFACTORY !	You need to score more next time.
< 60%	NOT SATISFACTORY!	Revise thoroughly and strengthen your concepts.

LEARN FAST

Electron Displacements in Organic Compounds

The behaviour of an organic compound is influenced to a large extent by the electron displacements taking place in its covalent bonds. These displacements may be of permanent nature or temporary which take place in presence of another species in the molecule. The acidity and basicity of organic compounds, their stability, their reactivity towards other substances, etc. can easily be predicted by considering such electronic displacements.

Inductive Effect

- This is a permanent effect operating in polar covalent bonds. The induction of a permanent dipole in a covalent bond bearing two unlike atoms of different electronegativities is referred to as the inductive effect.
- The development of partial +ve and –ve charges is due to the drift of the shared pair of electrons towards the more electronegative atom resulting in the origin of small fractional charges on the constituent atoms.

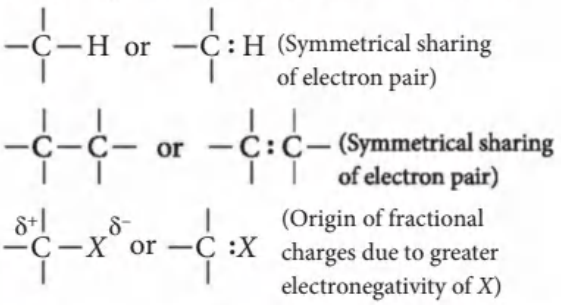

- When a carbon atom is bonded to a hydrogen (C – H) or another carbon (C – C) atom by a covalent bond such as in alkanes, the sharing of electron pair is symmetrical between them.

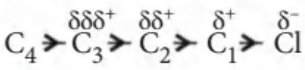

- The direction of displacement is shown by placing an arrow head midway along the line representing the sigma bond.

- The inductive effect of an atom or a group of atoms diminishes rapidly with distance. In fact, the inductive effect is almost negligible beyond two carbon atoms from the active atom or group.
- Inductive effect does not involve actual transfer of electrons from one atom to another but merely helps in displacing them permanently.
  - **Groups with –*I* effect :**
    $NO_2 > CN > COOH > F > Cl > Br > I > OCH_3 > C_6H_5$
    Decreasing order of – *I* effect ⟶
  - **Groups with +*I* effect :**
    $(CH_3)_3C > (CH_3)_2CH > C_2H_5 > CH_3 > H$
    Decreasing order of +*I* effect ⟶
- The phenomenon of inductive effect is very important in organic chemistry as it is helpful in explaining a number of facts.
  - **Reactivity of alkyl halides :** The presence of halogen atoms in the molecule of alkyl halide creates a centre of low electron density which is readily attacked by the negatively charged reagents.

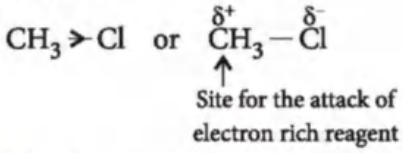

  - **Dipole moment :** As the inductive effect increases, the dipole moment increases.

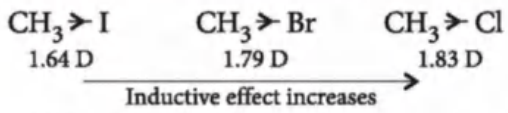

  - **Relative acid strength of chloroacetic acids and acetic acid :**

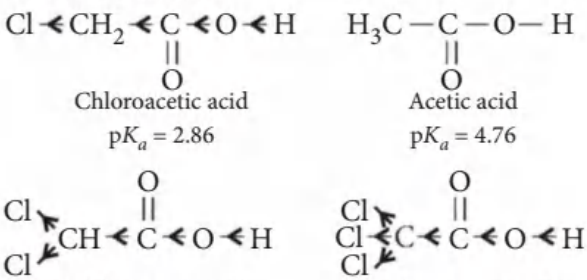

The decreasing order of acid strength :

$Cl_3CCOOH > Cl_2CHCOOH > ClCH_2COOH > CH_3COOH$

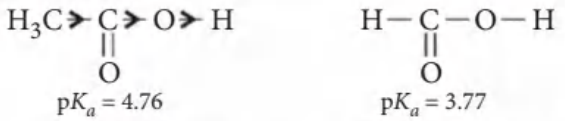

- **Relative acid strength of formic acid and acetic acid :**

$pK_a = 4.76$ $\qquad$ $pK_a = 3.77$

Methyl group has an electron releasing inductive effect (+*I* effect). Therefore acetic acid is a weaker acid than formic acid.

- **Relative acid strength of fluoroacetic acid, chloroacetic acid, bromoacetic acid and iodoacetic acid :** Halogenated acids are much stronger acids than the parent acid and the acidity increases almost proportionately with the increase in electronegativity of the halogen present which helps in repelling the proton from the hydroxy group of acid.

  $FCH_2COOH > ClCH_2COOH > BrCH_2COOH > ICH_2COOH$

  – Since the inductive effect decreases with increase in distance of halogen atom from the carboxylic group, the strength of the acid is proportionally decreased.

$CH_3CH_2CH(Cl)COOH > CH_3CH(Cl)CH_2COOH$
α-Chlorobutyric acid $\qquad$ β-Chlorobutyric acid

$> CH_2(Cl)CH_2CH_2COOH > CH_3CH_2CH_2COOH$
γ-Chlorobutyric acid $\qquad$ *n*-Butyric acid

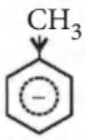

- **Relative reactivity of toluene (methylbenzene) and benzene in aromatic substitution reactions :** Aromatic substitution reactions are generally electrophilic in nature. Methyl has an electron releasing inductive effect (+*I* effect). Therefore, toluene with higher electron density is more reactive than benzene in electrophilic substitution reactions.

Toluene $\qquad$ Benzene

(High electron density)
(More reactive towards electrophilic substitution reactions)

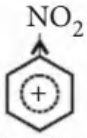

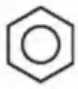

- **Relative reactivity of nitrobenzene and benzene in electrophilic aromatic substitution reactions :**

Nitrobenzene (–*I* effect due to $-NO_2$) $\qquad$ Benzene

(Lower electron density)
(Less reactive towards electrophilic substitution reactions)

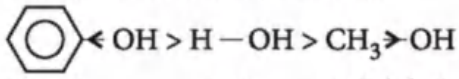

- **Relative acid strength of water, phenol and methyl alcohol :** As compared to water, phenol is more acidic (–*I* effect) but methyl alcohol is less acidic (+*I* effect).

Phenol $\qquad$ **Water** $\qquad$ **Methyl alcohol**

- **Strength of base :** A compound is said to be basic in nature, if it is capable of accepting a proton. Base strength is defined as the tendency to donate an electron pair for sharing. The difference in base strength can be explained on the basis of inductive effect.
  - As compared to ammonia, methylamine is more basic (+*I* effect) while aniline is less basic and diphenylamine is a still weaker base (–*I* effect).

    $CH_3NH_2 > NH_3 > C_6H_5NH_2 > (C_6H_5)_2NH$
  - The decreasing order of base strength in alcohols is due to +*I* effect of alkyl groups.

$(CH_3)_3COH > (CH_3)_2CHOH > CH_3CH_2OH > CH_3OH$
3° $\qquad$ 2° $\qquad$ 1° $\qquad$ methyl

  - Greater the tendency to donate electron pair for coordination with proton, more is the basic nature, *i.e.*, more the negative charge on nitrogen atom (due to +*I* effect of alkyl group), higher is the basic strength.

    Thus, the basic nature decreases in the order,

Alkyl group	**Relative basic strength**
CH_3	$R_2NH > RNH_2 > R_3N > NH_3$
C_2H_5	$R_2NH > R_3N > RNH_2 > NH_3$

- **Relative stabilities of carbocations :**

  $(CH_3)_3\overset{+}{C} > (CH_3)_2\overset{+}{C}H > CH_3\overset{+}{C}H_2 > \overset{+}{C}H_3$

- **Reactivity of carbonyl compounds in nucleophilic addition reactions :** +*I* group increases electron availability on carbonyl carbon. This therefore decreases the rate of nucleophilic addition. On the other hand, electron withdrawing –*I* effect decreases electron availability on carbonyl carbon and thereby increases the rate of nucleophilic addition.

$$CCl_3-\overset{\overset{O}{||}}{C}-H > H-\overset{\overset{O}{||}}{C}-H > H_3C-\overset{\overset{O}{||}}{C}-H > CH_3-\overset{\overset{O}{||}}{C}-CH_3$$

Decreasing order of nucleophilic addition

- Inductive effect is also dependent on the difference in the state of hybridisation of the atoms linked by covalent bond.
  - Relative acidity of hydrocarbons may be given as :

    $$\underset{sp}{HC\equiv CH} > \underset{sp^2}{CH_2=CH_2} > \underset{sp^3}{CH_3-CH_3}$$

  - Relative basicity of corresponding carbanions is as :

    $$CH_3-\bar{C}H_2 > CH_2=\bar{C}H > CH\equiv\bar{C}$$

  - The acid strength of acrylic acid ($CH_2 = CHCOOH$) is considerably higher than that of propionic acid (CH_3CH_2COOH) due to the electron withdrawing inductive effect of the sp^2-hybridised carbon atom of the α,β-double bond even though the resonance effect of the α,β-unsaturated carbon system would tend to decrease the acid strength.

Field Effect

- Inductive effect is a permanent effect in the ground state of the molecule and usually operates through single bonds. However, when the inductive effect is transmitted through space or solvent molecules, it is known as field effect.

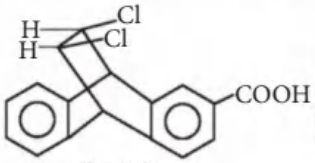

- The two chlorine atoms in (I) and (II) exert the same inductive effect with respect to the position of electrons associated with the —COOH group and consequently the two compounds should exhibit the same acid strength.

$pK_a = 5.67$
(I)

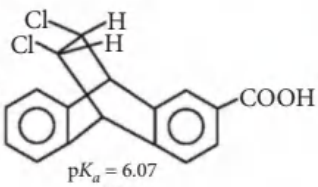

$pK_a = 6.07$
(II)

However, the two chlorine atoms in the molecule (I), being closer to the acid group as compared to (II), will exert greater electron withdrawing effect in (I) as compared to (II). Hence the isomer (I) is a stronger acid than (II).

Electromeric Effect

- This is a temporary effect operating in unsaturated compounds only at the demand of a nearby reagent and as soon as this attacking reagent is removed, the original condition is restored.

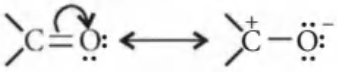

- It involves the complete transfer of π-electrons of multiple bond, because π-bonds are loosely held and easily polarisable.

Thus the complete transfer of shared pair of π-electrons of a multiple bond to the more electronegative atom of the bonded atoms due to the requirement of an attacking reagent is called electromeric effect (*E*-effect).

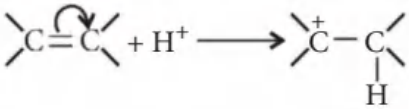

- When the transfer of π-electrons takes place towards the attacking reagent (electrophile), the effect is called +*E*-effect.

$$\underset{\text{Propene}}{CH_3-CH=CH_2} + H^+ \longrightarrow CH_3-\overset{+}{C}H-CH_3$$

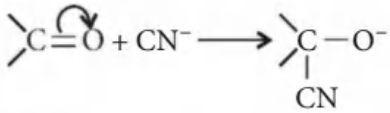

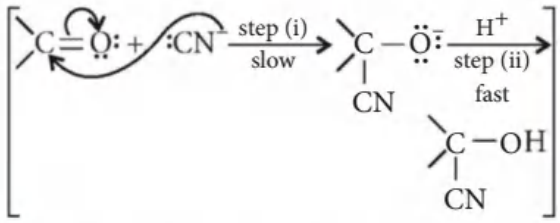

- When the transfer of electrons takes place away from the attacking reagent, the effect is called –*E*-effect.

- When the *I*- and *E*-effect occur together in a molecule, they may be assisting or opposing each other. When they are opposing, the *E*-effect generally dominates over *I*-effect.
- **Applications :**
  - Electrophilic addition reactions of unsaturated compounds involve the polarisation of the carbon- carbon double bond in the presence of attacking electrophiles like H^+.

- Nucleophilic addition reactions of carbonyl compounds involve polarisation through electromeric effect of the carbon-oxygen double bond in the presence of a nucleophile.

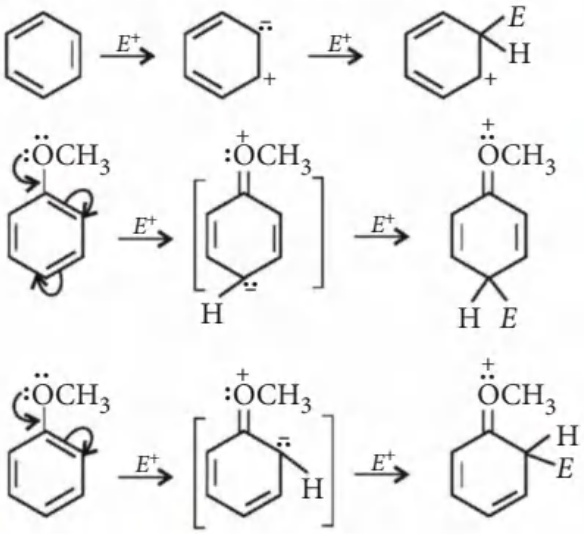

- Electrophilic substitution reactions of benzenoids involve polarisation through electromeric effect of the benzene ring when an electrophile (E^+) approaches them.

Hyperconjugation

- Hyperconjugation is the stabilizing interaction that results from the interaction of the electrons in a sigma bond (usually C – H or C – C) with an adjacent empty or partially filled non-bonding π-orbital or antibonding *p*-orbital to give an extended molecular orbital that increases the stability of the system.
- Conjugated dienes like 1,3-butadiene have been found to be more stable than simple alkenes like 1-butene. This has been explained in terms of delocalization of π-electrons.
- Besides conjugation even alkyl groups bearing hydrogen on the carbon that is attached to doubly bonded carbon atoms tend to increase the stability of alkenes.
- Propene ($CH_3 — CH = CH_2$) for example has been found to be more stable than ethene ($CH_2 = CH_2$) by about 11 kJ/mole.

  This can be explained in terms of delocalization of electrons which takes place by the overlapping between a π-orbital of carbon and a σ-orbital of the H of methyl group. As a result of this overlapping, each pair of electrons does not just bind together two atoms *i.e.*, the doubly bonded carbons or the carbon and hydrogen but all the four atoms. This delocalization which involves σ-bond orbitals also, is referred to as hyperconjugation or σ, π-conjugation.

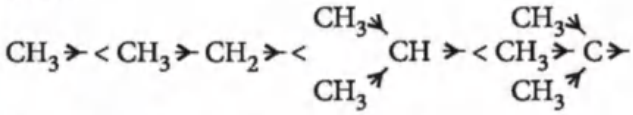

- The concept of hyperconjugation was developed on the basis of discovery of anomalous electron releasing pattern of alkyl groups. The inductive (+*I*) effect of alkyl groups is normally in the following order :

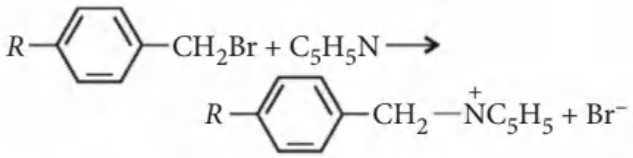

- Baker and Nathan observed that when alkyl groups are attached to an unsaturated system, the order of inductive effect is disturbed and in some cases actually reversed. For example, the rate of reaction of *p*-alkyl benzyl bromide with pyridine was contrary to what was expected from the order of the inductive effect of the substituent alkyl group *i.e.*, rate of the above reaction follows the order :

  methyl > ethyl > isopropyl > *tert* butyl.

  This effect is known as Baker-Nathan effect. It is a permanent effect. In fact hyperconjugation is an extension of resonance.
- Resonance effect involves delocalization of π-electrons of two or more conjugated double bonds while hyperconjugation involves delocalization of σ-electrons. Hyperconjugation can be described as double bond - no bond resonance.
- Conjugation between the σ-electrons of single bond and π-electrons of multiple bond *i.e.*, σ,π-conjugation is known as hyperconjugation.
- **Hyperconjugation is of two types :**

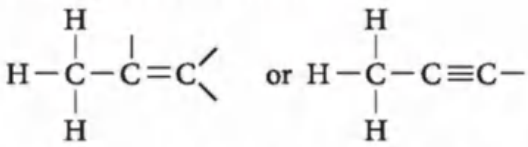

  - **Sacrificial hyperconjugation :** The essential condition is the attachment of alkyl group to double bond or triple bond.

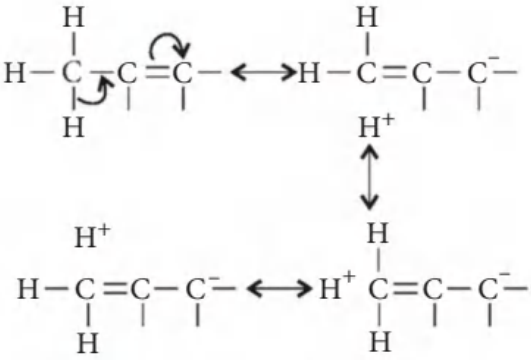

    Carbon atom of alkyl group attached to double bond must contain atleast one hydrogen atom in hyperconjugation.

It involves a sort of sacrifice of bond.

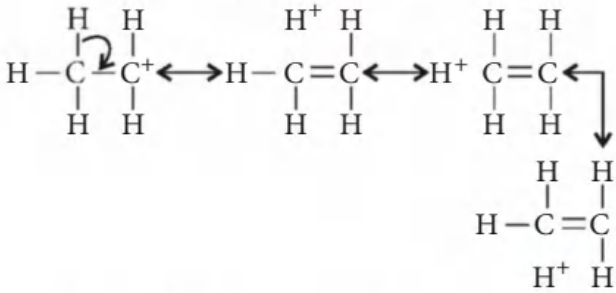

- **Isovalent hyperconjugation :** This kind of hyperconjugation involves no sacrifice of bonds. Ethyl radicals have the same number of real bonds as the classical structure.

- **Significance of hyperconjugation :**

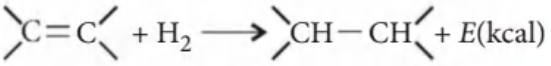

  - **Heat of hydrogenation :**

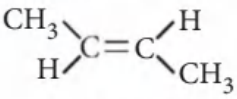

Lesser the heat of hydrogenation, lesser is the internal energy and more is the stability of the system. Hyperconjugation decreases the heat of hydrogenation.

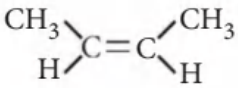

trans-2-Butene
ΔH = 27.6 kcal/mol

cis-2-Butene
ΔH = 28.6 kcal/mol

$CH_3-CH=CH_2$
Propene
ΔH = 30.1 kcal/mol

$CH_2=CH_2$
Ethylene
ΔH = 32.8 kcal/mol

cis-2-Butene is less stable than *trans*-2-butene due to repulsion between two bulkier groups close to each other.

  - **Stability of carbonium ions :** Greater the number of H-atoms present on the carbon atoms α to unsaturation, more are the resonating forms possible due to hyperconjugation and thus greater is the stability of carbonium ion.
  - **Bond length :** Hyperconjugation, like conjugation and resonance, also affects bond length.

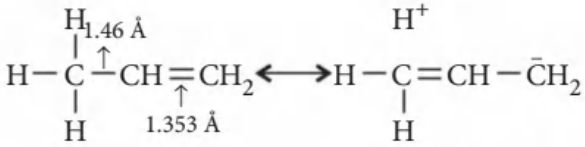

Bond length in propene is 1.46 Å in contrast to normal 1.54 Å (in propane). It is due to the partial double bond character acquired and hence a little shorter.

  - **Dipole moment :** Since hyperconjugation causes the development of charges, it also affects the dipole moment in the molecule.

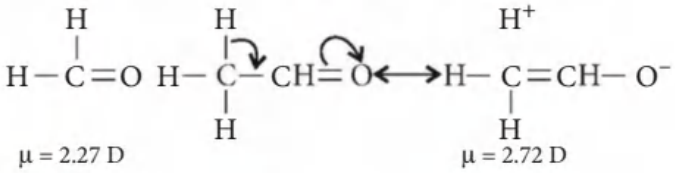

μ = 2.27 D $\qquad$ μ = 2.72 D

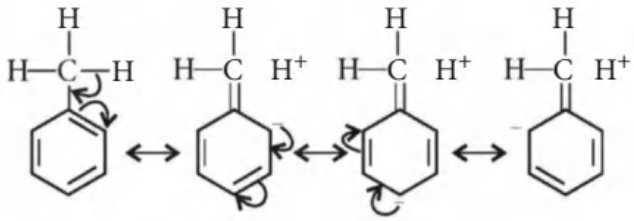

  - *Ortho-para* directing property of methyl group in toluene is partly due to $+I$ effect and partly due to hyperconjugation.

Resonance Effect

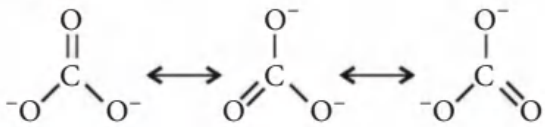

- The concept of resonance pertains to the fact that there are a number of compounds which could be assigned two or more Lewis structures, differing only in the relative position of electrons. However, the actual properties of the substance are not represented by any of these structures but by a structure which is a 'blend' or 'hybrid' of various contributing structures. For example, the following three Lewis structures can be written for the carbonate anion.

These structures reveal that the carbonate anion contains two carbon-oxygen single bonds and one carbon-oxygen double bond but neither of these predictions is consistent with the observation that

MtG

For Inquiries
1800 10 38673

Find all your
QUESTIONS here,
before getting them
in your exam.

By not studying
MORE but
ACCURATE...

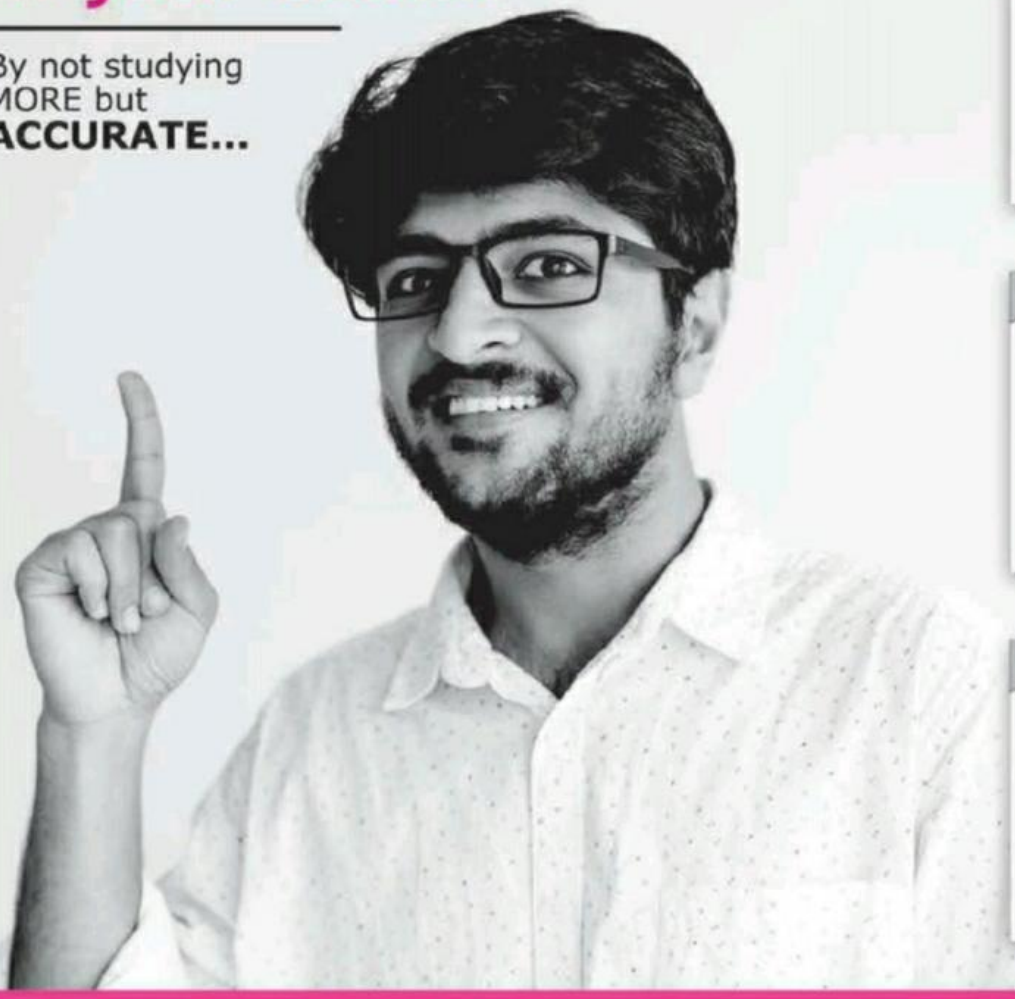

Our Books

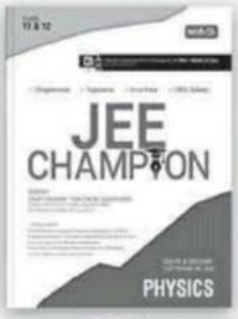

₹800/-

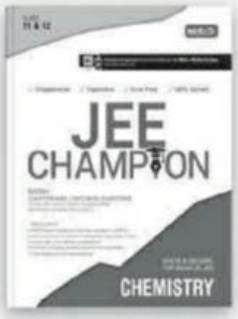

₹800/-

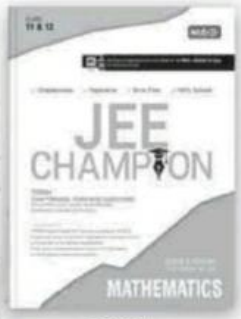

₹800/-

JEE 2020 exams are nearing and all the students must be in the stage of preparation with full dedication and hard work. But have you put your knowledge to test? With our 38 years of experience, we would suggest you to put yourself through MTG's JEE Champion Series so that you can be sure about your level of preparation and find your core strengths and capabilities. The best part is you study at a pace you're comfortable with. Because it's all chapters, topicwise.

Attempt all questions from this book on the **Web + Mobile for free**
See Instructions Inside

all the C – O bonds in carbonate anion are of equal length (1.30 Å).

- If single and double bonds are present alternatively in a molecule (in case of conjugated system) then π-electrons are delocalized *i.e.*, electrons can flow from one part to another part of the system. This flow of electrons is due to resonance and it results in polarity of the system.

$$CH_2{=}CH{-}CH{=}CH_2 \longleftrightarrow \overset{\delta^+}{C}H_2{-}CH{=}CH{-}\overset{\delta^-}{C}H_2$$

This effect is called mesomeric effect and is transmitted throughout the chain. This is also a permanent effect like inductive effect.

- **Resonance effect is of two types :**
  - ***+M* or *+R* effect :** The groups which donate the electrons to the double bond or to a conjugated system are said to have *+M* effect or *+R* effect. *e.g.*, – OH, – O*R*, – NH*R*, – NR_2, – Cl, – Br, –I, etc.
  - ***–M* or *–R* effect :** The groups which withdraw the electrons from the double bond or from a conjugated system towards themselves are said to have —*M* effect or –*R* effect. *e.g.*, $>C{=}O$, —CHO, —CN, —NO_2, —COO*R*, etc.
- The term mesomerism is used synonymously with resonance. Molecule showing resonance involves overlap of *p*-orbitals in both directions and there is participation of each *p*-electron in more than one bond. In other words resonance and delocalization are used often in the same sense.

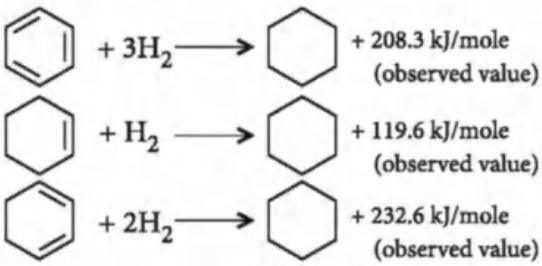

- **Resonance energy :** Resonance hybrid is more stable than any single discrete structure. This can be explained in terms of energy of stabilization known as resonance energy. The resonance energy is calculated from the difference between the theoretical and experimental heats of hydrogenation of the compound.

Cyclohexane

The main postulates of resonance theory are :

- Resonating structures should differ only in the position of electrons, not in the position of atoms.
- Resonating structures should have the same number of unpaired electrons.
- Greater the stability of a contributing structure, greater is its contribution to the hybrid.
- Smaller the difference in the energy contents (or stabilities) of the contributing structures, greater is the resonance energy of that hybrid.
- The polar contributing structures involving distinct charges, are less stable (and hence less important) than those which do not involve any charges.
- Greater the number of contributing structures, greater is the stability.
- Larger the number of bonds in a contributing structure, greater is the stability of that structure.
- All the atoms should have octet of electrons except hydrogen which has duplet. The resonance structures which violate octet rule, should not be considered.
- The skeleton of the molecule should be planar in conjugated system which is necessary in order to achieve maximum overlap of *p*-orbitals. Any structural feature that destroys coplanarity of the conjugated system inhibits resonance. This inhibition is known as steric inhibition of resonance.
- In resonance hybrid, the bond lengths are different from those in the contributing structures.
- No. of π-bonds ∝ No. of contributing structures ∝ Resonance energy ∝ Stability

- **Applications :**
  - By knowing the resonating structures, we can get bond order in a given ion as :

$$\text{Bond order} = \frac{\text{Total no. of bonds}}{\text{Total no. of resonating structures}}$$

  - Resonating structures of dienes :

$$\underset{(I)}{CH_2{=}CH{-}CH{=}CH_2} \longleftrightarrow \underset{(II)}{CH_2{=}CH{-}\overset{+}{C}H{-}\ddot{\overset{-}{C}}H_2} \longleftrightarrow \underset{(III)}{\overset{+}{C}H_2{-}CH{=}CH{-}\ddot{\overset{-}{C}}H_2}$$

The contributing structures (II) and (III) provide a satisfactory explanation for 1,2 and 1,4 addition and stability of conjugated dienes over simple alkenes.

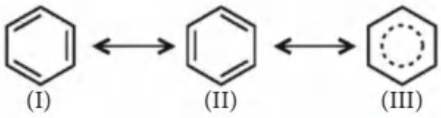

- All the carbon–carbon bonds in benzene are equivalent, (there are no true single and double bonds as expected from the contributing structures) having exactly the same length (139 pm).

Besides this, benzene has large resonance energy (151 kJ/mole) and hence stability is expected for this system.

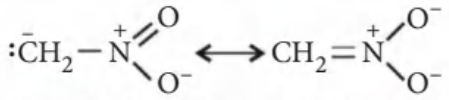

- The lower pK_a values of nitromethane and acetyl acetone are simply because of resonance stabilisation of their conjugate bases.

Resonance stabilised conjugate base of nitromethane

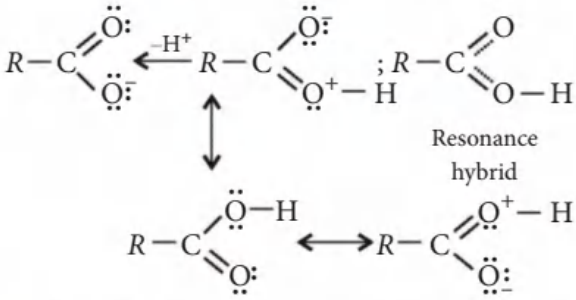

- The acidity of carboxyl group is primarily because of ease of proton release and later, the conjugate base carboxylate ion, is stabilised by forming two equivalent contributing forms.

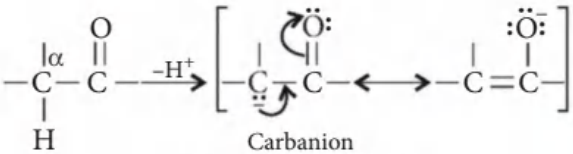

- **Acidity of α-hydrogen in carbonyl compounds :** This is due to the resonance stabilisation of resulting carbanions.

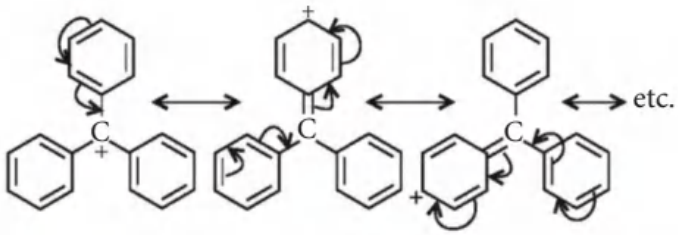

- **Stability of triphenylmethyl cation :** Its stability is due to the extensive delocalisation of the positive charge.

- **Acidic character of phenols :** Phenol is a weak acid. The acidic nature of phenol is due to the formation of stable phenoxide ion in solution.

$$C_6H_5OH + H_2O \rightleftharpoons \underset{\text{Phenoxide ion}}{C_6H_5O^-} + H_3O^+$$

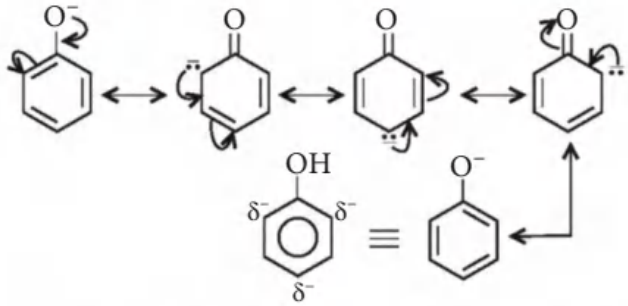

Phenoxide ion is stable due to resonance.

The negative charge is spread throughout the benzene ring. This charge delocalization is a stabilizing factor in the phenoxide ion and increased acidity of phenol. No resonance is possible in alkoxide ions (RO^-) derived from alcohols. The negative charge is localized on oxygen atom. Thus, alcohols are less acidic than phenols.

- **Effect of substituents on the acidity of phenols :** Presence of electron attracting group ($-NO_2$, $-NR_3^+$, $-CN$, $-CHO$, $-COOH$) on the benzene ring increases the acidity of phenol. Nitro group in nitro phenol if present in ortho and para positions would stabilise the phenoxide ion by dispersal of negative charge through resonance or mesomeric effect, to a greater extent and will be more acidic than phenol.

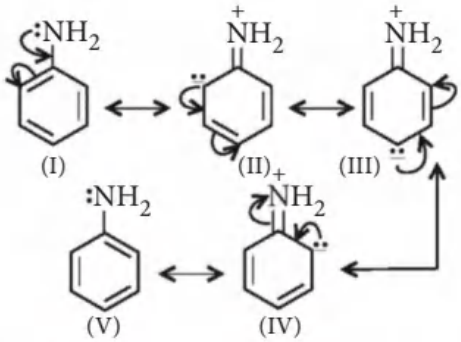

- **Base weakening effect of amines :** In case of aryl amines, resonance effect comes into play. Aniline, for example is a resonance hybrid of structures I to V.

Aniline is far less weaker base than aliphatic amines, primarily due to its resonance stabilization and secondarily, the anilinium cation loses the stabilization because of protonation. Electron withdrawing groups like $—NO_2$ when present at *o*- or *p*- position with respect to aniline will further weaken the basic character of aniline. *e.g.*, *p*-nitroaniline is a weaker base than aniline. The extra base weakening effect when nitro is in the *o*-position, is primarily due to short distance (*–I* effect assisting the resonance), and secondarily, because of direct interaction (both steric and hydrogen bonding). Thus, *o*-nitroaniline is such a weak base that its salts are largely hydrolysed in aqueous solution.

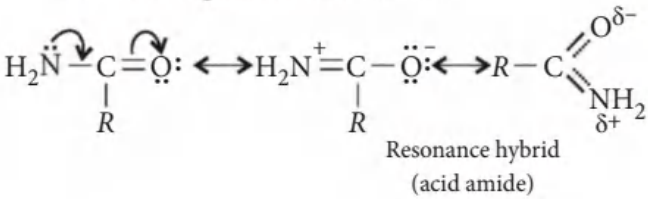

In contrast to amines, the amides and imides are much less basic because of the resonance stabilisation of the molecules. It is practically difficult to protonate an imide.

Resonance hybrid
(acid amide)

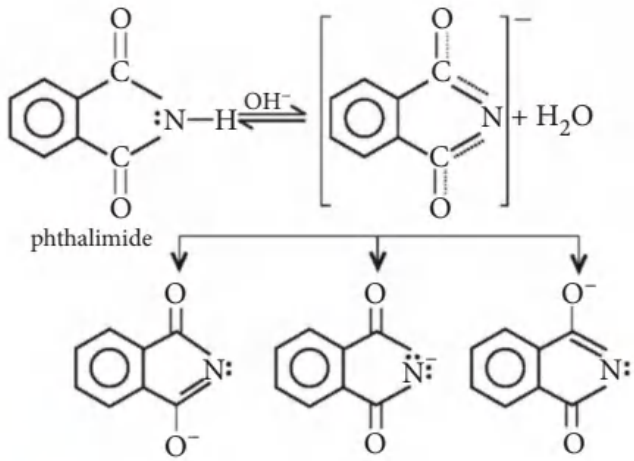

Resonance Effect *vs* Inductive Effect

Both are permanent effects, but there are significant differences between the two which are outlined below :

- Resonance effect operates in unsaturated (preferably one with a conjugated system) compounds while inductive effect operates in compounds containing σ-bonds. In other words, π-electrons are involved in resonance effect but only σ-electrons are involved in inductive effect.
- Inductive effect is distance dependent (its intensity decreases sharply with distance from the crucial atom in the chain) while resonance effect is not.
- Resonance effect involves delocalisation of electrons, but there is no such delocalisation in compounds showing inductive effect.

Directive or Orientation Effect

The substituent already present on the benzene ring directs the incoming substituent to occupy, (2 or 6) *ortho*, *meta* (3 or 5) or *para* (4) position. This direction depends on the nature of the first substituent and is called directive or the orientation effect.

- **Class I : (*o*, *p*-directing groups) :** –*R*(alkyl), –OH, –SH, $–NH_2$, –O*R*, –NH*R*, $–NR_2$, –NHCO*R*, –Cl, –Br, –I, $–CH_2Cl$, $–CH_2OH$, $–CH_2NH_2$, $–CH_2CN$, $–CH_2COOH$, $–CH = CH_2$, $–CH = CHCOOH$, $–C_6H_5$, –N = N, –NC, etc.
- **Class II : (*m*-directing groups) :** $–SO_3H$, $–NO_2$, –CHO, –COOH, –CN, $–NH_3Cl$, $–SO_2Cl$, –COCl, –COO*R*, –CO*R*, $–CCl_3$, $–\overset{+}{N}H_3$, $–\overset{+}{N}H_2R$, $–\overset{+}{N}R_3$, , etc.

  All *ortho*, *para*-directing substituents possess atleast one non-bonding electron pair on the 'key atom'

  $–\ddot{\underset{..}{C}}l:, –\ddot{\underset{..}{B}}r:, –\ddot{\underset{..}{O}}H, –\ddot{O}CH_3, –\ddot{N}H_2$

  The only exception to the above rule is the methyl or alkyl group.
- **Theory of directive effects :** The resonance theory clearly explains why certain substituents are *ortho-para* directing, while others are *meta* directing.

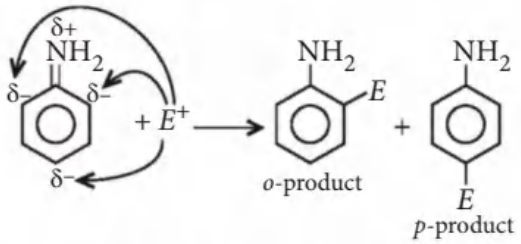

- ***ortho-para* Directing :** The non-bonding electron pair of the key atom of the substituent is delocalized on the ring by interaction with the π-system due to which *ortho* and *para* positions attain greater electron density and the electrophile (E^+) would naturally attack at these electron rich centres forming *ortho* and *para* isomers. *ortho-para* Directing groups activate the benzene ring towards electrophilic substitution while *meta* directing groups deactivate the benzene nucleus towards electrophilic substitution.

  –F, –Cl, –Br and –I (halogens) are exceptions to the above rule. These groups are *o*-, *p*- directing but deactivate the ring.

- ***meta*-Directing :** The substituent withdraws electrons from *ortho* and *para*-positions. Thus, *m*-position becomes a point of relatively high electron density and further substitution by electrophile occurs at *meta*-position.

  Any substituent or group which releases (donates) electrons into the ring (*i.e.*, *o*, *p*-directing) activates the benzene ring for further substitution. The substituent which withdraws electrons (*m*-directing) from the ring deactivates the benzene ring for further substitution.

  In case of halogen –*I* effect predominates resonance effect.

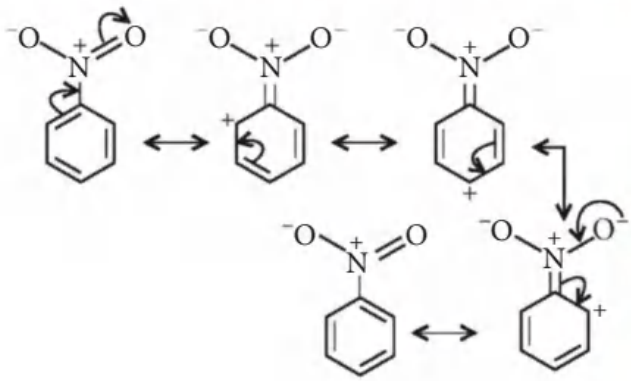

  $-NO_2$ group is *meta*-directing (electron withdrawing), its mechanism can be explained as

  All *meta*-directing groups have either a partial positive charge or a full positive charge on the atom directly attached to the ring.

Introduction of a Third Substituent into Benzene Ring

The position occupied by a third substituent group entering the benzene ring is mainly decided by the nature of the two groups already present on the benzene ring.

- When both groups are (*o*-, *p*-directing) then the directive influence of each group is in the following order :

  $O^- > NR_2, > NH_2 > OH > OMe >$
  $NHCOCH_3 > CH_3 > X$

  The new group enters *p*-position preferably with respect to more powerful group.

  In case the *p*-position is blocked, the third group enters the position *ortho* to the more powerful group.

- When both groups are *meta*-directing the third group is accomodated according to the following order :

  $Me_3N^+ > NO_2 > CN > SO_3H > CHO > COMe > COOH$

  The new substituent occupies *meta*-position with respect to the more powerful group.

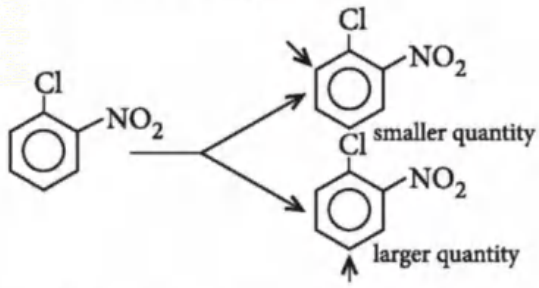

- When two groups exert different directive influence then *o*, *p*-directors take precedence.

- In case the influence of two groups reinforce each other, the third group is attached to one position, only.

Monthly Test Drive CLASS XI ANSWER KEY

1. (c)	**2.** (b)	**3.** (a)	**4.** (d)	**5.** (d)
6. (c)	**7.** (c)	**8.** (d)	**9.** (a)	**10.** (c)
11. (b)	**12.** (c)	**13.** (c)	**14.** (c)	**15.** (c)
16. (d)	**17.** (a)	**18.** (d)	**19.** (d)	**20.** (a,b,c)
21. (c,d)	**22.** (a,b,c,d)	**23.** (b,d)	**24.** (3)	**25.** (4)
26. (2)	**27.** (a)	**28.** (a)	**29.** (a)	**30.** (a)

MONTHLY TEST DRIVE

XII

This specially designed column enables students to self analyse their extent of understanding of specified chapters. Give yourself four marks for correct answer and deduct one mark for wrong answer. Self check table given at the end will help you to check your readiness.

Total Marks : 120 **Time Taken : 60 Min.**

NEET

Only One Option Correct Type

1.

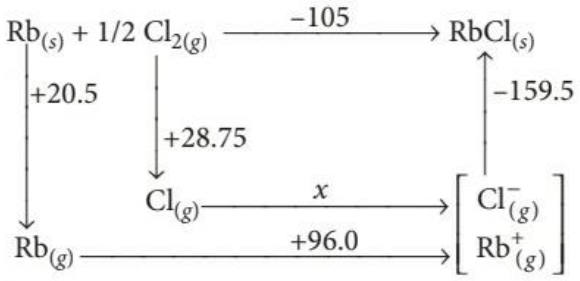

The Born Haber cycle for rubidium chloride (RbCl) is given below (the energies are in kcal/mol^{-1})

What is the electron affinity of chlorine?

(a) −105 kcal/mol (b) −90.75 kcal/mol
(c) 14.5 kcal/mol (d) 25.75 kcal/mol

2. Which of the following is correct?

(a) Duralumin : Al + Cu + Mg + Ag
(b) German silver : Cu + Zn + C
(c) Gun metal : Cu + Zn + Sn
(d) Solder : Pb + Al

3.

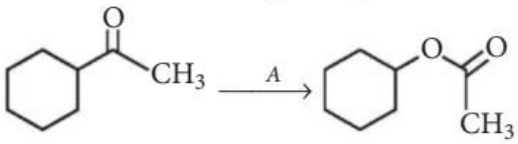

The most suitable reagent '*A*', for the reaction

is

(a) O_3
(b) H_2O_2
(c) NaOH-H_2O_2
(d) *m*-Cl–(C_6H_4COOOH)

4. An organic compound having molecular mass 60 is found to contain C = 20%, H = 6.67% and N= 46.67% while rest is oxygen. On heating, it gives NH_3 along with a solid residue. The solid residue gives violet colour with alkaline copper sulphate solution. The compound is

(a) CH_3CONH_2 (b) CH_3NCO
(c) $CH_3CH_2CONH_2$ (d) $(NH_2)_2CO$

5. The cubic unit cell of Al (molar mass = 27 g mol^{-1}) has an edge length of 405 pm and density 2.7 g cm^{-3}. The cubic unit cell is

(a) body centred (b) primitive
(c) edge centred (d) face centred.

6. A reaction was observed for 15 days and the percentage of the reactant remaining after the days indicated was recorded in the following table :

Time (days)	% Reactant remaining
0	100
2	50
4	39
6	25
8	21
10	18
12	15
14	12.5
15	10

Which one of the following best describes the order and half-life of the reaction?

	Reaction order	Half-life (days)
(a)	First	2
(b)	First	6
(c)	Second	2
(d)	Zero	6

7. The number of possible enantiomeric pairs that can be produced during mono-chlorination of 2-methylbutane is

(a) 3 (b) 4 (c) 1 (d) 2

8. The degree of dissociation (α) of a weak electrolyte, A_xB_y is related to van't Hoff factor (i) by the expression

(a) $\alpha = \frac{x+y-1}{i-1}$ (b) $\alpha = \frac{x+y+1}{i-1}$

(c) $\alpha = \frac{i-1}{(x+y-1)}$ (d) $\alpha = \frac{i-1}{x+y+1}$

9. The coagulation values in millimoles per litre of the electrolytes used for the coagulation of As_2S_3 are given below :

I. NaCl = 52

II. $BaCl_2$ = 0.69

III. $MgSO_4$ = 0.22

The cɒ rect order of their coagulating power is

(a) I > II > III (b) II > I > III

(c) III > II > I (d) III > I > II

10.

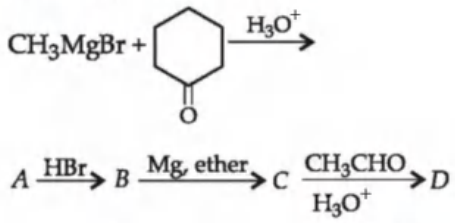

In the following sequence of the reactions, identify the final product D.

(a) 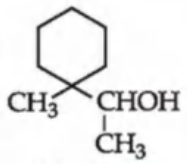

(b) 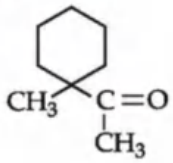

(c) 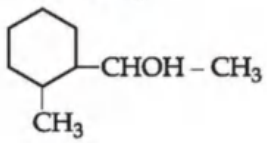

(d) 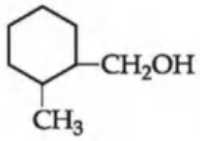

11. Pick out the incorrect statements from the following.

1. Glucose exists in two different crystalline forms, α-D-glucose and β-D-glucose.
2. α-D-glucose and β-D-glucose are anomers.
3. α-D-glucose and β-D-glucose are enantiomers.
4. Cellulose is a straight chain polysaccharide made of only β-D-glucose units.
5. Starch is a mixture of amylose and amylopectin, both contain unbranched chain of α-D-glucose units.

(a) 1 and 2 only (b) 2 and 3 only

(c) 3 and 4 only (d) 3 and 5 only

12.

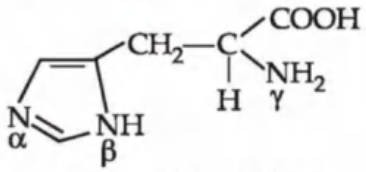

When the imidazole ring of histidine is protonated, the tendency of nitrogen to be protonated (proton migrates from –COOH) is in the order

(a) $\beta > \gamma > \alpha$ (b) $\gamma > \beta > \alpha$

(c) $\gamma > \alpha > \beta$ (d) $\beta > \alpha > \gamma$

Assertion & Reason Type

Directions : In the following questions, a statement of assertion is followed by a statement of reason. Mark the correct choice as :

(a) If both assertion and reason are true and reason is the correct explanation of assertion.

(b) If both assertion and reason are true but reason is not the correct explanation of assertion.

(c) If assertion is true but reason is false.

(d) If both assertion and reason are false.

13. **Assertion :** A mixture of 2-nitrophenol and 4-nitrophenol can be separated by steam distillation.

Reason : 2-Nitrophenol is intramolecularly H-bonded while 4-nitrophenol is intermolecularly H-bonded.

14. **Assertion :** Chloroform is stored in dark coloured bottles.

Reason : Chronic chloroform exposure may cause damage to liver and kidneys.

15. **Assertion :** Hydrometallurgy involves dissolving the ore in a suitable reagent followed by precipitation by a more electropositive metal.

Reason : Copper in bulk quantity is extracted by hydrometallurgy.

JEE MAIN / JEE ADVANCED

Only One Option Correct Type

16. 0.001 mol of cobalt complex having molecular formula represented by $Co(NH_3)_5(NO_3)(SO_4)$ was passed through a cation exchanger (RSO_3H) and the acid coming out of it, was titrated with 0.1 M NaOH solution. For complete neutralisation of acid coming out of cation exchanger, the volume of NaOH required was 20.00 mL. From the above data we can say that the complex can be represented as

(a) $[Co(NH_3)_5](NO_3)(SO_4)$
(b) $[Co(NH_3)_5SO_4]NO_3$
(c) $[Co(NH_3)_5NO_3]SO_4$
(d) none of the above.

17. What is the dominant intermolecular force or bond that must be overcome in converting liquid CH_3OH to a gas?

(a) Dipole-dipole interactions
(b) Covalent bonds
(c) London-dispersion forces
(d) Hydrogen bonding

18. Calculate the amount of ice that will separate out on cooling a solution containing 50 g of ethylene glycol in 200 g of water to –9.3°C.
(K_f for water = 1.86 K m^{-1})

(a) 161.29 g (b) 38.71 g
(c) 54.12 g (d) 77.42 g

19. The incorrect statements among the following are

I. NCl_5 does not exist while PCl_5 does.
II. Lead prefers to form tetravalent compounds.
III. The three C—O bonds are not equal in carbonate ion.
IV. Both O_2^+ and NO are paramagnetic.

(a) I, III and IV only (b) I and IV only
(c) II and III only (d) I and III only

More than One Options Correct Type

20. The carbon based reduction method is not used for extraction of

(a) Sn from SnO_2
(b) Fe from Fe_2O_3
(c) Al from Al_2O_3
(d) Mg from $MgCO_3.CaCO_3$

21. For the cell, $Tl|Tl^+$ (0.001 M)$||Cu^{2+}$(0.1 M)|Cu, E_{cell} at 25°C is 0.826 V. The EMF can be increased

(a) by increasing $[Tl^+]$
(b) by decreasing $[Tl^+]$
(c) by increasing $[Cu^{2+}]$
(d) by decreasing $[Cu^{2+}]$.

22. Which of the following reagents can be used to oxidise primary alcohols to aldehydes?

(a) CrO_3 in anhydrous medium
(b) $KMnO_4$ in acidic medium
(c) Pyridinium chlorochromate
(d) Heat in the presence of Cu at 573 K

23. In a hypothetical reaction $X \longrightarrow Y$, the activation energy for the forward and the backward reactions are 15 and 9 kJ mol^{-1} respectively. The potential energy of X is 10 kJ mol^{-1}. Then

(a) threshold energy of the reaction is 25 kJ
(b) the potential energy of Y is 16 kJ
(c) heat of reaction is 6 kJ
(d) the reaction is endothermic.

Numerical Value Type

24. The maximum covalency shown by Be is

25.

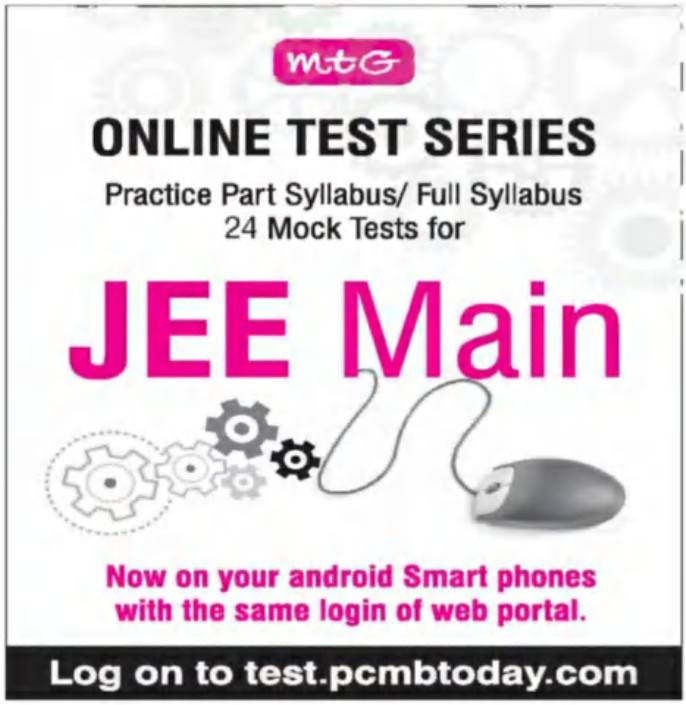

For the Mg- Ag cell, how many times the difference between the EMF of the cell and its standard EMF will change if concentration of Mg^{2+} ions is changed from 0.1 M to 0.01 M and that of Ag^+ ions is changed from 0.5 M to 0.25 M?

26. In a *fcc* lattice of X and Y, X atoms are present at the corners while Y atoms are present at the face centres. If one of the X atom from a corner is replaced by monovalent Z atom, then the formula of compound is given as X_aY_bZ. Here a is

Matrix Match Type

Understand carefully the following two reactions and answer the questions given below :

Reaction (i)

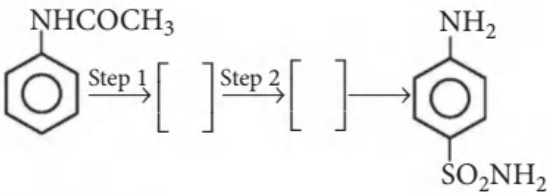

Reaction (ii)

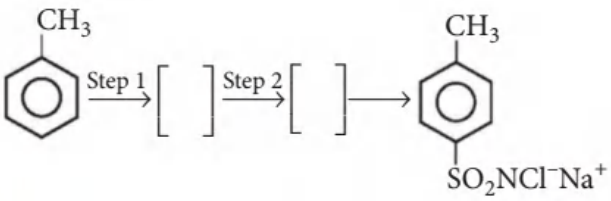

27. Which of the steps is common in the two reactions?
(a) 1st step
(b) 2nd step
(c) Both the steps
(d) None of the steps

28. Which of the final products are medicinally important?
(a) Product from reaction (i)
(b) Product from reaction (ii)
(c) Product from both reactions
(d) None of the above

29. Match the compounds given in Column I with their shapes in Column II.

	Column I		Column II
(A)	XeO_3	(P)	Trigonal pyramidal
(B)	$XeOF_4$	(Q)	Linear
(C)	BO_3^{3-}	(R)	Square pyramidal
(D)	$I_3^-{}_{(aq)}$	(S)	Trigonal planar

	A	B	C	D
(a)	P	Q	R	S
(b)	S	P	Q	R
(c)	P	R	S	Q
(d)	P	S	R	Q

30. Match the reactions given in Column I with the steps involved in mechanism in Column II.

	Column I		Column II
(A)	Benzaldehyde reacts with methanal in presence of NaOH to give benzyl alcohol and sodium methanoate.	(P)	Acidic nature of α-hydrogens
(B)	Propanone reacts with $Ba(OH)_2$ to form 4-hydroxy-4-methylpentan-2-one.	(Q)	Hydride transfer
(C)	Iodoform is produced when butanone is treated with NaOI.	(R)	Halogenation
(D)	Carboxylic acids containing α-hydrogen(s) on treatment with Br_2 in presence of red P give α-haloacids.	(S)	Nucleophilic addition

	A	B	C	D
(a)	Q, R	P, Q	R, S	P, R
(b)	Q, S	P, S	P, R, S	P, R
(c)	Q, S	P, R, S	P, R	P, S
(d)	P, Q	Q, R	R, S	P, S

Keys are published in this issue. Search now! ☺

SELF CHECK

No. of questions attempted .....
No. of questions correct .....
Marks scored in percentage .....

Check your score! If your score is

> 90%	EXCELLENT WORK !	You are well prepared to take the challenge of final exam.
90-75%	GOOD WORK !	You can score good in the final exam.
74-60%	SATISFACTORY !	You need to score more next time.
< 60%	NOT SATISFACTORY!	Revise thoroughly and strengthen your concepts.

NCERT CORNER

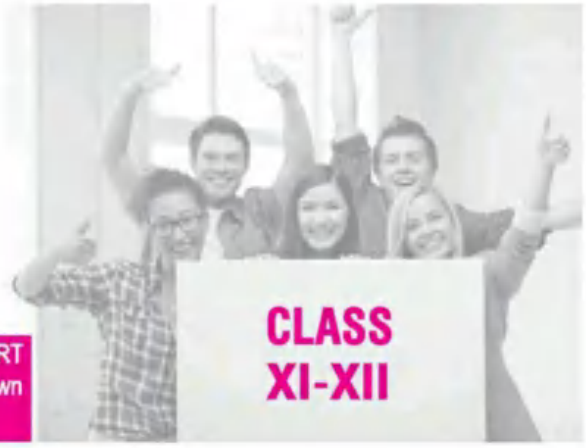

The questions given in this column have been prepared strictly on the basis of NCERT Chemistry. Papers of JEE(Main & Advanced) / NEET / AIIMS / JIPMER are drawn heavily from NCERT books. Practice Hard! All the best!!

1. Common salt obtained from sea-water contains 95% NaCl by mass. The approximate number of molecules present in 10.0 g of the salt is :
(a) 10^{21} (b) 10^{22} (c) 10^{23} (d) 10^{24}

2. Which one of the following statements is not true regarding (+) lactose?
(a) (+)-Lactose, $C_{12}H_{22}O_{11}$ contains 8 –OH groups.
(b) On hydrolysis (+)-lactose gives equal amount of *D*(+)-glucose and *D*(+)-galactose.
(c) (+)-Lactose is a β-glycoside formed by the union of a molecule of *D*(+)-glucose and a molecule of *D*(+)-galactose.
(d) (+)-Lactose is a reducing sugar and does not exhibit mutarotation.

3. A colourless solid (*X*) on heating evolved CO_2 and also gave a white residue, soluble in water. Residue also gave CO_2 when treated with dilute acid. (*X*) is
(a) Li_2CO_3 (b) $CaCO_3$
(c) $Ca(HCO_3)_2$ (d) $NaHCO_3$

4.

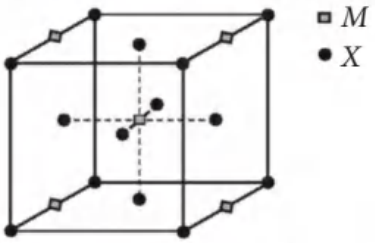

A compound M_pX_q has cubic close packing (*ccp*) arrangement of *X*. Its unit cell structure is shown below. The empirical formula of the compound is

(a) *MX* (b) MX_2 (c) M_2X (d) M_5X_{14}

5. The orbital diagram in which Aufbau principle is violated is
(a) 2s [↑↓] 2p [↑↓][↑][ ]
(b) 2s [↑↓] 2p [↑][↑][↑]
(c) 2s [↑] 2p [↑↓][↑][↑]
(d) 2s [↑↓] 2p [↑↓][↑↓][↑]

6. On addition of small amount of $KMnO_4$ to concentrated H_2SO_4, a green oily compound is obtained which is highly explosive in nature. Identify the compound from the following.
(a) Mn_2O_7 (b) MnO_2
(c) $MnSO_4$ (d) Mn_2O_3

7. The IUPAC name of the compound,

$$CH_3-\underset{}{\overset{CH_3}{\overset{|}{C}}}H-\overset{CH_3}{\overset{|}{C}}H-CH(CH_2CH_2CH_2CH_3)_2 \text{ is}$$

(a) 1,1-dibutyl-2, 3-dimethylbutane
(b) 2, 4, 4-dibutyl-3, 3-dimethylbutane
(c) 5-(1, 2-dimethylpropyl)nonane
(d) 4-butyl-2, 3-dimethyloctane.

8. On the basis of informations given below mark the correct option :
I. In bromoethane and chloroethane mixture, intermolecular interactions of *A–A* and *B–B* types are nearly same as *A–B* type interactions.
II. In ethanol and acetone mixture, *A–A* or *B–B* types intermolecular interactions are stronger than *A–B* type interactions.
III. In chloroform and acetone mixture, *A–A* or *B–B* types intermolecular interactions are weaker than *A–B* type interactions.
(a) Solutions (II) and (III) will follow Raoult's law.
(b) Solution (I) will follow Raoult's law.
(c) Solution (II) will show negative deviation from Raoult's law.
(d) Solution (III) will show positive deviation from Raoult's law.

9. Following reaction occurs at 25°C,

$$\underset{1\times10^{-5}\text{ atm}}{2NO_{(g)}} + \underset{1\times10^{-2}\text{ atm}}{Cl_{2(g)}} \rightleftharpoons \underset{1\times10^{-2}\text{ atm}}{2NOCl_{(g)}}$$

ΔG° for the following reaction is
(a) – 45.65 kJ (b) – 28.53 kJ
(c) – 22.82 kJ (d) – 57.06 kJ

10. Treatment of acetaldehyde with ethyl magnesium bromide and subsequent hydrolysis gives
(a) 1-butanol (b) 2-butanol
(c) 1-propanol (d) *tert*-butanol.

11. The lowest first ionisation enthalpy would be associated with which of the following configurations?
(a) $1s^2\,2s^2\,2p^6\,3s^1$ (b) $1s^2\,2s^2\,2p^5$
(c) $1s^2\,2s^2\,2p^6$ (d) $1s^2\,2s^2\,2p^6\,3s^2\,3p^2$

12. What kind of isomerism exists between $[Cr(H_2O)_6]Cl_3$ (violet) and $[Cr(H_2O)_5Cl]Cl_2{\cdot}H_2O$ (greyish-green)?
(a) Linkage isomerism (b) Solvate isomerism
(c) Ionisation isomerism
(d) Coordination isomerism

13. An organic compound weighing 0.15 g gave on Carius estimation, 0.12 g of AgBr. The percentage of Br in the compound will be close to
(At. mass of Ag = 108, Br = 80)
(a) 46.02% (b) 34.04% (c) 3.41% (d) 4.60%

14. Which of the following is the best leaving group (weakest conjugate base)?
(a) 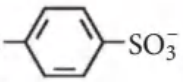 (b) 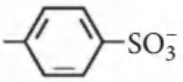
(c) $\bar{C}H_3$ (d) OH^-

15. What is the minimum volume of water required to dissolve 1 g of calcium sulphate at 298 K?
(Given : For calcium sulphate, $K_{sp} = 9.1 \times 10^{-6}$)
(a) 3.02 L (b) 2.00 L
(c) 2.56 L (d) 2.43 L

16. Small quantities of solution of compounds *TX*, *TY* and *TZ* are put into separate test tubes containing *X*, *Y* and *Z* solutions. *TX* does not react with any of these. *TY* reacts with both *X* and *Z*. *TZ* reacts with *X*. The decreasing order of oxidation of the anions X^-, Y^-, Z^- is
(a) $Y^- > Z^- > X^-$ (b) $Z^- > X^- > Y^-$
(c) $Y^- > X^- > Z^-$ (d) $X^- > Z^- > Y^-$

17. Which of the following statements are correct about CO_3^{2-}?
I. The hybridisation of central atom is sp^3.
II. Its resonance structures have one C—O single bond and two C═O double bonds.
III. The average formal charge on each oxygen atom is 0.67 units.
IV. All C—O bond lengths are equal.
(a) I and II only (b) I and III only
(c) III and IV only (d) II and IV only

18. Which of the following statements is not correct?
(a) $La(OH)_2$ is less basic than $Lu(OH)_3$.
(b) In lanthanide series, ionic radius of Ln^{3+} ions decreases.
(c) La is actually an element of transition series rather than lanthanoid series.
(d) Atomic radii of Zr and Hf are same because of lanthanoid contraction.

19. A narrow spectrum antibiotic is active against
(a) either gram positive or gram negative bacteria
(b) gram negative bacteria only
(c) single organism or one disease
(d) both gram positive and gram negative bacteria.

20.

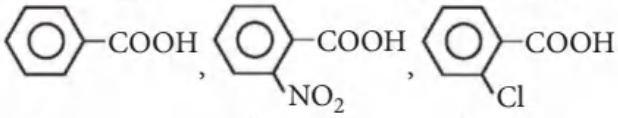

Increasing order of dissociation constant (K_a) of

I II III
is
(a) I < II < III (b) III < II < I
(c) I < III < II (d) II < III < I

21. From the molecular orbital theory, one can show that the bond order in F_2 molecule is
(a) 2 (b) 1 (c) 3 (d) 4

22.

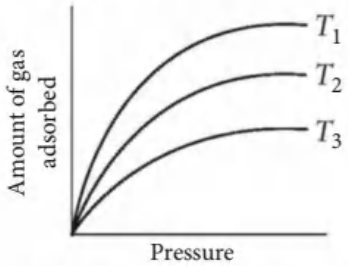

The variation of amount of gas adsorbed per gram of adsorbent with pressure at different temperatures is given in the figure below :

Which of the following is the correct relation?
(a) $T_1 > T_2 > T_3$ (b) $T_2 > T_1 > T_3$
(c) $T_3 > T_2 > T_1$ (d) $T_1 = T_2 = T_3$

23. The correct decreasing order of basic strength of the following species is
H_2O, NH_3, OH^-, NH_2^-
(a) $NH_2^- > OH^- > NH_3 > H_2O$
(b) $OH^- > NH_2^- > H_2O > NH_3$
(c) $NH_3 > H_2O > NH_2^- > OH^-$
(d) $H_2O > NH_3 > OH^- > NH_2^-$

24. The reaction of toluene with Cl_2 in presence of $FeCl_3$ gives *X* and reaction in presence of light gives *Y*. Thus, *X* and *Y* are

(a) X = benzyl chloride, Y = m-chlorotoluene
(b) X = benzal chloride, Y = o-chlorotoluene
(c) X = m-chlorotoluene, Y = p-chlorotoluene
(d) X = o- and p-chlorotoluene, Y = trichloromethylbenzene

25. The volume of oxygen liberated at NTP from 10 mL of 20 volume H_2O_2 is
(a) 250 mL (b) 300 mL
(c) 150 mL (d) 200 mL

26. In the equation,
$$4M + 8CN^- + 2H_2O \xrightarrow{X} 4[M(CN)_2]^- + 4OH^-,$$
the metal M and reactant X are respectively
(a) copper, air (b) iron, air
(c) gold, oxygen (d) zinc, oxygen.

27. In the following reaction,
$$C_2H_5OC_2H_5 + [H] \xrightarrow{\text{Red P/HI}} 2X + H_2O$$
X is
(a) ethane (b) ethylene
(c) butane (d) propane.

28. The standard electrode potential for the half-cell reactions are
$$Zn^{2+} + 2e^- \longrightarrow Zn; \quad E^\circ = -0.76 \text{ V}$$
$$Fe^{2+} + 2e^- \longrightarrow Fe; \quad E^\circ = -0.44 \text{ V}$$
The standard e.m.f. of the cell reaction,
$$Fe^{2+} + Zn \longrightarrow Zn^{2+} + Fe \text{ is}$$
(a) –1.20 V (b) +1.20 V
(c) +0.32 V (d) –0.32 V

29. What is the correct order of reactivity of alcohols in the following reaction?
$$R\text{—}OH + HCl \xrightarrow{ZnCl_2} R\text{—}Cl + H_2O$$
(a) 1° > 2° > 3° (b) 1° < 2° > 3°
(c) 3° > 2° > 1° (d) 3° > 1° > 2°

30.

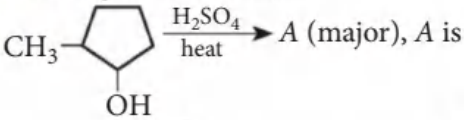

For the given reaction,

A (major), A is
(a) 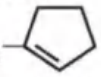
(b) 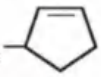
(c) 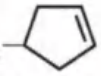
(d) 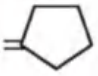

31. A student forgot to add the reaction mixture to the round bottom flask at 27°C but instead he placed the flask on the flame. After a lapse of time, he realized his mistake, and using a pyrometer he found the temperature of the flask was 477°C. What fraction of air would have been expelled out?
(a) 60% (b) 30% (c) 100% (d) 75%

32. Molar conductivities (Λ_m°) at infinite dilution of NaCl, HCl and CH_3COONa are 126.4, 425.9 and 91.0 S cm^2 mol^{-1} respectively. Λ_m° for CH_3COOH will be
(a) 390.5 S cm^2 mol^{-1} (b) 425.5 S cm^2 mol^{-1}
(c) 180.5 S cm^2 mol^{-1} (d) 290.8 S cm^2 mol^{-1}

33. Which one of the following statements is not true?
(a) pH of drinking water should be between 5.5 – 9.5.
(b) Concentration of D.O. below 6 ppm is good for the growth of fish.
(c) Clean water should have a B.O.D. value of less than 5 ppm.
(d) Oxides of S, N and C are the most widespread air pollutants.

34. In vulcanisation of rubber,
(a) sulphur reacts to form a new compound
(b) sulphur cross-links are introduced
(c) sulphur forms a very thin protective layer over rubber
(d) all statements are correct.

35. What is the correct order of decreasing stability of the following cations?
I. $CH_3 — \overset{+}{C}H — CH_3$
II. $CH_3 — \overset{+}{C}H — OCH_3$
III. $CH_3 — \overset{+}{C}H — CH_2 — OCH_3$
(a) II > I > III (b) II > III > I
(c) III > I > II (d) I > II > III

36. [AgI]/I$^-$ colloidal sol can be coagulated by the addition of a suitable cation. The number of moles of $AgNO_3$, $Pb(NO_3)_2$ and $Fe(NO_3)_3$ respectively required to caugalate 1 mol of [AgI]/I$^-$ is
(a) 1, 1, 1 (b) 1, 2, 3
(c) 1, $\frac{1}{2}$, $\frac{1}{3}$ (d) 6, 3, 2

37. Water softening by Clark's process uses
(a) calcium bicarbonate (b) sodium bicarbonate
(c) potash alum (d) calcium hydroxide.

38. Saponification of an ester (A) followed by neutralisation gives a compound (B), which gives violet colouration with $FeCl_3$. The ester (A) is
(a) ethyl salicylate (b) ethyl acetate
(c) ethyl benzoate (d) diethyl phthalate.

39. A solution having volume 'V' at temperature 'T' and pressure 'P' is mixed with other solution with same volume 'V', temperature 'T' and pressure 'P'. The resulting solution after mixing both solutions

has volume 'V', temperature 'T' and pressure

(a) $2P$ (b) $4P$ (c) $P/2$ (d) P

40.

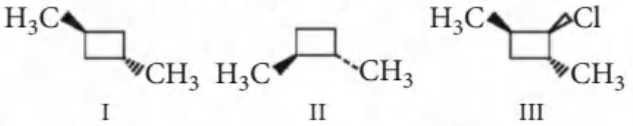

Which of the following compounds are chiral?

I II III

(a) Only I and II (b) Only II and III

(c) Only I and III (d) Only III

41. Oxidation states of P in $H_4P_2O_5$, $H_4P_2O_6$ and $H_4P_2O_7$ respectively are

(a) +3, +5, +4 (b) +5, +3, +4

(c) +5, +4, +3 (d) +3, +4, +5

42. $C_3H_6Cl_2$ on reaction with NaOH forms C_3H_6O, which gives yellow precipitate on heating with NaOH and I_2. Thus, $C_3H_6Cl_2$ is

(a) 1,1-dichloropropane (b) 1,2-dichloropropane

(c) 2,2-dichloropropane (d) 1,3-dichloropropane.

43. For the reactions,

$N_{2(g)} + O_{2(g)} \rightleftharpoons 2NO_{(g)}, 2NO_{(g)} + O_{2(g)} \rightleftharpoons 2NO_{2(g)}$

the equilibrium constants are K_1 and K_2 respectively. What is K for the reaction,

$NO_{2(g)} \rightleftharpoons \frac{1}{2}N_{2(g)} + O_{2(g)}$?

(a) $\frac{1}{2K_1K_2}$ (b) $\frac{1}{4K_1K_2}$

(c) $\left[\frac{1}{K_1K_2}\right]^{1/2}$ (d) $\frac{1}{K_1K_2}$

44. Which of the following is the incorrect statement?

(a) All halogens form oxyacids.

(b) All halogens show –1, +1, +3, +5, +7 oxidation states.

(c) Hydrofluoric acid forms KHF_2 and K_2F_2 and attacks glass.

(d) Oxidising power is in order $F_2 > Cl_2 > Br_2 > I_2$.

45. The formation of the oxide ion, $O^{2-}_{(g)}$, from oxygen atom requires first an exothermic and then an endothermic step as shown below :

$O_{(g)} + e^- \longrightarrow O^-_{(g)}; \Delta H = -141 \text{ kJ mol}^{-1}$

$O^-_{(g)} + e^- \longrightarrow O^{2-}_{(g)}; \Delta H = +780 \text{ kJ mol}^{-1}$

Thus, process of formation of O^{2-} in gas phase is unfavourable even though O^{2-} is isoelectronic with neon. It is due to the fact that

(a) oxygen is more electronegative

(b) addition of electron in oxygen results in larger size of the ion

(c) electron repulsion outweighs the stability gained by achieving noble gas configuration

(d) O^- ion has comparatively smaller size than oxygen atom.

46. Titanium shows magnetic moment of 1.73 B.M. in its compound. What is the oxidation number of Ti in the compound?

(a) +1 (b) +4 (c) +3 (d) +2

47. Heat of formation of acetylene is x J mol^{-1} and that of ethylene is y J mol^{-1}. What is the heat of hydrogenation of acetylene?

(a) $(x - y)$ J mol^{-1} (b) $(x - 2y)$ J mol^{-1}

(c) $(y - 2x)$ J mol^{-1} (d) $(y - x)$ J mol^{-1}

48. Pure benzene freezes at 5.42 °C. A solution of 0.223 g of phenylacetic acid ($C_6H_5CH_2COOH$) in 4.4 g of benzene (K_f = 5.12 K kg mol^{-1}) freezes at 4.47 °C. From this observation, one can conclude that

(a) phenylacetic acid exists as such in benzene

(b) phenylacetic acid undergoes partial ionisation in benzene

(c) phenylacetic acid undergoes complete ionisation in benzene

(d) phenylacetic acid dimerises in benzene.

49. If the photon of the wavelength 150 pm strikes an atom and one of its inner bound electron is ejected out with a velocity of 1.5×10^7 m s^{-1}, calculate the energy with which it is bound to the nucleus.

(a) 6.26×10^{-3} eV (b) 12.25×10^{-3} eV

(c) 7.63×10^3 eV (d) 9.11×10^3 eV

50.

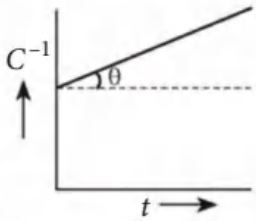

For a certain reaction, $nA \longrightarrow$ Products, a plot of C^{-1} (where C represents molar concentration of A) *vs* time t is as shown in the figure. Which of the following is not correct?

(a) Rate = $k[A]^2$

(b) Slope, tan θ = Rate constant, k

(c) Intercept on C^{-1} axis = $1/C_0$

(d) Units of rate constant = L^2 mol^{-2} s^{-1}

SOLUTIONS

1. **(c) :** 10 g of the salt will contain = 9.5 g NaCl

1 mole, *i.e.*, 58.5 g of NaCl contains 6.023×10^{23} molecules of NaCl

∴ 9.5 g of NaCl will contain

$$\frac{6.023 \times 10^{23}}{58.5} \times 9.5 \simeq 10^{23} \text{ molecules of NaCl}$$

2. **(d):** (+)-Lactose is a reducing sugar and shows mutarotation.

3. (d): (a) $Li_2CO_3 \xrightarrow{\Delta} \underset{\text{(Soluble in water)}}{Li_2O} + CO_2$

$Li_2O + 2HCl \xrightarrow{\text{(dil.)}} 2LiCl + H_2O$

(b) $CaCO_3 \xrightarrow{\Delta} CaO + CO_2\uparrow$

$CaO + H_2O \longrightarrow Ca(OH)_2$

$CaO + 2HCl \longrightarrow CaCl_2 + H_2O$

(c) $Ca(HCO_3)_2 \xrightarrow{\Delta} \underset{\text{(insoluble in } H_2O)}{CaCO_3\downarrow} + H_2O + CO_2\uparrow$

(d) $\underset{X}{2NaHCO_3} \xrightarrow{\Delta} \underset{\text{white residue (soluble in water)}}{Na_2CO_3} + H_2O + CO_2\uparrow$

$Na_2CO_3 + 2HCl \rightleftharpoons 2NaCl + H_2O + CO_2\uparrow$

4. (b): No. of M atoms $= \underset{\text{(edge centres)}}{4 \times \frac{1}{4}} + \underset{\text{(body centre)}}{1} = 2$

No. of X atoms $= \underset{\text{(corners)}}{8 \times \frac{1}{8}} + \underset{\text{(face-centres)}}{6 \times \frac{1}{2}} = 4$

Ratio of $M : X = 2 : 4 = 1 : 2$

or $p : q = 1 : 2$

$\therefore$ Empirical formula $= MX_2$

5. (c)

6. (a): $2KMnO_4 + \underset{\text{(Conc.)}}{2H_2SO_4} \longrightarrow \underset{\text{(Explosive)}}{Mn_2O_7} + 2KHSO_4 + H_2O$

7. (c):

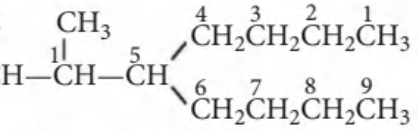

5-(1, 2-Dimethylpropyl)nonane

8. (b)

9. (a): $2NO_{(g)} + Cl_{2(g)} \rightleftharpoons 2NOCl_{(g)}$

$$K_p = \frac{p^2_{NOCl}}{p^2_{NO} \times p_{Cl_2}} = \frac{(1\times10^{-2})^2}{(1\times10^{-5})^2 \times 1\times10^{-2}}$$

$\Rightarrow K_p = 1 \times 10^8$

$\Delta G^\circ = -2.303\, RT \log K_p$

$= -2.303 \times 8.314 \times 10^{-3} \times 298 \log 10^8$ kJ

$= -45.65$ kJ

10. (b):

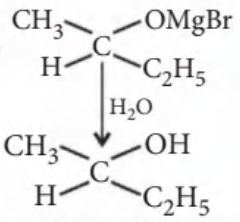

2-Butanol

11. (a): The element which has only one electron in 3*s*-subshell has the lowest *I.E* (among the given configurations).

12. (b)

13. (b): Percentage of bromine in the compound

$$= \frac{80}{188} \times \frac{\text{Mass of AgBr formed}}{\text{Mass of substance taken}} \times 100$$

$$= \frac{80}{188} \times \frac{0.12}{0.15} \times 100 = 34.04\%$$

14.

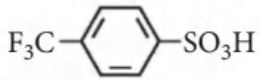

(a): If acid is strongest, its conjugate base is the weakest and is the best leaving group and the strongest acid among the given examples is

Thus, 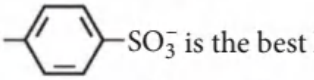 is the best leaving group.

15. (d): $CaSO_{4(s)} \rightleftharpoons Ca^{2+}_{(aq)} + SO^{2-}_{4(aq)}$

If s is the solubility of $CaSO_4$ in mol L^{-1}, then

$K_{sp} = [Ca^{2+}] \times [SO_4^{2-}] = s^2$

or, $s = \sqrt{K_{sp}} = \sqrt{9.1\times10^{-6}} = 3.02 \times 10^{-3}$ mol L^{-1}

$= 3.02 \times 10^{-3} \times 136 = 0.411$ g L^{-1}

($\because$ Molar mass of $CaSO_4 = 136$ g mol^{-1})

Thus, for dissolving 0.411 g of $CaSO_4$, water required = 1 L

$\therefore$ For dissolving 1 g of $CaSO_4$, water required

$= \frac{1}{0.411}$ L $= 2.43$ L

16. (a): *TX* does not react with any solution. This means that X^- ions are least easily oxidised.

TY reacts with both *X* and *Z*. This means Y^- is oxidized by both *X* and *Z*.

TZ reacts with *X* only. This means Z^- ions are less easily oxidised than Y^- ions. Thus, decreasing order of oxidation of anions X^-, Y^-, Z^- will be, $Y^- > Z^- > X^-$

17. (c):

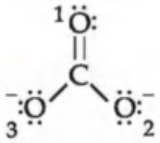

Formal charge $= V - (N + B/2)$

Where, V = Number of valence electrons

N = Number of non-bonding valence electrons

B = Number of electrons in covalent bonds with other atoms.

Formal charge on O atom (1) : $6 - 4 - \frac{1}{2} \times 4 = 0$

Formal charge on O atom (2) : $6 - 6 - \frac{1}{2} \times 2 = -1$

Formal charge on O atom (3) : $6 - 6 - \frac{1}{2} \times 2 = -1$

Average formal charge on each oxygen atom

$$= \frac{-1+(-1)+0}{3} = -0.67$$

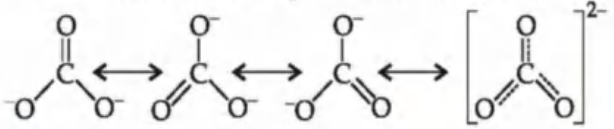

All C — O bonds are equal due to resonance.

Central atom is sp^2 hybridised.

18. (a) **19. (a)** **20. (c)**

21. (b): According to M.O.T., electronic configuration of F_2 : $\sigma 1s^2, \sigma^* 1s^2, \sigma 2s^2, \sigma^* 2s^2, \sigma 2p_z^2,$

$$\pi 2p_x^2 = \pi 2p_y^2, \pi^* 2p_x^2 = \pi^* 2p_y^2$$

Bond order $= \frac{1}{2}[N_b - N_a] = \frac{1}{2}[10 - 8] = 1$

22. (c) : Rate of adsorption decreases with increase in temperature because adsorption is an exothermic process.

23. (a) : Due to higher electronegativity of O than N atom, O–H bond is more polar than N – H bond. Hence, O – H is more acidic in nature than N – H bond. Now, NH_2^- and OH^- have negative charge due to which they are more basic than NH_3 and H_2O. Thus, the decreasing order strength is : $NH_2^- > OH^- > NH_3 > H_2O$.

24. (d):

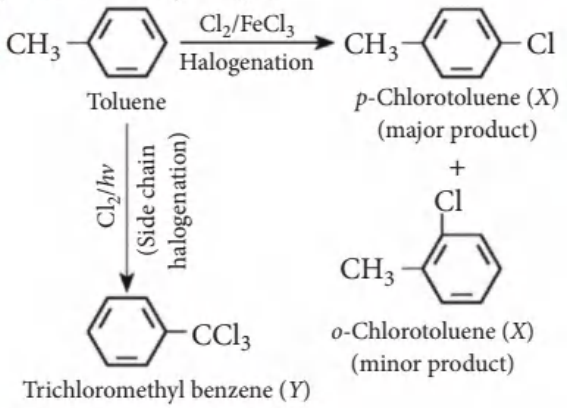

25. (d): "20 volume" H_2O_2 means,

1 mL H_2O_2 gives = 20 mL O_2 at NTP

thus, 10 mL of 20 volume H_2O_2 will give = 200 mL O_2 at NTP

26. (c) : *M* is gold (Au) and the reaction represents extraction of Au by MacArthur-Forrest cyanide process.

$$4Au + 8CN^- + 2H_2O + O_2 \longrightarrow 4[Au(CN)_2]^- + 4OH^-$$

27. (a) : $C_2H_5OC_2H_5 \xrightarrow[\text{Cleavage of ethers}]{\text{Red P/HI}} 2C_2H_5I$

$$\xrightarrow[\text{Reduction}]{\text{Red P/HI}} \underset{\text{Ethane}}{2C_2H_6}$$

28. (c) : Given cell reaction is :

$$Zn + Fe^{2+} \longrightarrow Zn^{2+} + Fe$$

In the above reaction, Zn is being oxidised and Fe^{2+} is being reduced, thus the cell can be represented as,

$$Zn|Zn^{2+}||Fe^{2+}|Fe$$

$$E^\circ_{cell} = E^\circ_{Right} - E^\circ_{Left} = E^\circ_{Fe^{2+}/Fe} - E^\circ_{Zn^{2+}/Zn}$$

$$= (-0.44) - (-0.76) = 0.76 - 0.44 = +0.32 \text{ V}$$

29. (c) : The given reaction is nucleophilic substitution reaction and it proceeds with the formation of carbocation.

30. (a) : Substituted alkene is more stable.

31. (a) : Suppose the number of moles of gas present at 27°C in flask of volume *V* at pressure *P* is n_1, then assuming ideal gas behaviour,

$$PV = n_1 R \times 300 \quad ...(1)$$

suppose n_2 = number of moles at 477°C, then

$$PV = n_2 R \times 750 \quad ...(2)$$

From equations (1) and (2), we get

$$n_2 = \frac{300}{750} \times n_1 = 0.4\, n_1$$

∴ % of air expelled out = (1 – 0.4) × 100 = 60%

32. (a) : $\Lambda^\circ_{mCH_3COOH} = \Lambda^\circ_{mCH_3COONa} + \Lambda^\circ_{mHCl} - \Lambda^\circ_{mNaCl}$

$$= 91.0 + 425.9 - 126.4 = 390.5 \text{ S cm}^2 \text{ mol}^{-1}$$

33. (b): Concentration of D.O. below 6 ppm is not good for the growth of fish. Fishes die in water, bodies polluted by sewage due to decrease in D.O. concentration below 6 ppm.

34. (b)

35. (a) :

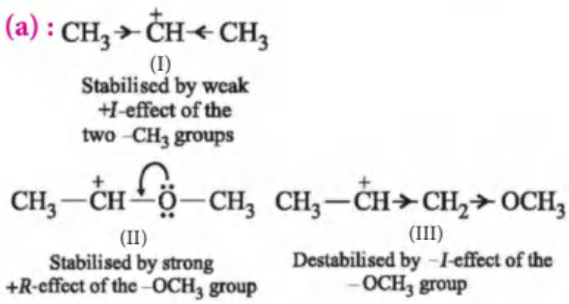

Thus, the stability of carbocations decreases in the order : II > I > III.

36. (c) **37. (d)**

38.

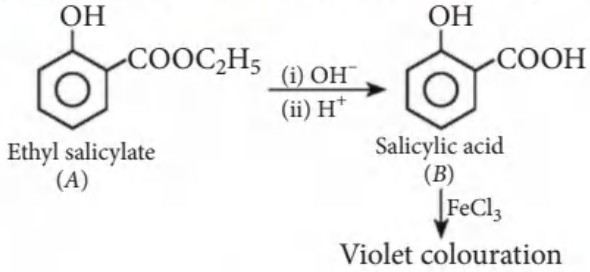

(a) : Hydrolysis product (*B*) of ester gives violet colour with $FeCl_3$, thus *B* is a phenolic compound.

39. (d): Total volume = $V_1 + V_2$

Let the total pressure be P and partial pressures will be p_1' and p_2' respectively in the resultant solution.

Applying Boyle's law,

$p_1'(V_1 + V_2) = p_1V_1$ ...(i)

$p_2'(V_1 + V_2) = p_2V_2$ ...(ii)

By adding (i) and (ii), we get,

$$p_1' + p_2' = \frac{p_1V_1}{V_1+V_2} + \frac{p_2V_2}{V_1+V_2} = \frac{p_1V_1 + p_2V_2}{V_1+V_2}$$

$p_1 = p_2 = P$ and $V_1 = V_2 = V$

So, $p_1' + p_2' = P$

40. (b):

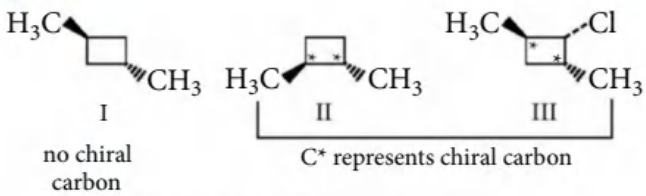

Thus, II and III are chiral compounds.

41. (d): $H_4P_2O_5 : 4 + 2x - 10 = 0 \Rightarrow x = +3$

$H_4P_2O_6 : 4 + 2x - 12 = 0 \Rightarrow x = +4$

$H_4P_2O_7 : 4 + 2x - 14 = 0 \Rightarrow x = +5$

42. (c): C_3H_6O gives yellow ppt. on heating with I_2/NaOH (iodoform test) thus, it has $-\overset{O}{\overset{\|}{C}}CH_3$ group.

$-\overset{O}{\overset{\|}{C}}-$ group is formed due to hydrolysis of $-\overset{Cl}{\underset{Cl}{\overset{|}{\underset{|}{C}}}}-$ group.

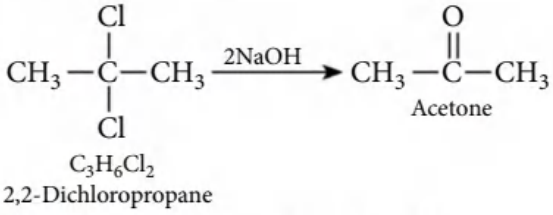

Thus, $C_3H_6Cl_2$ is

43. (c): $N_{2(g)} + O_{2(g)} \rightleftharpoons 2NO_{(g)}$; K_1

$2NO_{(g)} + O_{2(g)} \rightleftharpoons 2NO_{2(g)}$; K_2

$NO_{2(g)} \rightleftharpoons \frac{1}{2}N_{2(g)} + O_{2(g)}$; K

$$K_1 = \frac{[NO]^2}{[N_2][O_2]};\ K_2 = \frac{[NO_2]^2}{[NO]^2[O_2]}$$

$$K = \frac{[N_2]^{1/2}[O_2]}{[NO_2]} = \sqrt{\frac{[N_2][O_2]}{[NO]^2} \times \frac{[NO]^2[O_2]}{[NO_2]^2}}$$

$$K = \sqrt{\frac{1}{K_1K_2}}$$

44. (b): Fluorine shows only –1 and +1 oxidation states.

45. (c)

46. (c): μ_{eff} value of 1.73 B.M. corresponds to one unpaired electron.

Electronic configuration of Ti = [Ar] $3d^2\ 4s^2$

Electronic configuration of Ti^{3+} = [Ar] $3d^1$

47. (d): $CH \equiv CH + H_2 \longrightarrow CH_2 = CH_2$; $\Delta H = ?$

$\Delta H = \Delta H_{f(CH_2=CH_2)} - \Delta H_{f(CH\equiv CH)} - \Delta H_{f(H_2)}$

$= y - x - 0 = (y - x)$ J mol^{-1}

48. (d): $\Delta T_f = T_f^\circ - T_f = 5.42 - 4.47 = 0.95°C$

Molality of solvent, $m = \frac{0.223}{136} \times \frac{1000}{4.4} = 0.373$ m

(Molar mass of phenylacetic acid = 136 g/mol)

$\Delta T_f = i.\ K_f\ m$

$$i = \frac{\Delta T_f}{K_f m} = \frac{0.95}{5.12 \times 0.373} = 0.497 \simeq 0.5$$

It means phenylacetic acid undergoes dimerisation in benzene.

49. (c): Photon of wavelength = 150 pm = 150×10^{-12} m

Energy of photon (E) = $\frac{hc}{\lambda}$

$$= \frac{6.626 \times 10^{-34} \times 3 \times 10^8}{150 \times 10^{-12}} = 0.1325 \times 10^{-14}\ J$$

$$= 13.25 \times 10^{-16}\ J$$

$K.E.$ of the ejected electron = $\frac{1}{2}mv^2$

$$= \frac{1}{2} \times 9.11 \times 10^{-31} \times (1.5 \times 10^7)^2 = 1.025 \times 10^{-16}\ J$$

Energy with which the electron is bound to the nucleus

$= (13.25 \times 10^{-16} - 1.025 \times 10^{-16})$ J $= 12.225 \times 10^{-16}$ J

$$= \frac{12.225 \times 10^{-16}}{1.602 \times 10^{-19}} \simeq 7.63 \times 10^3\ eV$$

[$\because 1.602 \times 10^{-19}$ J = 1 eV]

50. (d): For 2nd order reaction,

$$k = \frac{1}{t}\left\{\frac{1}{[A]} - \frac{1}{[A]_0}\right\} \quad \text{or} \quad \frac{1}{[A]} = kt + \frac{1}{[A]_0}$$

Hence, plot of $1/[A]$ *vs* t is linear with slope = k and intercept = $1/[A]_0$. Therefore, (a), (b), (c) are correct. Units of k for 2nd order reaction = L mol^{-1} s^{-1}.

EXAM PREP

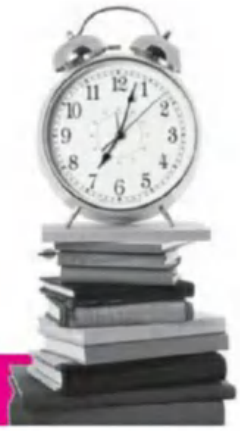

Useful for Medical/Engg. Entrance Exams

1. Choose the correct match from the following.
(a) Emulsion-smoke (b) Gel-butter
(c) Aerosol-hair cream (d) Sol-whipped cream

2. Given table shows that the bond dissociation energies (E_{diss}) for single covalent bonds of carbon (C) atoms with elements *A*, *B*, *C* and *D*. Which of these elements has the smallest atoms?

Bond	E_{diss} (kJ mol^{-1})
C – *A*	240
C – *B*	328
C – *C*	276
C – *D*	485

(a) *A* (b) *B* (c) *C* (d) *D*

3. Consider the following reactions of two metals *A* and *B* :

$$ACl_2 + BCl_2 \longrightarrow ACl_4 + B\downarrow$$
(Excess)

$$BO \xrightarrow{\text{Heat}} B + 1/2O_2$$

An ore of *B* is
(a) cinnabar (b) azurite
(c) galena (d) siderite.

4. Which of the following is *s*-butylphenylvinyl methane?

(a) 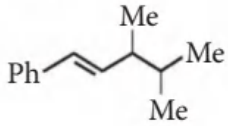

(b) 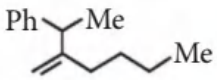

(c) 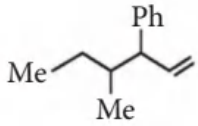

(d) 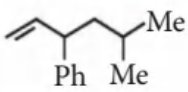

5. In which of the following pairs, both the hydrides are not of the same type?
(a) LaH_3, TiH_2 (b) CH_4, H_2S
(c) NaH, CaH_2 (d) BaH_2, SiH_4

6. Which of the following molecules has two types of F*X*F angles (*X* = S, Xe, C)?
(a) SF_4 (b) XeF_4 (c) SF_6 (d) CF_4

7. Ammonia under a pressure of 15 atm at 27 °C is heated to 347 °C in a closed vessel in the presence of a catalyst. Under the conditions, NH_3 is partially decomposed according to the equation,

$$2NH_3 \rightleftharpoons N_2 + 3H_2$$

The vessel is such that the volume remains constant whereas pressure increases to 50 atm. What is the percentage of NH_3 actually decomposed?
(a) 65% (b) 61.3%
(c) 62.5% (d) 64%

8. Which of the following is a correct set of reactants for the preparation of 1-methoxy-4-nitrobenzene?

(*P*) 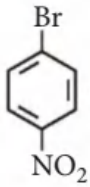

+ CH_3ONa (*Q*) 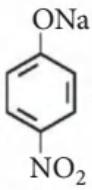

+ CH_3Br

(a) *P* (b) *Q*
(c) Both *P* and *Q* (d) None of these

9. The value of maximum percentage of available chlorine of bleaching powder ($CaOCl_2 \cdot H_2O$) is
(a) 35 (b) 40 (c) 45 (d) 49

10. For the given hypothetical reaction mechanism,

$$A \xrightarrow{\text{I}} B \xrightarrow{\text{II}} C \xrightarrow{\text{III}} D \xrightarrow{\text{IV}} E$$

the data is given as :

Species formed	Rate of its formation
B	0.002 mol/h per mole of *A*
C	0.030 mol/h per mole of *B*
D	0.011 mol/h per mole of *C*
E	0.120 mol/h per mole of *D*

The rate determining step for the reaction is

(a) step I (b) step II
(c) step III (d) step IV.

11. Based on lattice energy and other facts, which one of the following alkali metal chlorides is expected to have highest melting point?

(a) LiCl (b) NaCl (c) KCl (d) RbCl

12. A solution containing one mole per litre of each $Cu(NO_3)_2$, $AgNO_3$, $Hg_2(NO_3)_2$ and $Mg(NO_3)_2$, is being electrolysed by using inert electrodes. The values of standard electrode potentials in volts (reduction potentials) are $Ag^+/Ag = +0.80$, $Hg_2^{2+}/2Hg = +0.79$, $Cu^{2+}/Cu = +0.34$, $Mg^{2+}/Mg = -2.37$. The sequence of deposition of metals on the cathode is

(a) Ag, Hg, Cu, Mg (b) Mg, Cu, Hg, Ag
(c) Ag, Hg, Cu (d) Cu, Hg, Ag

13. In a reaction vessel, 100 g H_2 and 100 g Cl_2 are mixed and suitable conditions are provided for the following reaction,

$$H_{2(g)} + Cl_{2(g)} \xrightarrow{h\nu} 2HCl_{(g)}$$

Quantum yield of this reaction, ϕ is 10^5.
The limiting reagent in this reaction is

(a) H_2 (b) Cl_2
(c) both (a) and (b) (d) cannot be predicted.

14. 8 g of a radioactive substance is reduced to 0.5 g after 1 hour. The $t_{1/2}$ of the radioactive substance is

(a) 15 min (b) 30 min
(c) 45 min (d) 10 min

15. An alkane with molecular formula, C_6H_{14} reacts with chlorine in the presence of light and heat to give two constitutionally isomeric monochlorides of molecular formula, $C_6H_{13}Cl$. What will be the starting alkane?

(a) *n*-Hexane (b) 2,2-Dimethylbutane
(c) 2,3-Dimethylbutane (d) 3-Methylpentane

16. Which of the following reactions is correctly related to extraction of Pb from galena?

(a) Galena $\xrightarrow{\text{Froth floatation}}$ Ore $\xrightarrow[\text{with air}]{\text{Roasting}}$ Roasted ore $\xrightarrow{\text{Heating with PbS}}$ Pb

(b) Galena $\xrightarrow[\text{separation}]{\text{Magnetic}}$ Ore $\xrightarrow[\text{with air}]{\text{Roasting}}$ Roasted ore $\xrightarrow[\text{by carbon}]{\text{Reduction}}$ Pb

(c) Galena $\xrightarrow[\text{by NaCN}]{\text{Leaching}}$ Ore $\xrightarrow{\text{Zn}}$ Pb

(d) Galena $\xrightarrow{\text{Froth floatation}}$ Ore $\xrightarrow[\text{reduction}]{\text{Electrolytic}}$ Pb

17.

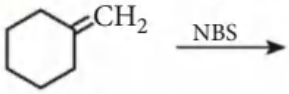

What will be the product in the following reaction?

(a) 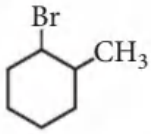

(b) 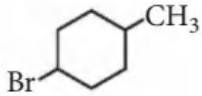

(c) 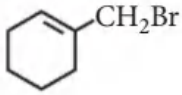

(d) 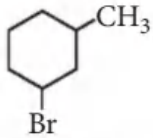

18. In chromite ore, the oxidation number of iron and chromium are respectively

(a) +3, +2 (b) +3, +6
(c) +2, +6 (d) +2, +3

19. For an octahedral complex, which of the following *d*-electron configurations will give maximum CFSE?

(a) High spin d^6 (b) Low spin d^5
(c) Low spin d^4 (d) High spin d^7

20. 0.395 g of an organic compound by Carius method for the estimation of S gave 0.582 g of $BaSO_4$. What is the percentage of S in the compound?

(a) 20.23% (b) 35.62%
(c) 12.24% (d) 40.65%

21. Correct decreasing order of reactivity in Williamson ether synthesis of the following is

I. Me_3CCH_2Br II. $CH_3CH_2CH_2Br$
III. $CH_2{=}CHCH_2Cl$ IV. $CH_3CH_2CH_2Cl$

(a) III > II > IV > I (b) I > II > IV > III
(c) II > III > IV > I (d) I > III > II > IV

22. Air contains 20% oxygen by volume. What will the theoretical volume of air which will be required for burning completely 500 m^3 of acetylene gas? (All volumes are measured under the same conditions of temperature and pressure.)

(a) 1250 m^3 (b) 6250 m^3
(c) 1550 m^3 (d) 5250 m^3

23. Oxidation of acetaldehyde with selenium dioxide gives

(a) ethanoic acid (b) methanoic acid
(c) glyoxal (d) oxalic acid.

24. How long would it take a radiowave of frequency, $6 \times 10^3\ s^{-1}$ to travel from Mars to the Earth, a distance of 8×10^7 km?
(a) 2 min 66 s (b) 4 min 26 s
(c) 3 min 22 s (d) 5 min 44 s

25. Proteins are found to have two different types of secondary structures *viz.* α-helix and β-pleated sheet structure. α-Helix strucutre of protein is made up of
(a) peptide bonds
(b) van der Waals forces
(c) hydrogen bonds
(d) dipole-dipole interactions.

26.

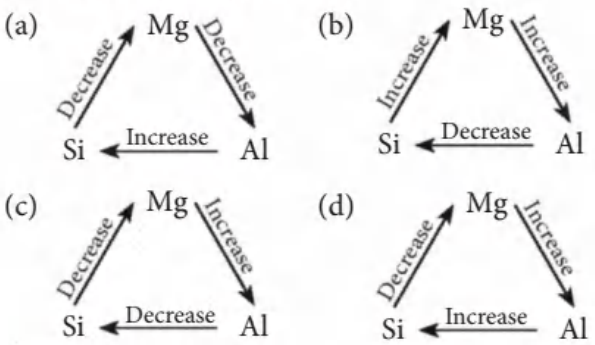

Select correct systematic diagram which is related to second *I.E.* of Mg, Al, Si.

27. An aqueous solution of glucose is made by dissolving 10 g of glucose ($C_6H_{12}O_6$) in 90 g of water at 303 K. If the vapour pressure of pure water at 303 K is 32.8 mm Hg, what would be the vapour pressure (in mm Hg) of the solution?
(a) 32.8 (b) 35.5 (c) 31.8 (d) 32.44

28. Which of the following statements is not correct?
(a) Some disinfectants can be used as antiseptic at low concentration.
(b) Sulphadiazine is a synthetic antibacterial.
(c) Pheromones provide chemical means of establishing communication.
(d) Norethindrone is a pheromone.

29. Which of the following is in accordance to inert pair effect?
(i) $SnCl_2$ acts as a reducing agent.
(ii) $SnCl_4$ acts as an oxidising agent.
(iii) SnO_2 is amphoteric.
(iv) PbO_2 is an oxidant.
(v) CCl_2 is unstable but $PbCl_2$ is stable.
(a) (i), (iv), (v)
(b) (iv), (v)
(c) (i), (ii), (iii), (iv) and (v)
(d) (i), (ii) and (iii)

30. A mineral of titanium (perovskite) is found to contain calcium ions at the corners, oxygen atoms at the face centres and titanium atoms at the centre of the cube. The oxidation state of titanium in the mineral will be
(a) +1 (b) +3 (c) +4 (d) +2

31.

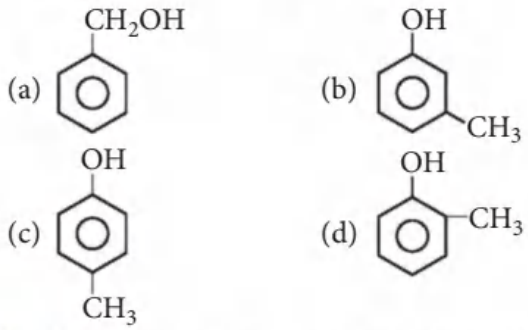

Compound $A(C_7H_8O)$ is insoluble in $NaHCO_3$ solution but dissolves in sodium hydroxide and gives a characteristic colour with aqueous ferric chloride solution. When treated with bromine, *A* forms compound *B* with molecular formula, $C_7H_5OBr_3$. Give the structural formula of *A*.

32. Highest oxidation state of manganese in fluoride is +4 (MnF_4) but highest oxidation state in oxides is +7 (Mn_2O_7) because
(a) fluorine is more electronegative than oxygen
(b) fluorine does not possess *d*-orbitals
(c) fluorine stabilises lower oxidation state
(d) in covalent compounds fluorine can form single bond only while oxygen forms double bond.

33. Which of the following chemicals are used to manufacture methyl isocyanate that caused "Bhopal Gas Tragedy"?
(i) Methylamine (ii) Phosgene
(iii) Phosphine (iv) Dimethylamine
(a) (i) and (ii) (b) (iii) and (iv)
(c) (i) and (iii) (d) (ii) and (iv)

34. In the solvolysis of 3-methyl-3-bromohexane, which of the following statements is wrong?
(a) It involves carbocation intermediate.
(b) The intermediate involves sp^2-carbon.
(c) The rate of reaction depends upon 3-methyl-3-bromohexane concentration.
(d) It involves inversion of configuration.

35. If two molecules each of A and B have mass 100 kg and 64 kg respectively and rate of diffusion of A is 12×10^{-3}, then the value rate of diffusion of B is

(a) 15×10^{-3} (b) 64×10^{-3}
(c) 5×10^{-3} (d) 46×10^{-3}

36. What will be the correct order for the wavelengths of absorption in the visible region for the following $[Ni(NO_2)_6]^{4-}$, $[Ni(NH_3)_6]^{2+}$, $[Ni(H_2O)_6]^{2+}$?

I II III

(a) I > II > III (b) III > II > I
(c) II > I > III (d) III > I > II

37. Which of the following reactions does not give N-ethyl cyclopentyl amine as a major product?

(a) 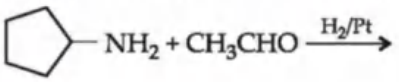

(b) 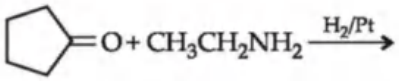

(c) 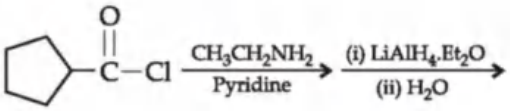

(d) 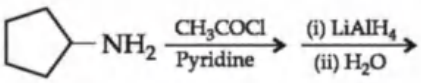

38. The entropy change involved in the isothermal reversible expansion of 2 moles of an ideal gas from a volume of 10 dm^3 to a volume of 100 dm^3 at 27 °C is

(a) 35.8 J mol^{-1} K^{-1} (b) 32.3 J mol^{-1} K^{-1}
(c) 42.3 J mol^{-1} K^{-1} (d) 38.3 J mol^{-1} K^{-1}

39. Which of the following is not true for low density polythene?

(a) Tough
(b) Hard
(c) Poor conductor of electricity
(d) Highly branched structure

40. The Nobel prize in Chemistry in 2005 was awarded for the work

(a) concerning the reduction of hazardous wastes in creating new chemicals
(b) concerning the formation and decomposition of ozone
(c) concerning the recycling of CFCs
(d) concerning the climate change.

41. Critical temperature values of H_2O, NH_3, CO_2 and O_2 are 647 K, 405.6 K, 304.10 K and 154.2 K respectively. If the cooling starts from 500 K to their critical temperature, the gas that liquefies first is

(a) H_2O (b) NH_3 (c) CO_2 (d) O_2

42. Which of the following reactions of glucose can be explained by its cyclic structure?

(a) Glucose forms pentaacetate.
(b) Glucose reacts with hydroxyl amine to form an oxime.
(c) Pentaacetate of glucose does not react with hydroxyl amine.
(d) Glucose is oxidised by nitric acid to gluconic acid.

43. Which of the following lanthanides shows II and III common oxidation states?

(a) La (b) Nd (c) Ce (d) Eu

44. E_1, E_2 and E_3 are the emf values of the following three galvanic cells respectively :

(i) $Zn_{(s)}|Zn^{2+}$ (0.1 M) || Cu^{2+}(1 M) | $Cu_{(s)}$
(ii) $Zn_{(s)}|Zn^{2+}$ (1 M) || Cu^{2+}(1 M) | $Cu_{(s)}$
(iii) $Zn_{(s)}|Zn^{2+}$ (1 M) || Cu^{2+}(0.1 M) | $Cu_{(s)}$

Which of the following is correct?

(a) $E_2 > E_1 > E_3$ (b) $E_1 > E_2 > E_3$
(c) $E_3 > E_1 > E_2$ (d) $E_3 > E_2 > E_1$

45. Polyethylene glycol is used in the preparation of which type of detergents?

(a) Cationic detergents (b) Anionic detergents
(c) Non-ionic detergents (d) Soaps

46. K_p/K_c for the reaction,

$CO_{(g)} + \frac{1}{2}O_{2(g)} \rightleftharpoons CO_{2(g)}$ will be

(a) 1 (b) RT
(c) $1/\sqrt{RT}$ (d) $(RT)^{1/2}$

47. The best explanation for the solubility of MnS in dil. HCl is that

(a) solubility product of $MnCl_2$ is less than that of MnS
(b) concentration of Mn^{2+} is lowered by the formation of complex ions with chloride ions
(c) concentration of sulphide ions is lowered by oxidation to free sulphur
(d) concentration of sulphide ions is lowered by formation of the weak acid H_2S.

48. A 0.02 M solution of pyridinium hydrochloride has pH = 3.44. The value of the ionisation constant of pyridine, is

(a) 1.5×10^{-8} (b) 1.5×10^{-7}
(c) 1.5×10^{-9} (d) 1.5×10^{-10}

49.

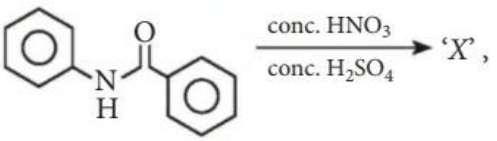

In the following reaction,

The structure of major product '*X*' will be

(a) 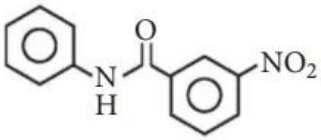

(b) 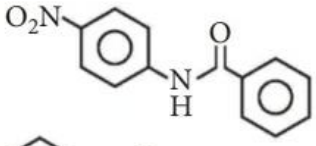

(c) 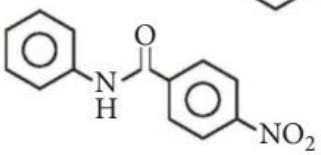

(d) 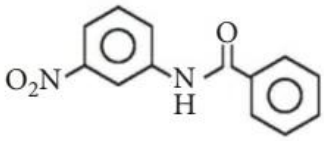

50. Given the following thermochemical equations :

(i) $S_{(rhombic)} + O_{2(g)} \longrightarrow SO_{2(g)}$, $\Delta H = -297.5$ kJ mol^{-1}

(ii) $S_{(monoclinic)} + O_2 \longrightarrow SO_{2(g)}$, $\Delta H = -300.0$ kJ mol^{-1}

What is the value of ΔH (in kJ mol^{-1}) for the transformation of one gram atom of rhombic sulphur into monoclinic sulphur?

(a) 2.5 (b) 3.9 (c) –2.5 (d) –3.9

SOLUTIONS

1. **(b)**

2. **(d):** Bond dissociation energy decreases with increase in size of atoms forming the bonds. So, element *D* has smallest atoms.

3. **(a):** $SnCl_2 + HgCl_2 \longrightarrow SnCl_4 + Hg$
(Excess) (*B*)

$HgO \longrightarrow Hg + 1/2O_2$

Cinnabar (HgS) is an ore of Hg.

4. **(c)**

5. **(d):** LaH_3, TiH_2 : Metallic or interstitial hydrides
CH_4, H_2S : Covalent or molecular hydrides
NaH, CaH_2 : Ionic hydrides
BaH_2 : Ionic hydride
SiH_4 : Covalent or molecular hydride.

6. **(a):** 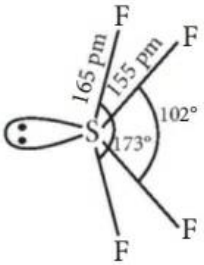

In SF_4, FSF bond angles are 173° and 102°.

7. **(b):**

	$2NH_3$	$\rightleftharpoons N_2$	$+ 3H_2$
Initial moles	a	0	0
Moles at equilibrium	$(a - 2x)$	x	$3x$

Initial pressure of '*a*' mole of NH_3 = 15 atm at 27° C
The pressure of '*a*' mole of $NH_3 = p$ atm at 347 °C

$\therefore \frac{15}{300} = \frac{p}{620}$

$\therefore p = 31$ atm

At constant volume and at a given temperature 347°C, mole ∝ pressure

$a \propto 31$ (before equilibrium)

$a + 2x \propto 50$ (after equilibrium)

$\therefore \frac{a+2x}{a} = \frac{50}{31}$

$\therefore x = \frac{19}{62}a$

$\therefore$ % of NH_3 decomposed $= \frac{2x}{a} \times 100$

$= \frac{2 \times 19a}{62 \times a} \times 100 = 61.29\%$

8.

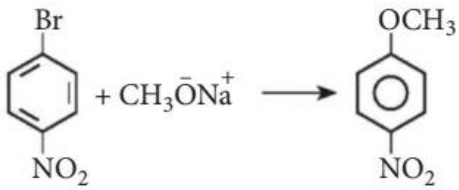

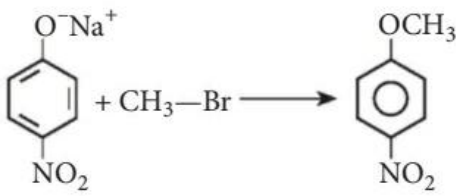

(c): Aromatic halides cannot be used in Williamson ether synthesis. However, if strong electron withdrawing group at *ortho* and *para*-positions are present then synthesis may take place, *e.g.*,

9. (d): $\underset{145\text{ g}}{CaOCl_2 \cdot H_2O} \longrightarrow \underset{71\text{ g}}{Cl_2}$

% of available chlorine $= \dfrac{71}{145} \times 100 = 49$

10. (a): As step I is the slowest, hence, it is the rate determining step.

11. (b): On the basis of lattice energy, the melting point of alkali metal chlorides is expected to decrease down the alkali metals group as lattice energy decreases with the increase of the atomic number. However, LiCl has covalent character due to very small size of Li^+ ion. Hence, melting point of NaCl is highest amongst the given alkali metal chlorides.

12. (c): A cation having highest reduction potential will be reduced first and so on. However, Mg^{2+} in aqueous solution will not be reduced as $E^{\circ}_{Mg^{2+}/Mg} < E^{\circ}_{H_2O/\frac{1}{2}H_2+OH^-}$. Thus, water would be reduced instead of Mg^{2+}.

13. (b): $H_{2(g)} + Cl_{2(g)} \longrightarrow 2HCl_{(g)}$

Moles of $H_{2(g)} = \dfrac{100}{2} = 50$

Moles of $Cl_{2(g)} = \dfrac{100}{71} = 1.04$

As H_2 and Cl_2 reacts in 1 : 1 mole ratio, hence Cl_2 is a limiting agent as it is present in lesser amount.

14. (a): $N_0 = 8$ g, $N_t = 0.5$ g and $t = 1$ hr $= 60$ min

$$t = \frac{2.303 \times t_{1/2}}{0.693} \log \frac{N_0}{N_t} \qquad \left(\because k = \frac{0.693}{t_{1/2}}\right)$$

$$60 = \frac{2.303 \times t_{1/2}}{0.693} \log \frac{8}{0.5}$$

$$60 = \frac{2.303 \times t_{1/2}}{0.693} \times 1.204$$

$\Rightarrow \quad t_{1/2} = 14.99 \simeq 15$ min

15. (c):

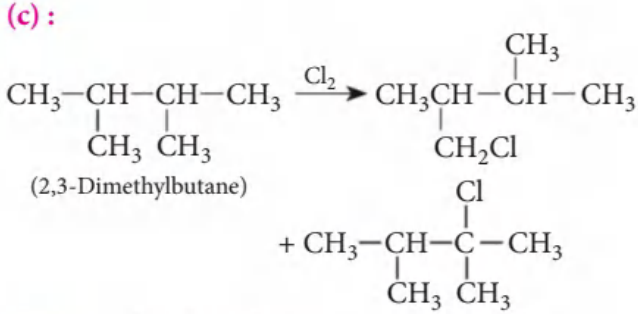

(2,3-Dimethylbutane)

16. (a): $\underset{\text{(Galena)}}{PbS} \xrightarrow{\text{Froth floatation}} \underset{\text{(Galena)}}{\text{Concentrated PbS}}$

$$PbS + \frac{3}{2}O_2 \xrightarrow{\Delta} PbO + SO_2$$

$$2PbO + PbS \xrightarrow{\Delta} 3Pb + SO_2\uparrow$$

17.

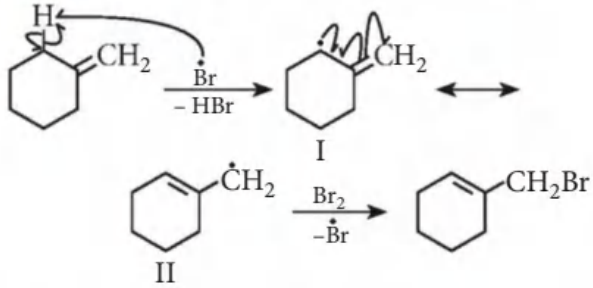

(c): Mechanism of allylic bromination is

Since endocyclic (within ring) double bond (as in radical, II) is more stable than exocylic (outside ring) double bond (as in radical I), therefore, initially formed less stable free radical (I) gets converted into the more stable free radical (II) which then reacts with Br_2 to give the product.

18. (d): Chromite ore is $FeCr_2O_4$.

Oxidation state of Fe in $FeCr_2O_4$ is +2.

Let oxidation state of Cr be x in $FeCr_2O_4$.

$2 + 2x + 4(-2) = 0$

$2x = 6 \quad \Rightarrow \quad x = 3$

19. (b): (a) High spin d^6 ; $t_{2g}^4 e_g^2$

CFSE $= (+0.6 \times 2 - 0.4 \times 4)\Delta_o = -0.4\,\Delta_o$

(b) Low spin d^5 ; t_{2g}^5

CFSE $= (+0.6 \times 0 - 0.4 \times 5)\Delta_o = -2.0\,\Delta_o$

(c) Low spin d^4 ; t_{2g}^4

CFSE $= (+0.6 \times 0 - 0.4 \times 4)\Delta_o = -1.6\,\Delta_o$

(d) High spin d^7 ; $t_{2g}^5 e_g^2$

CFSE $= (+0.6 \times 2 - 0.4 \times 5)\Delta_o = -0.8\,\Delta_o$

Magnitude of CFSE is maximum for low spin d^5 complex.

20. (a): 233 g of $BaSO_4$ contains = 32 g of S

$\therefore$ 0.582 g of $BaSO_4$ will contain $= \dfrac{32}{233} \times 0.582$

$= 0.0799$ g of S

$$\% \text{ S} = \frac{0.0799}{0.395} \times 100 = 20.23\%$$

21. (c): C—Br bond is weaker than C—Cl bond, therefore, alkyl bromide (II) reacts faster than alkyl chlorides (III) and (IV). Since $CH_2{=}CH{-}$ is electron withdrawing while $CH_3CH_2{-}$ is electron donating, therefore, $-CH_2$ in III has more +ve charge than in IV.

$$CH_2{=}CH \longleftarrow \overset{\delta+}{C}H_2{-}Cl$$
III

$$CH_3{-}CH_2 \longrightarrow \overset{+\delta\delta}{C}H_2{-}Cl$$
IV

In other words, nucleophilic attack occurs faster on III than on IV. Further, since Williamson synthesis occurs by S_N2 mechanism, therefore, due to steric hindrance, neopentyl bromide (I) is the least reactive. Thus, the decreasing order of reactivity is : II > III > IV > I

22. (b): $2C_2H_2 + 5O_2 \longrightarrow 4CO_2 + 2H_2O$

C_2H_2	O_2	CO_2	H_2O
2 vol.	5 vol.	4 vol.	2 vol.
1 vol	5/2 vol	2 vol	1 vol
500 m^3	$5/2 \times 500\,m^3$	$2 \times 500\,m^3$	$1 \times 500\,m^3$
500 m^3	1250 m^3	1000 m^3	500 m^3

Thus, 1250 m^3 oxygen is required for burning 500 m^3 of acetylene. But the percentage of oxygen in air is 20% only.

$\therefore$ Volume of air required $= 1250 \times \frac{100}{20} = 6250\ m^3$

23. (c)

24. (b): All radiations in vacuum travel with the same speed, *i.e.*, $3 \times 10^8\ m\ s^{-1}$

Distance to be travelled from Mars to the Earth $= 8 \times 10^7$ km $= 8 \times 10^7 \times 10^3$ m (1 km = 10^3 m)

$\therefore$ Time taken $= \frac{8 \times 10^7 \times 10^3}{3 \times 10^8} = 2.66 \times 10^2$ s

$= 4$ min 26 s

25. (c)

26. (c) : Mg^+ Al^+ Si^+

$3s^1$ $3s^2$ $3p^1$

Order of second *I.E.* is $Al^+ > Si^+ > Mg^+$

27. (d): According to Raoult's law, vapour pressure of the solution contanining non-volatile solute :

$p = p_A^\circ x_A$

where, p_A° = vapour pressure of pure water and x_A is the mole fraction of water.

$p_A^\circ = = 32.8$ mm Hg

Moles of water $= \frac{90}{18} = 5$

Moles of glucose $= \frac{10}{180} = 0.0556$

Mole fraction of water, $x_A = \frac{5.0}{5.0 + 0.0556} = 0.989$

Vapour pressure of solution $= 32.8 \times 0.989$

$= 32.44$ mm Hg

28. (d): Norethindrone is not a pheromone. It is a progestin hormone. It is used for treating certain menstrual and uterine problems.

29. (b): Inert pair effect explains the stability of +2 oxidation state in lower elements of carbon family.

30. (c) : No. of Ca atoms per unit cell

$= 8$ (corners) $\times \frac{1}{8} = 1$

O atoms per unit cell = 6 (face centres) $\times \frac{1}{2} = 3$

Ti atoms per unit cell = 1

$\therefore$ Formula of mineral = $CaTiO_3$

Suppose oxidation state of Ti is x,

$+2 + x + 3(-2) = 0$ or $x = +4$

31.

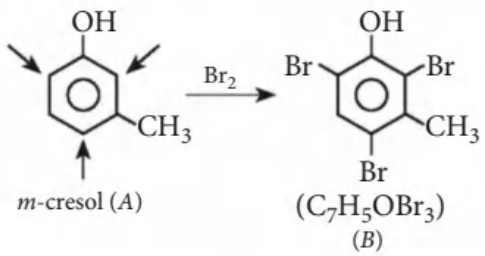

(b): Compound *A* gives characteristic colour with $FeCl_3$ solution, so it has a phenolic group . *A* forms tribromoproduct, thus it is *meta*-cresol.

32. (d)

33. (a) : $CH_3NH_2 + COCl_2 \xrightarrow{-2HCl} CH_3{-}N{=}C{=}O$

Methyl amine Phosgene Methyl isocyanate

34. (d): S_N2 mechanism involves retention of configuration.

35. (a) : $m_A = \left(\frac{100}{2}\right)$ kg/molecule

$m_B = \left(\frac{64}{2}\right)$ kg/molecule

Rate of diffusion, $r_A = 12 \times 10^{-3}$ and $r_B = ?$

According to Graham's law of diffusion,

$$\frac{r_A}{r_B} = \sqrt{\frac{d_B}{d_A}} = \sqrt{\frac{M_B}{M_A}}$$

M_B and M_A are molar masses of *B* and *A* respectively.

$$\Rightarrow \frac{r_A}{r_B} = \sqrt{\frac{(m_B \times N_A)}{(m_A \times N_A)}}$$

$$\frac{r_A}{r_B} = \sqrt{\frac{(64/2)}{(100/2)}} = \sqrt{\frac{64}{100}} = \frac{8}{10} = 0.8$$

or $\frac{12 \times 10^{-3}}{r_B} = 0.8 \Rightarrow r_B = 15 \times 10^{-3}$

36. (b): The order of ligand strength in the spectrochemical series is

$H_2O < NH_3 < NO_2^-$

Energy absorbed will be in the order :

$[Ni(H_2O_6)]^{2+} < [Ni(NH_3)_6]^{2+} < [Ni(NO_2)_6]^{4-}$

Since $\lambda \propto 1/E$ ($E = hc/\lambda$), the wavelengths of light absorbed will be in the order :

$Ni(H_2O)_6]^{2+} > [Ni(NH_3)_6]^{2+} > [Ni(NO_2)_6]^{4-}$

37. (c)

38. (d): For isothermal reversible expansion of an ideal gas,

$$\Delta S = nR \ln \frac{V_2}{V_1} = 2 \times 8.314 \times 2.303 \log \frac{100}{10}$$

$$= 38.3 \text{ J mol}^{-1} \text{ K}^{-1}$$

39. (b)

40. (a) : Nobel prize in Chemistry in 2005 was awarded to Yves Chauvin, Robert H. Grubbs and Richard R. Schrock for the development of the metathesis method in organic chemistry which represents a great step forward for green chemistry, reducing potentially hazardous wastes through smarter production.

41. (b): Since the cooling starts from 500 K, so water is not under consideration. As it is much easier to achieve 405.6 K from 500 K so, NH_3 will get liquefied first.

42. (c) : Due to absence of free —OH group at C_1, cyclic structure of glucose pentaacetate cannot revert to open chain aldehyde form and hence, cannot form an oxime.

43. (d)

44. (b): $E_{cell} = E^\circ_{cell} - \frac{0.0591}{n} \log \left[\frac{Zn^{2+}}{Cu^{2+}}\right]$

$$E_1 = E^\circ_{cell} - \frac{0.0591}{2} \log \frac{0.1}{1}$$

$$= E^\circ_{cell} + \frac{0.0591}{2}$$

$$E_2 = E^\circ_{cell} - \frac{0.0591}{2} \log \frac{1}{1} = E^\circ_{cell}$$

$$E_3 = E^\circ_{cell} - \frac{0.0591}{2} \log \frac{1}{0.1} = E^\circ_{cell} - \frac{0.0591}{2}$$

$\therefore \quad E_1 > E_2 > E_3$

45. (c)

46. (c) : $K_p/K_c = (RT)^{\Delta n_g} = (RT)^{-1/2}$

47. (d): It is a characteristic property of group IV radicals, concentration of sulphide ions is lowered by formation of the weak acid, H_2S.

48. (c) : $C_6H_5N^+HCl^- + H_2O \rightleftharpoons C_6H_5N^+HOH^- + HCl$

(Solution is acidic due to hydrolysis)

As this is a salt of strong acid and weak base, hence,

$$pH = 7 - \frac{1}{2}(pK_b + \log C)$$

$$3.44 = 7 - \frac{pK_b}{2} - \frac{\log 0.02}{2}$$

$pK_b = 8.82 = -\log K_b$

$\log K_b = -8.82 = \bar{9}.18$

$K_b = \text{antilog } \bar{9}.18 = 1.5 \times 10^{-9}$

49. (b): $-\underset{H}{\ddot{N}}-$ group due to $+R$ (or $+M$) effect is always *o*- and *p*-directing in nature while $-\underset{|}{C}=O$ is a *meta*-director. $-\underset{H}{\ddot{N}}-$ group has precedence over $-\underset{|}{C}=O$ group.

50. (a) : Given :

$S_{(rhombic)} + O_{2(g)} \longrightarrow SO_{2(g)}$; $\Delta H = -297.5 \text{ kJ mol}^{-1}$ ...(i)

$S_{(monoclinic)} + O_{2(g)} \longrightarrow SO_{2(g)}$; $\Delta H = -300.0 \text{ kJ mol}^{-1}$ ...(ii)

On substracting equation (ii) from equation (i), we get

$S_{(rhombic)} \longrightarrow S_{(monoclinic)}$,

$\Delta H = -297.5 - (-300.0) = 2.5 \text{ kJ mol}^{-1}$

$\Delta H = +2.5 \text{ kJ mol}^{-1}$

Thus, for the transformation of one gram atom of rhombic sulphur into monoclinic sulphur, 2.5 kJ mol^{-1} of heat is absorbed.

YOU ASK WE ANSWER

Do you have a question that you just can't get answered?

Use the vast expertise of our mtg team to get to the bottom of the question. From the serious to the silly, the controversial to the trivial, the team will tackle the questions, easy and tough.

The best questions and their solutions will be printed in this column each month.

Q1. Can the stains of mustard oil be removed using potassium permanganate or any other oxidising agent?

Ans. Mustard contains turmeric which gives it a beautiful colour, and also acts like a dye. Because of this, it can be very difficult to remove the stain. Some chemicals, like alcohol, hydrogen peroxide, vinegar and perchloroethylene can be used for removing stains at home. There are several oxidative discharge agents used in the textile industry like sodium hypochlorite, sodium chlorite and potassium permanganate, etc. which are not recommended at all for use at home.

Potassium permanganate is a strong oxidising agent when dissolved in water.

$$2KMnO_4 + H_2O \longrightarrow 2KOH + 2MnO_2 + 3[O]$$

The manganese oxide (MnO_2) left behind by potassium permanganate reactions is deep brown in colour and this reagent is used industrially to discharge indigo-dyed denims, but it is extremely poisonous and also becomes dangerously explosive if its solution is left to dry up.

Apart from these, ammonia (NH_3) is also not used for removing the stains from clothes. It reacts with turmeric (the ingredient in mustard) that makes it yellow and hence, making the stain permanent.

Q2. Saccharin (550 times sweeter than sugar) is a well known sweetening agent and a sugar substitute in foods and beverages. On the other hand, chloramine-T is an antiseptic and a mild disinfectant used in hospitals, laboratories where control of pathogens is required. How can these two compounds be obtained from a single organic compound?

Ans. Saccharin and chloramine-T, both of these compounds can be prepared from methyl cyclohexane as follows :

Catalytic dehydrogenation of methyl cyclohexane gives toluene which on treatment with chlorosulphonic acid yields a mixture of *ortho* and *para*-toluenesulphonyl chloride.

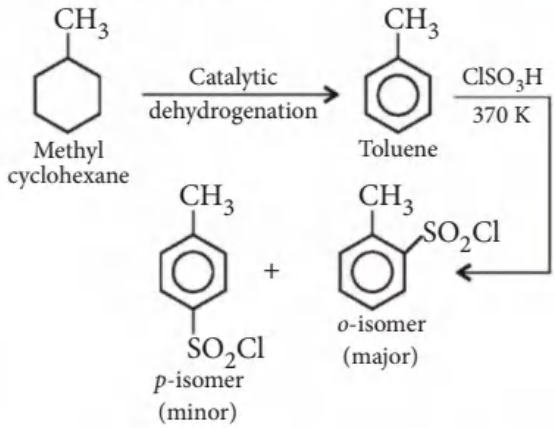

Ortho-isomer reacts with ammonia and potassium permanganate to give saccharin.

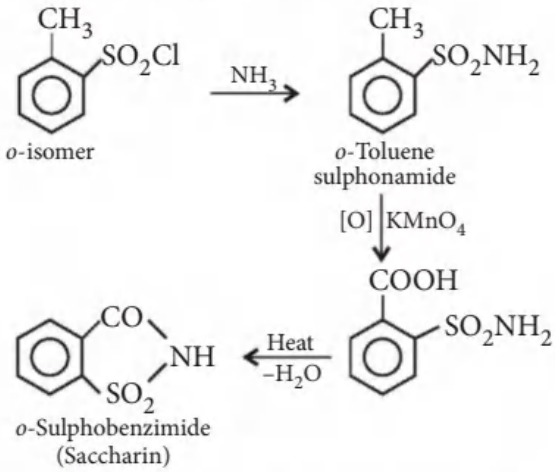

Para-isomer reacts with ammonia and NaOCl/NaOH to give chloramine-T.

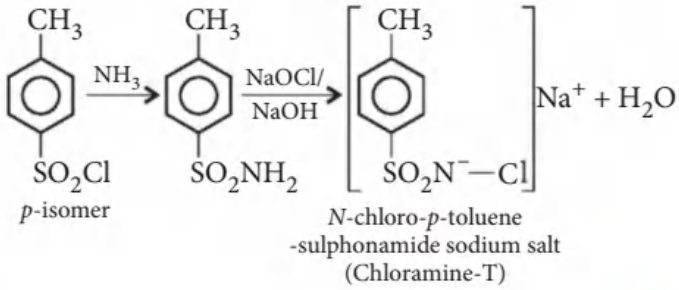

mtG

Now, savings of up to ₹920* with MTG's magazine subscription plans!

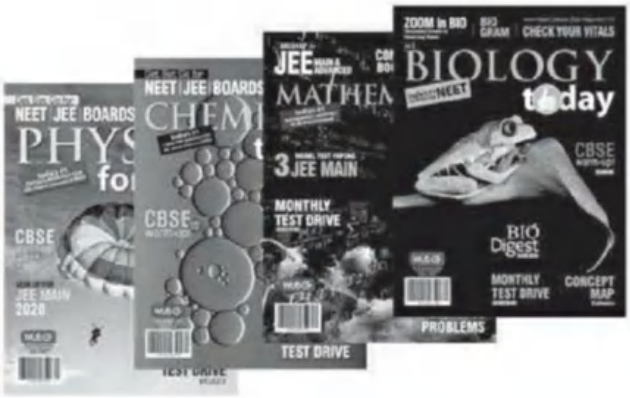

*On cover price of ₹ 40/-

Our new offers are here!
Pick the combo best suited for your needs. Fill-in the Subscription Form at the bottom and mail it to us today. If in a rush, log on to *www.mtg.in* now to subscribe online.

For JEE (Main & Advanced), NEET and BOARDS

About MTG's Magazines

Perfect for students who like to prepare at a steady pace, MTG's magazines (**Physics For You, Chemistry Today, Mathematics Today & Biology Today**) ensure you practice bit by bit, month by month, to build all-round command over key subjects. Did you know these magazines are the only source for solved test papers of all national and state level engineering and medical college entrance exams?

Over 1.2 Cr readers. Since 1982.

- Practice steadily, paced month by month, with very-similar & model test papers
- Self-assessment tests for you to evaluate your readiness and confidence for the big exams
- Content put together by a team comprising experts and members from MTG's well-experienced Editorial Board
- Stay up-to-date with important information such as examination dates, trends & changes in syllabi
- All-round skill enhancement – confidence-building exercises, new studying techniques, time management, even advice from past JEE/NEET/ AIIMS toppers
- Bonus: Exposure to competition at a global level, with questions from International Olympiads & Contests

Lifetime Subscription Plan for teachers, and special schemes and offers available for libraries and coaching institutes. SMS MTG to 8800255334 to learn more.

SUBSCRIPTION FORM

Confirm your choice by placing ☑tick-marks in relevant boxes.

		27 months	15 months	9 months
Plan 1: Individual magazines P, C, M, B	☐ Physics ☐ Chemistry ☐ Mathematics ☐ Biology	☐ ₹850 *(save ₹ 230)*	☐ ₹500 *(save ₹ 100)*	☐ ₹300 *(save ₹ 60)*
Plan 2: Combo of 3	☐ PCM ☐ PCB	☐ ₹2500 *(save ₹ 740)*	☐ ₹1400 *(save ₹ 400)*	☐ ₹900 *(save ₹ 180)*
Plan 3: PCMB Combo		☐ ₹3400 *(save ₹ 920)*	☐ ₹1900 *(save ₹ 500)*	☐ ₹1200 *(save ₹ 240)*
Courier Charges *Add to your subscription amount for quicker & reliable delivery*		☐ ₹600	☐ ₹450	☐ ₹240

Recommended by *(Optional)*

_____
Name of your teacher

Teacher's Mobile # ☐☐☐☐☐☐☐☐☐☐

Note: Magazines are despatched by Book-Post on 4th of every month (each magazine separately).

Name: _____

Complete Postal Address: _____

Pin Code ☐☐☐☐☐☐

Mobile # ☐☐☐☐☐☐☐☐☐☐

Other Phone # 0 ☐☐☐☐☐☐☐☐☐☐☐

Email _____

Enclose Demand Draft favouring **MTG Learning Media (P) Ltd**, payable at New Delhi.
Mail this Subscription Form to Subscription Dept., **MTG Learning Media (P) Ltd**, Plot 99, Sector 44, Gurugram -122 003 (HR).

E-mail *subscription@mtg.in*. Visit *www.mtg.in* to subscribe online. **Call (0)1800-10-38673 for more info.**
Get digital editions of MTG Magazines on *http://digital.mtg.in/*

mtG

INTRODUCING

THE SMART STUDY SYSTEM

100% CBSE — MTG's 100 Percent Series is based on the most current CBSE guidelines and curriculum

100% SCIENTIFIC — MTG's editorial team knows what it takes to score more in exams - it keeps a close watch on changing examination patterns and has been able to put all ingredients critical to success together in a package aptly titled 100 Percent

100% CONTENT — Be it easy-to-comprehend text, graphics, illustrations or concept maps that complement, understanding theory and concepts is so straightforward with 100 Percent

100% CHECKS — After each topic, in every chapter, 100 Percent presents students with a variety of Q&A, including "Try Yourself", "NCERT Focus", "CBSE Focus" & "Competition Focus"

100% PRACTICE — 100 Percent goes all out to ensure students are prepared for a diverse set of future challenges through a variety of exam drills and practice papers, even Viva Voce Q&A for lab-based experiments

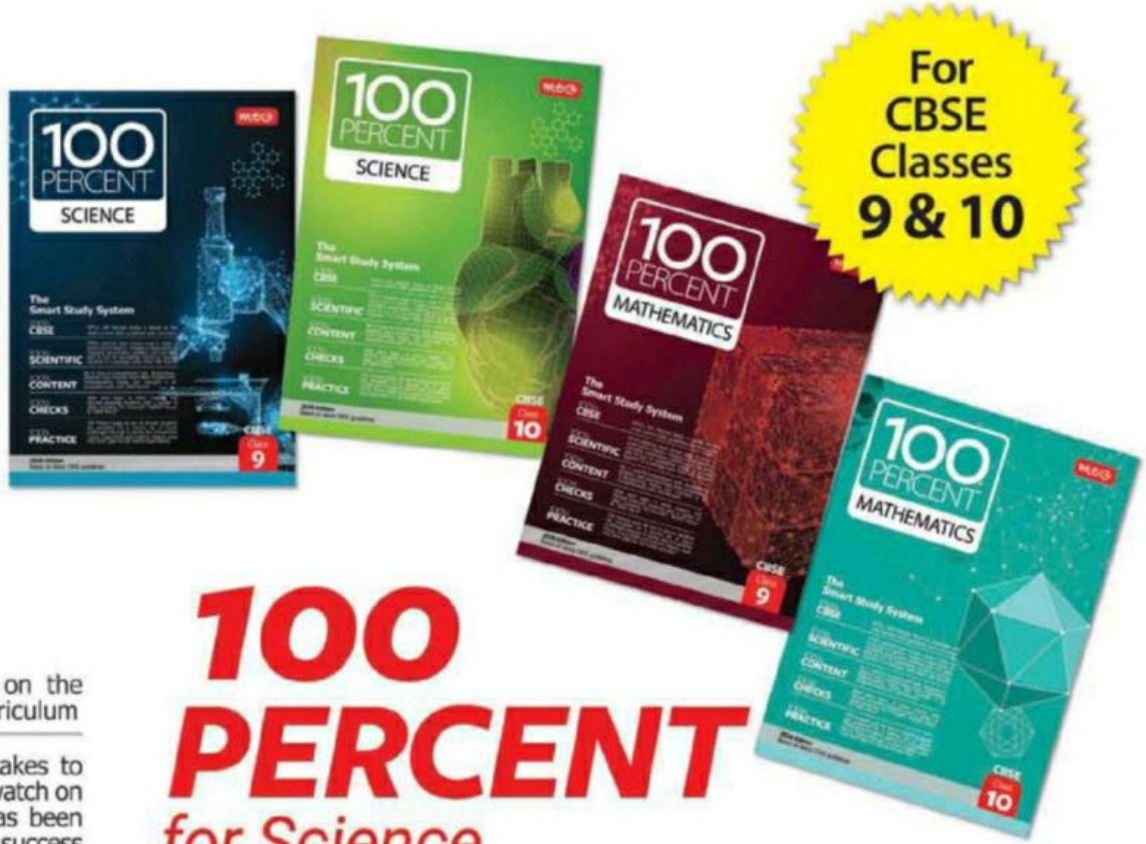

For CBSE Classes 9 & 10

100 PERCENT

for Science & Mathematics

THE MISSION TO MARKS

Scan to buy online
(QR code reader required)

Visit bit.ly/100percent to buy online or to know more. Or email **info@mtg.in** now.

Registered R.N.I. No. 53544/1991 *Published on 1st of every month* Postal Regd. No. DL-SW-01/4044/18-20
Lic. No. U(SW)-28/2018-20 to post without prepayment of postage N.D.P.S.O. N.D-1 on 2-3rd same month

NEET 2015 — More than 70% same or similar MCQs
NEET 2016 — More than 60% same or similar MCQs
NEET 2017 — More than 60% same or similar MCQs
NEET 2018 — More than 80% same or similar MCQs
NEET 2019 — More than 80% same or similar MCQs

Trust MTG for getting it right,

year after year

Over the last 5 years, MTG has averaged a hit rate of 70% when it comes to curating the right content for your NEET preparation. Which means approx. 3 out of 4 questions in NEET were either exactly the same as, or similar to, questions in MTG's NEET books. The credit for this mind-blowing feat goes to MTG's skilled and experienced editorial team which painstakingly goes through volumes of NCERT subject matter that forms the basis for NEET, to create superior and relevant study material that has a high chance of success for its users. Proof lies in the pudding, right!

MTG's best-selling NEET books include

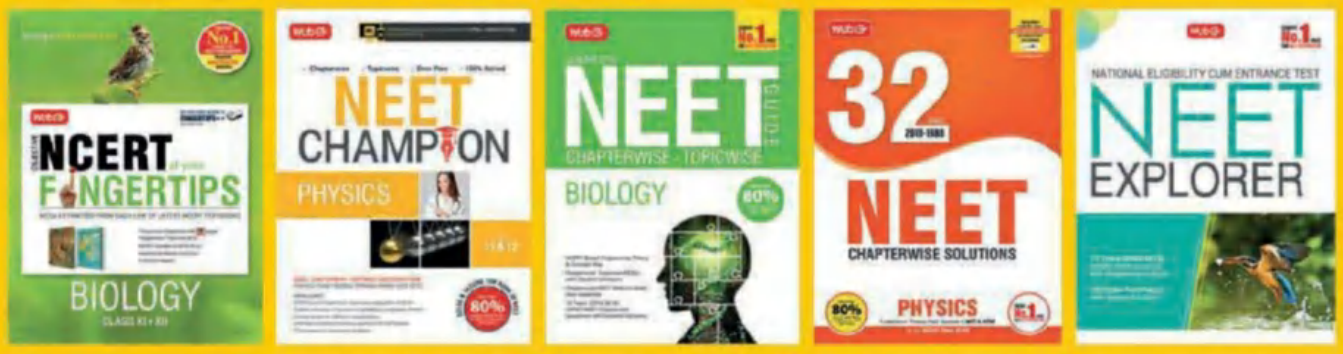

To find out which MTG NEET book is best-suited to your needs, call our NEET helpline toll-free at **1800-10-38673** today. Or email **info@mtg.in** now. Visit bit.ly/mtg-neet to buy online.

mtG

Scan to buy on mtg.in

Scan to buy on Amazon.in